Grade 5 – Formula Ethara	
Student Name –	**Grade -**
	Student ID No. -

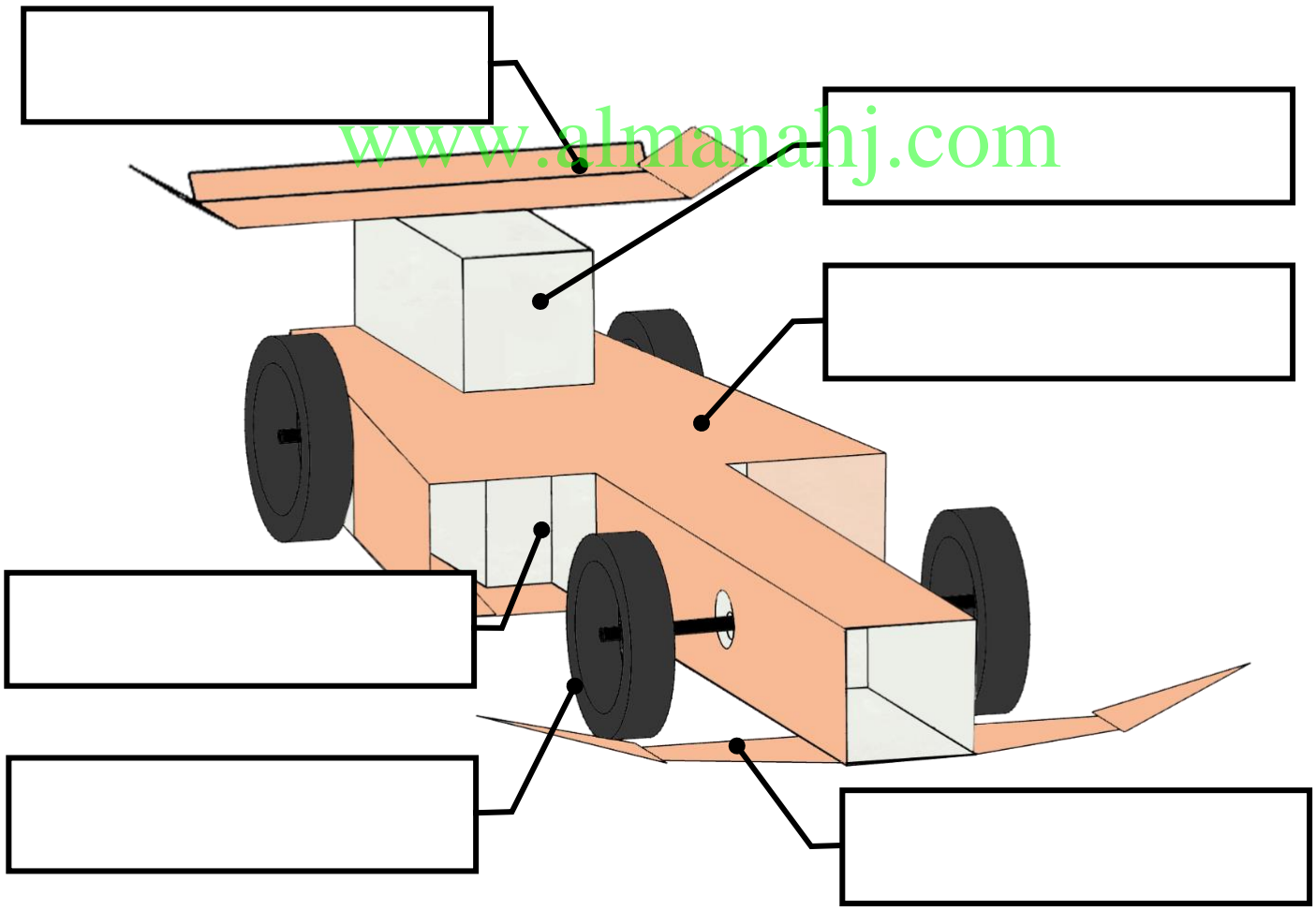

Task 1:					**6 marks**
Label the following components of the car in the diagram below:					
Wheels	Rear Wing	Canister Housing	Chassis	Outer Body	Front Wing

www.almanahj.com

Task 2:		**3 marks**
Draw a line to match the team role on the left to the correct responsibility on the right.		
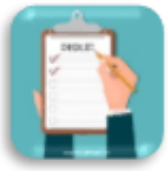 Team Manager		Makes sure the car is built correctly
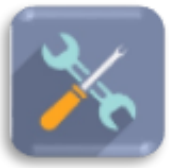 Design Engineer		Makes sure the car looks good
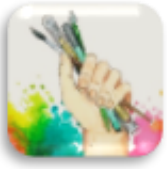 Graphic Designer		Makes sure the car is built on time

www.almanahj.com

Task 3:		**2 marks**
Which shape is the most aerodynamic shape? Which shape is the least aerodynamic shape? Draw your answer in the box below.		
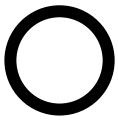	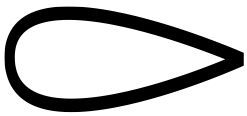	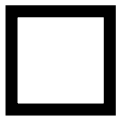
3.1	The **most** aerodynamic shape is:	
3.2	The **least** aerodynamic shape is:	

Task 4:	**4 marks**

Read the descriptions and circle the Formula Ethara car that will finish first.

4.1

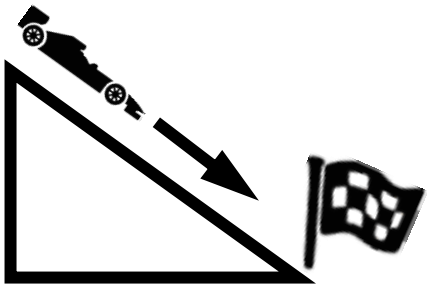

Car 1 is going down a slope while Car 2 is on a flat surface.

1

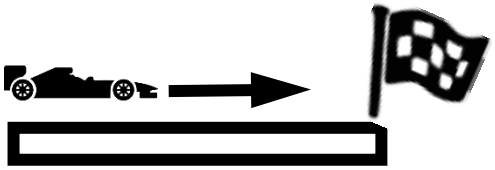

2

4.2

Car 1 weighs 100 grams and Car 2 weighs 200 grams.

100 grams

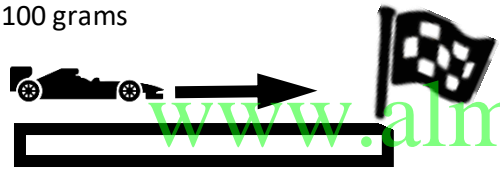

1

200 grams

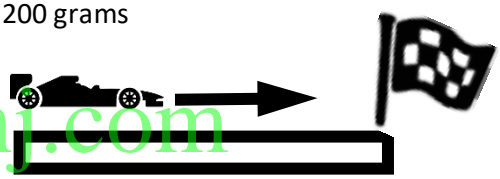

2

www.almanahj.com

4.3

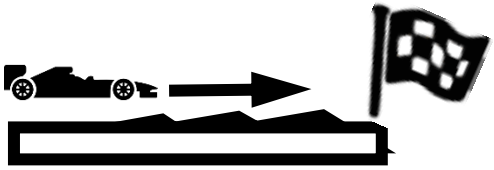

Car 1 is driving on a rough surface and Car 2 is driving on a smooth surface.

1

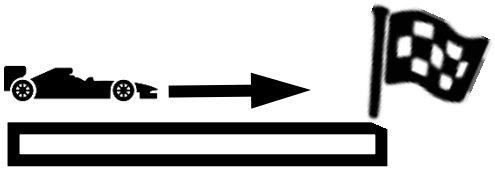

2

4.4

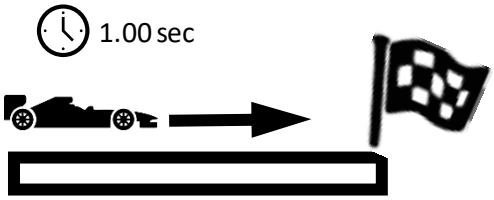

Car 1 has a 1 second reaction time and Car 2 has a 1.5 second reaction time.

1

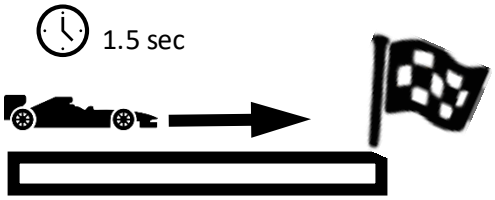

2

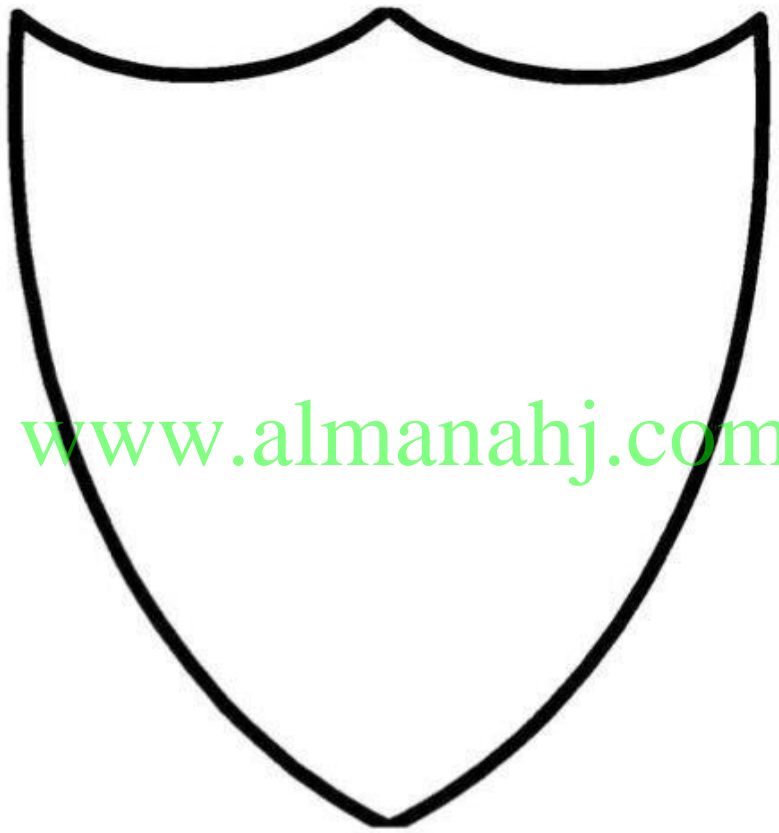

Task 5:	**5 marks**

Read the following branding information for a Formula Ethara team:

Name: Team Zebra

Colour Theme: Black and White

Using this information, design a logo for this team. Part of it has been done for you.

www.almanahj.com

Task 1	Task 2	Task 3	Task 4	Task 5
/ 6	/ 3	/ 2	/ 4	/ 5
Summative Assessment Total				**/ 20**