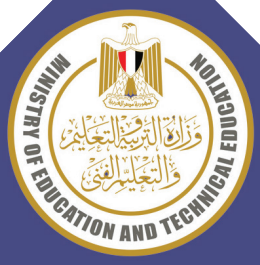

PRIMARY I
DISCOVER

TERM 2

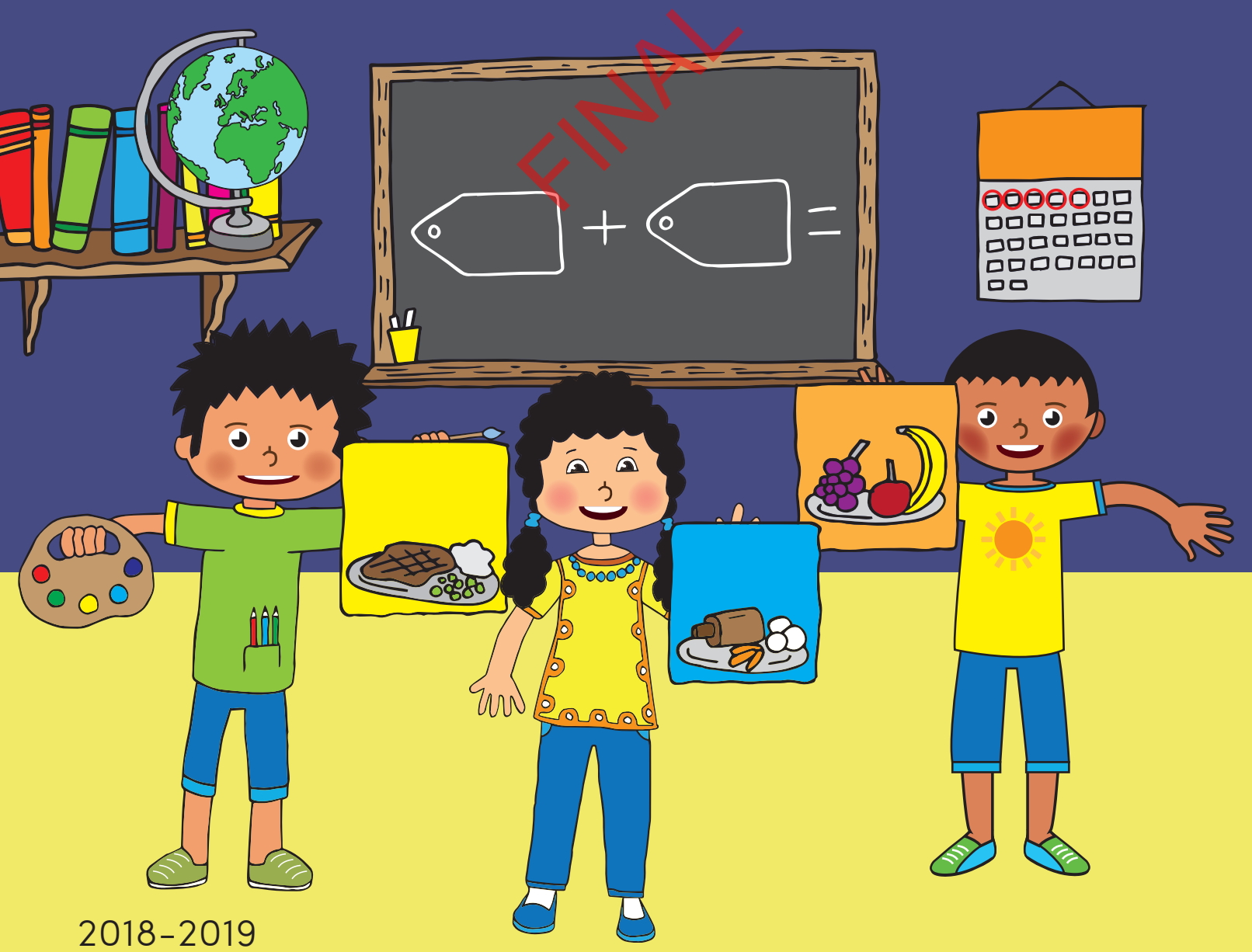

2018-2019

FINAL

FOREWORD

This is a pivotal time in the history of the Ministry of Education and Technical Education (MOETE) in Egypt. We are embarking on the transformation of Egypt's K-12 education system starting in September 2018 with KG1, KG2 and Primary 1 continuing to be rolled out year after year until 2030. We are transforming the way in which students learn to prepare Egypt's youth to succeed in a future world that we cannot entirely imagine.

MOETE is very proud to present this new series of textbooks, Discover, with the accompanying digital learning materials that captures its vision of the transformation journey. This is the result of much consultation, much thought and a lot of work. We have drawn on the best expertise and experience from national and international organizations and education professionals to support us in translating our vision into an innovative national curriculum framework and exciting and inspiring print and digital learning materials.

FINAL

The MOETE extends its deep appreciation to its own "Center for Curriculum and Instructional Materials Development" (CCIMD) and specifically, the CCIMD Director and her amazing team. MOETE is also very grateful to the minister's senior advisors for curriculum and early childhood education. Our deep appreciation goes to "Discovery Education," "Nahdet Masr," "Longman Egypt," UNICEF, UNESCO, World Bank Education Experts and UK Education Experts who, collectively, supported the development of Egypt's national curriculum framework. I also thank the Egyptian Faculty of Education professors who participated in reviewing the national curriculum framework. Finally, I thank each and every MOETE administrator in all MOETE sectors as well as the MOETE subject counselors who participated in the process.

This transformation of Egypt's education system would not have been possible without the significant support of Egypt's current president, His Excellency President Abdel Fattah el-Sisi. Overhauling the education system is part of the president's vision of 'rebuilding the Egyptian citizen' and it is closely coordinated with the ministries of higher education & scientific research, Culture, and Youth & Sports. Education 2.0 is only a part in a bigger national effort to propel Egypt to the ranks of developing countries and to ensure a great future to all of its citizens.

FINAL

WORDS FROM THE MINISTER OF EDUCATION & TECHNICAL EDUCATION

It is my great pleasure to celebrate this extraordinary moment in the history of Egypt where we launch a new education system designed to prepare a new Egyptian citizen proud of his Egyptian, Arab and African roots - a new citizen who is innovative, a critical thinker, able to understand and accept differences, competent in knowledge and life skills, able to learn for life and able to compete globally.

Egypt chose to invest in its new generations through building a transformative and modern education system consistent with international quality benchmarks. The new education system is designed to help our children and grandchildren enjoy a better future and to propel Egypt to the ranks of advanced countries in the near future.

FINAL

The fulfillment of the Egyptian dream of transformation is indeed a joint responsibility among all of us; governmental institutions, parents, civil society, private sector and media. Here, I would like to acknowledge the critical role of our beloved teachers who are the role models for our children and who are the cornerstone of the intended transformation.

I ask everyone of us to join hands towards this noble goal of transforming Egypt through education in order to restore Egyptian excellence, leadership and great civilization.

My warmest regards to our children who will begin this journey and my deepest respect and gratitude to our great teachers.

Dr. Tarek Galal Shawki
Minister of Education & Technical Education

FINAL

NAME: _____

FINAL

CONTENTS

Theme 3: How the World Works

Chapter 1: How Goods are Made Around the World 1

Chapter 2: How Business Works 31

Chapter 3: Buying, Selling, and Saving 55

Theme 4: Communication

Chapter 1: Storytelling 77

Chapter 2: Communicating with Numbers 105

Chapter 3: Communicating with Art 131

Math Journal 151

Images from Freepik, Vecteezy, Flaticon

WELCOME TO DISCOVER!

Welcome to Discover! We are pleased to provide students across the country with new learning materials to support the new way of learning. This book is provided to each student to accompany the multidisciplinary instruction Primary 1 classes. It is an important tool that helps promote student learning, curiosity, and discovery of the world.

The goal of our new education system is to provide students with the knowledge and skills to develop themselves into citizens who can Learn to Know, Learn to Do, Learn to Be, and Learn to Live Together. Through these new learning materials and the multidisciplinary instructions taught by teachers, students will begin to DISCOVER themselves, the world around them, the way the world works, as well as be able to express themselves and their ideas.

FINAL

In this book, students may be asked to draw, write, color, or explain. Teachers will use the printed instructions found throughout this book along with expanded instruction in their classrooms. Students share their work and progress with partners in the classroom, with family members, or with other members of the community. This book is to be used as a tool to promote student understanding, engagement, and excitement about learning.

We hope you enjoy this new learning experience.

HOW THE WORLD WORKS CHAPTER 1

HOW GOODS ARE MADE AROUND THE WORLD

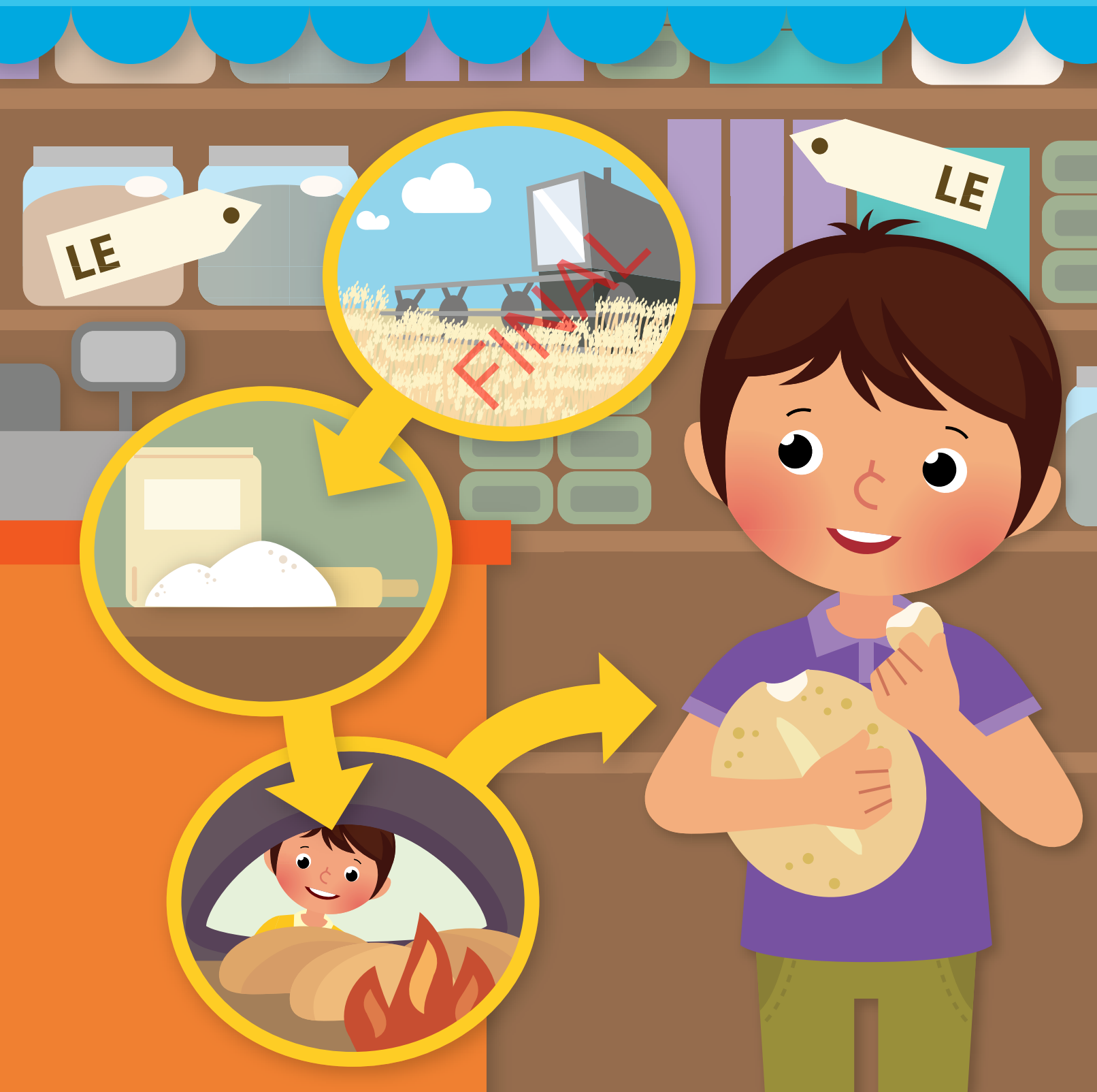

FINAL

THINGS THAT MAKE ME HAPPY

Draw and color five pictures of things that make you happy in each box. Cut out each box.

FINAL

FINAL

NEEDS OR WANTS?

Trace each label on the chart below.

Sort the things that make you happy into the correct columns.

NEEDS	WANTS

FINAL

PENCILS

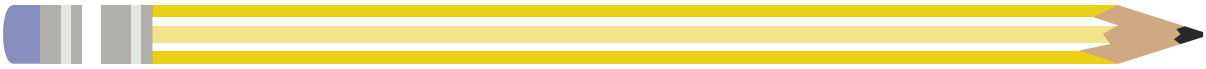

Use your pencil to answer each question.

I think that my pencil came from:

My partner thinks the pencil came from:

FINAL

My pencil is made from:

And those materials came from:

HOW A PENCIL IS MADE

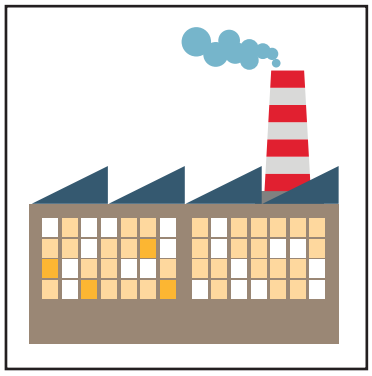

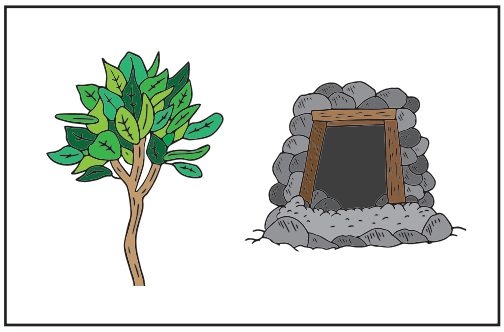

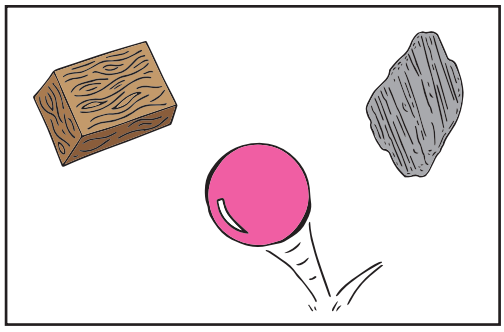

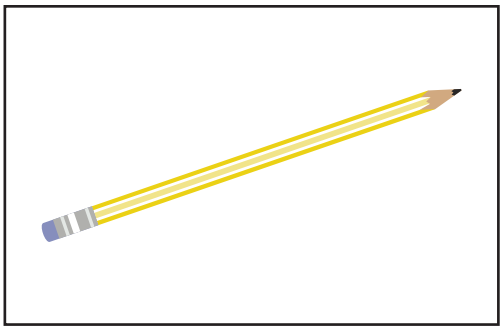

Draw a line from each picture to the correct number to put the steps of making a pencil in order.

1 → 2 → 3 → 4

FINAL

TYPES OF GOODS

Write each item from the list on the board under the correct type of good.

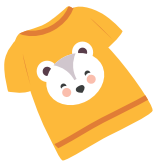 CLOTHING	
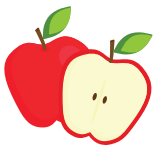 FOOD	
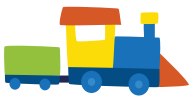 TOYS	
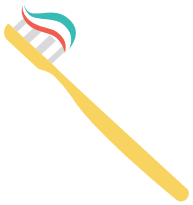 HYGIENE	

FINAL

STORES AND MARKETPLACES

Write each item from the list on the board under the place where you can buy it.

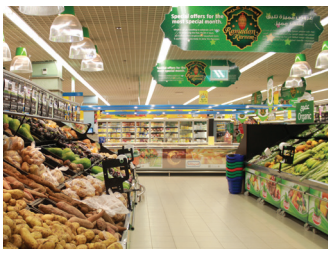

By Gyan Bahadur Khattri - Wikimedia Commons

GROCERY STORE

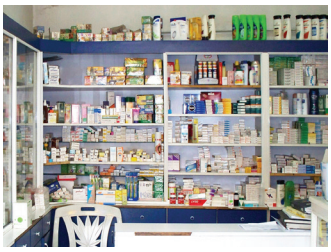

By High Contrast - Wikimedia Commons

PHARMACY

FINAL

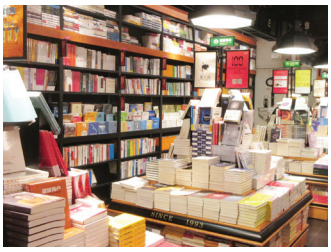

By Taihiva Idosiow - Wikimedia Commons

BOOKSTORE

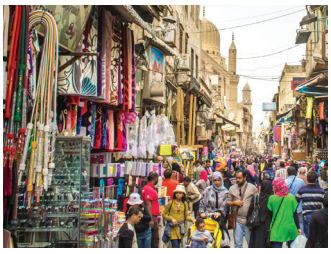

By Omar Attallah - Wikimedia Commons

MARKET

MY DAILY NEED

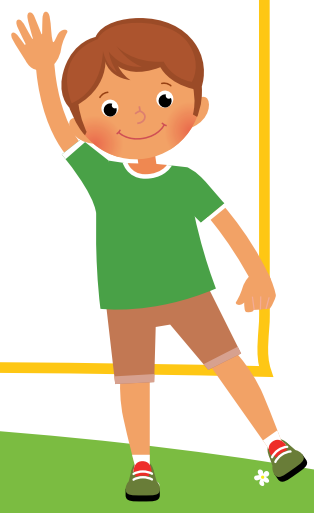

Fill in the blanks to show your learning.

One good that I use every day is _____ .

I guess that my _____ is made out of _____ .

It is a _____ type of good.

(clothing / food / toy / grooming)

I can buy my good at _____ .

(grocery store / pharmacy / bookstore / market)

Here is a drawing of my good:

FINAL

MATERIALS MAZE

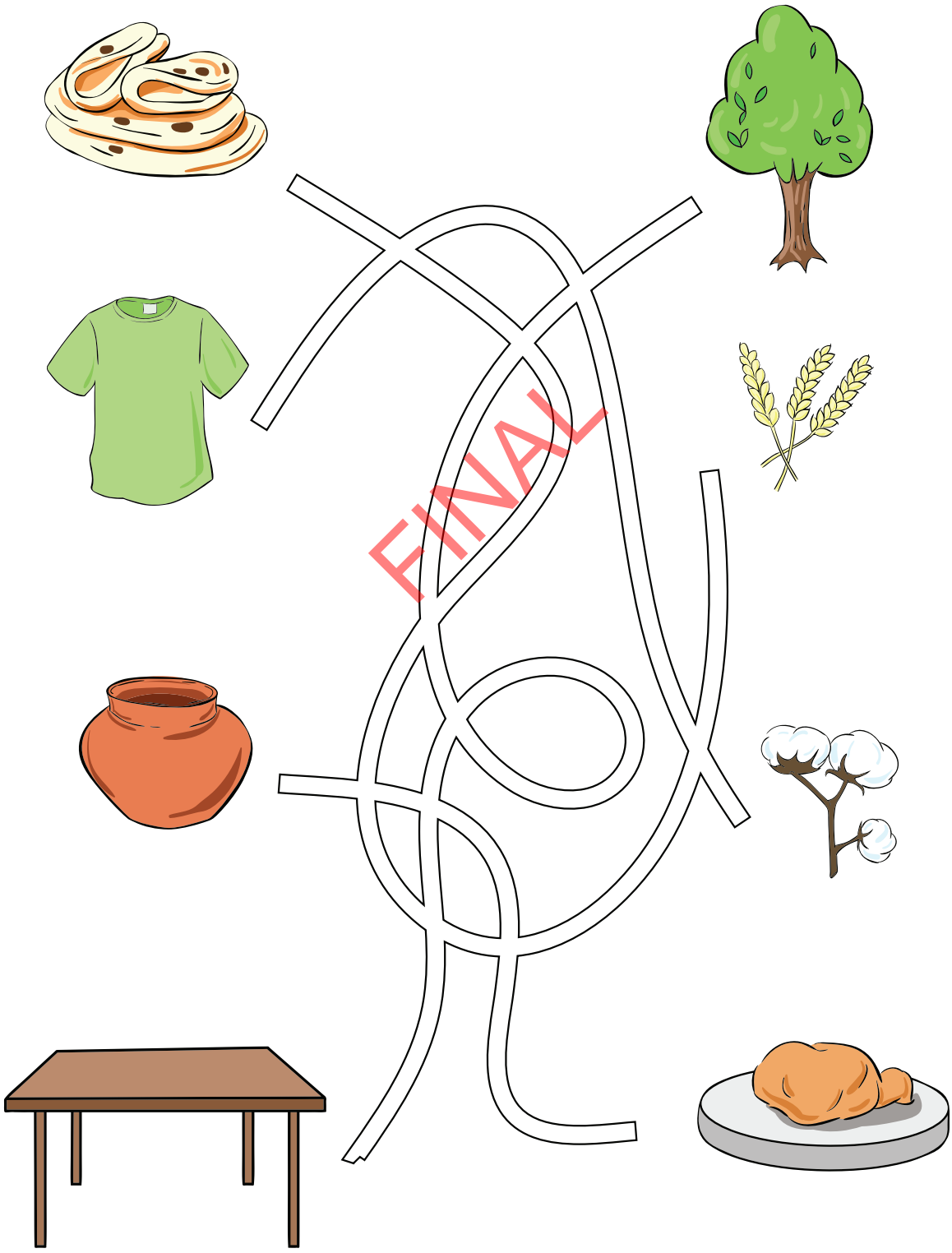

Follow each maze from the good to the resource used to make it.

LIFE CYCLE OF A PRODUCT

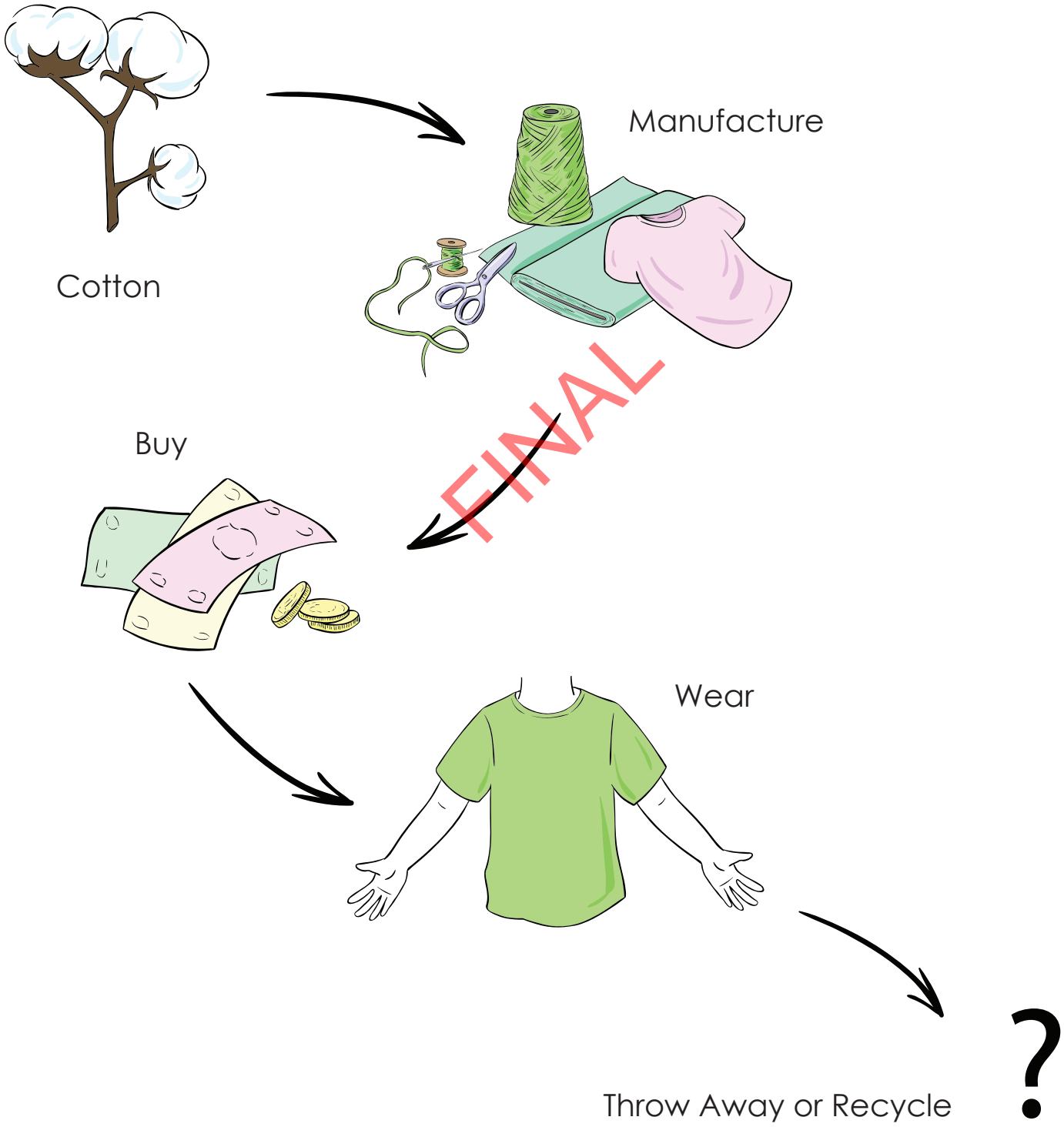

Study the diagram below to learn the stages in creating clothing. Say each word out loud as you read it.

THROW AWAY OR RECYCLE CLOTHING?

Draw and color a picture of what happens when you throw away and recycle clothing.

When I Throw Away Clothes:

When I Recycle Clothes:

FINAL

Decide if it is better to throw away or recycle your old clothing, and write a sentence explaining why.

It is better to THROW AWAY / RECYCLE my old clothing because

TECHNOLOGY AND THE T-SHIRT

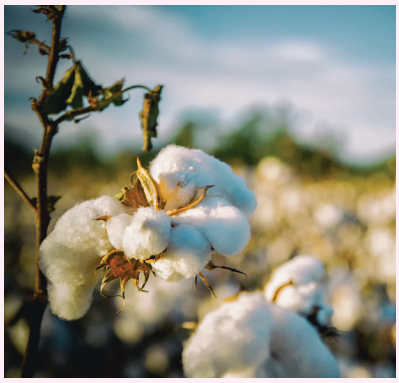

Read the text below to learn how technology helps people make clothing more easily.

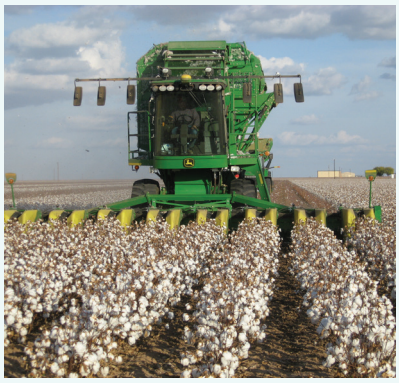

T-shirts are made from cotton. Cotton grows on plants in fields. A person needs to pick each ball of cotton from the plants.

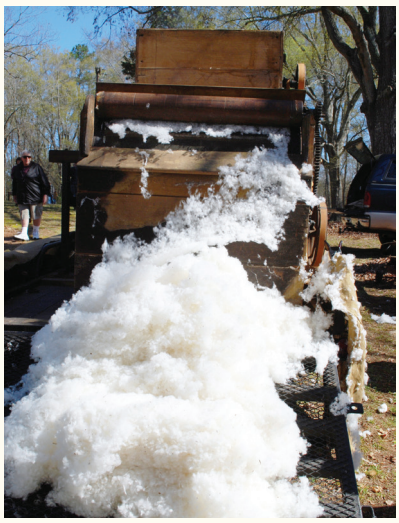

There is a machine that can help. The machine is called a cotton harvesting machine.

FINAL

By Kimberly Vardeman - Flickr: Cotton Harvest, Wikimedia Commons

The first step to turn cotton into cloth is to separate it from the seeds. There is a machine that can help. The machine is called a cotton gin .

TECHNOLOGY AND THE T-SHIRT

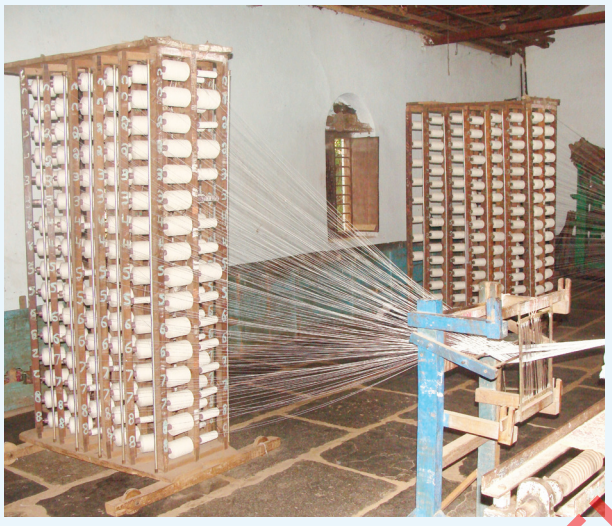

Read the text below to learn how technology helps people make clothing more easily.

The second step to turn cotton into cloth is to spin it into yarn. Yarn is then woven into fabric. There is a machine that can help. The machine is called a loom .

FINAL

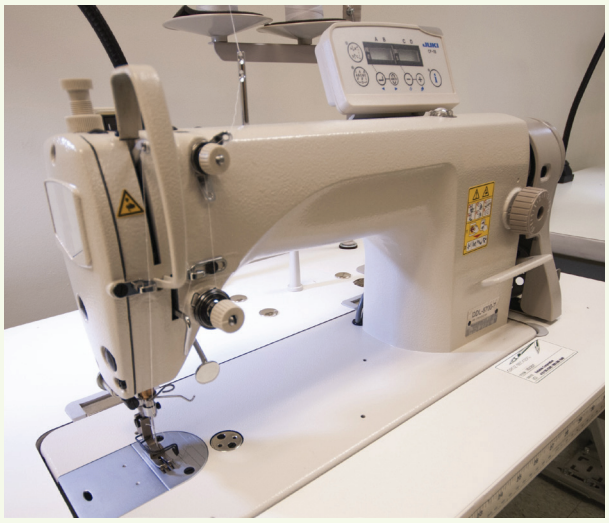

To turn fabric into a T-shirt, the fabric is cut to the correct size and shape. The fabric is then sewn together. There is a machine that can help. The machine is called a sewing machine.

TECHNOLOGY IN MY DAY

Draw a picture of a technology you use to help you live, work, and play. Then, write what that technology helps you do.

	TECHNOLOGY:	HELPS ME TO:
LIVE		
WORK		
PLAY		

FINAL

THE HOMEWORK MACHINE

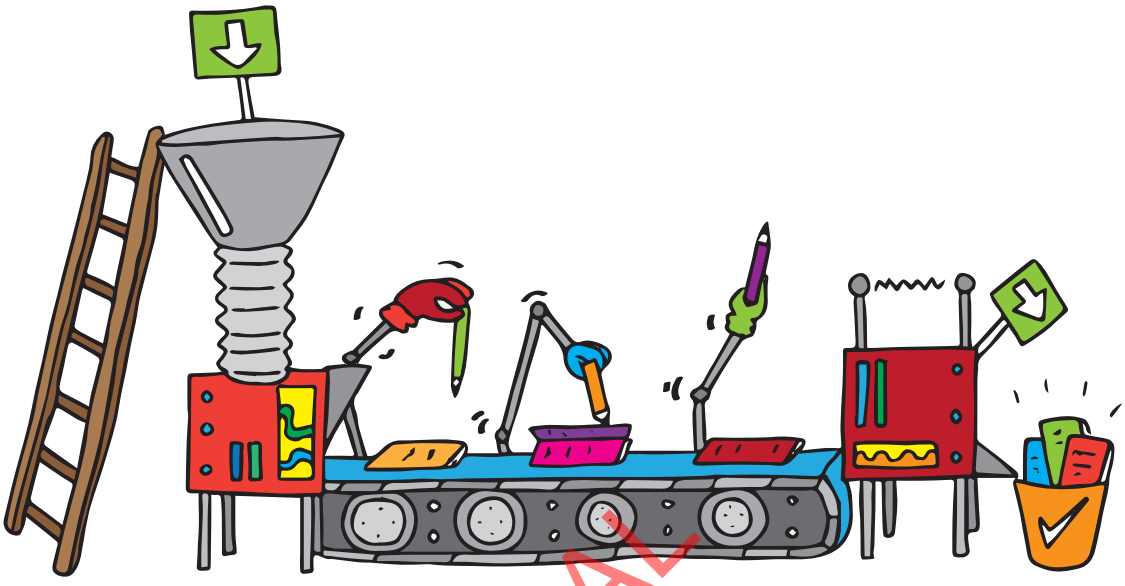

Read the story below about Samir's invention.

FINAL

Samir loves to play football. He plays football every night. He plays football all day when he does not have school. When Samir has homework, he cannot play football.

"I wish I did not have homework," Samir thinks. "Then I could play football all the time." Samir has an idea. He will invent a machine to do his homework. Then he can play more football.

Samir uses his imagination. He draws a picture of the homework machine. He makes a list of what the homework machine can do.

Then he asks his friend for help. Samir is ready to build his invention. Now he can play more football.

MY INVENTION

Write down something you or your family needs help doing more easily. Then, write down your idea for a machine or equipment that you can invent to help.

We need help with: _____.

This technology could help: _____.

FINAL

Draw and color a picture of what your invention would look like.

MY INVENTION CAN HELP

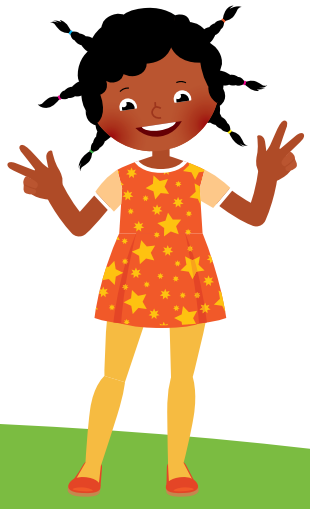

Write or draw a list of what your invention will do.

FINAL

MY FRIEND CAN HELP

Write down one question your friend has about your invention.

In the box, write or draw how you can change your invention to answer your friend's question.

FINAL

APPLIANCES

In each box, complete the drawing of an appliance. Then, match each appliance with the correct action.

Cool the air

Heat up food

Clean clothes

Keep food cold

Find information

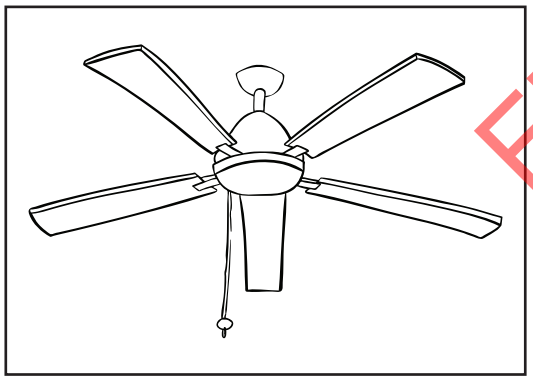

FINAL

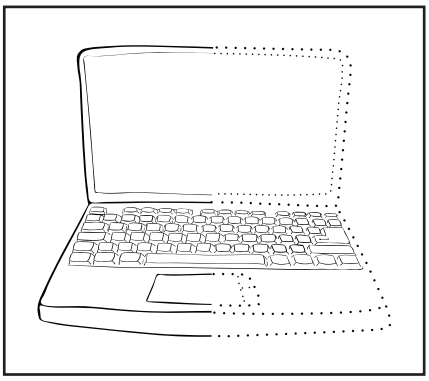

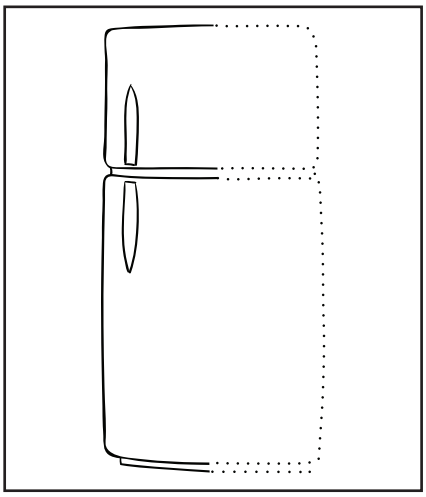

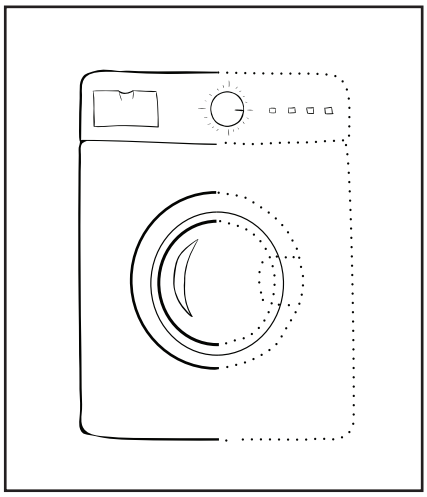

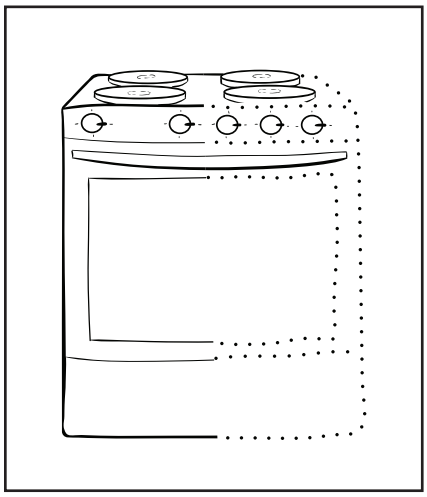

CONSERVING WATER

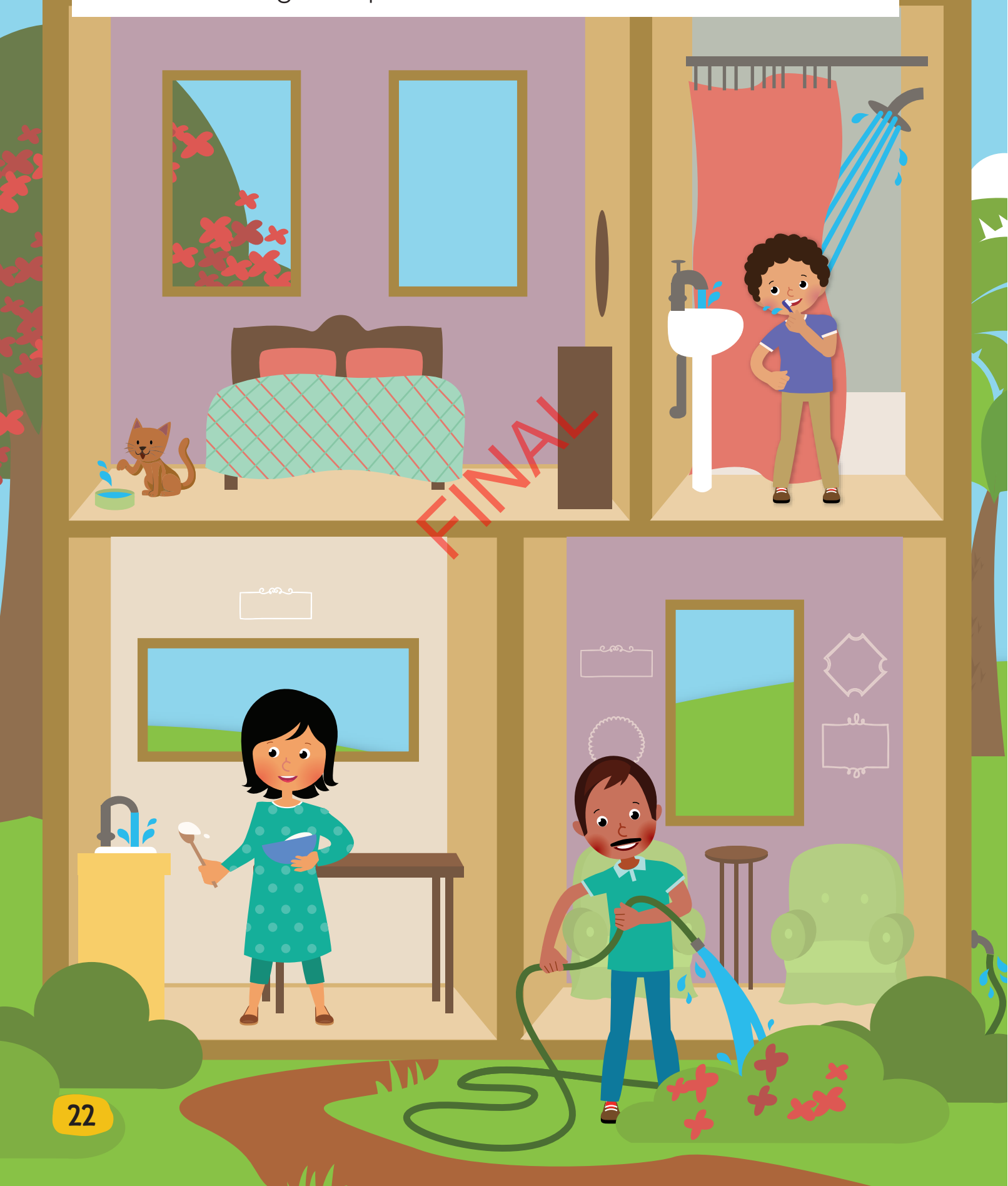

Study the home below. Circle places where you could do something to help conserve water.

FINAL

WATER PLEDGE

Complete the pledge below. Draw a picture to show your promise.

I PLEDGE TO CONSERVE WATER AT HOME. I WILL DO THIS BY:

FINAL

This is how I can conserve water at home:

TURNING WHEAT INTO BREAD

Read the story about how wheat becomes bread.

Farmer Adel has a wheat field. Each season, he plants seeds and waits for his wheat to grow.

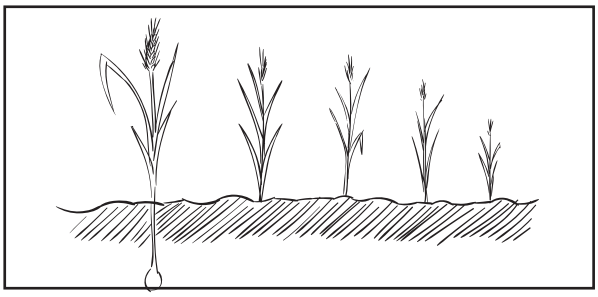

After Farmer Adel's wheat is grown, he uses his tractor to harvest the wheat.

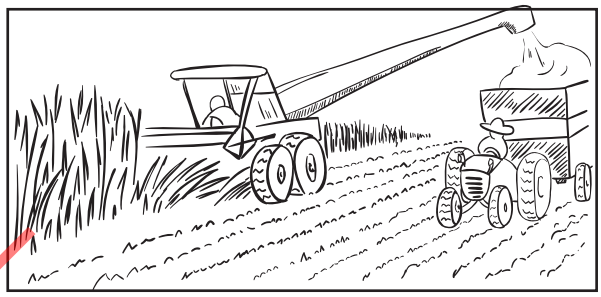

Farmer Adel sends his wheat to a factory to make flour.

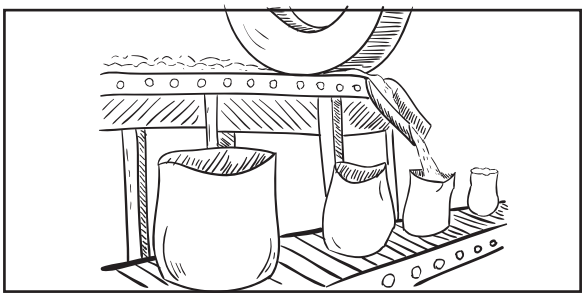

Baker Hani uses the flour to make bread. He sells the bread in his shop.

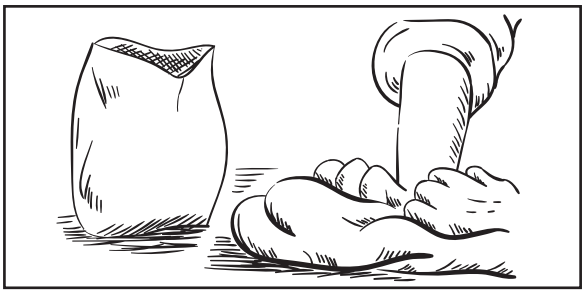

People buy the bread from the bakery to eat it with supper.

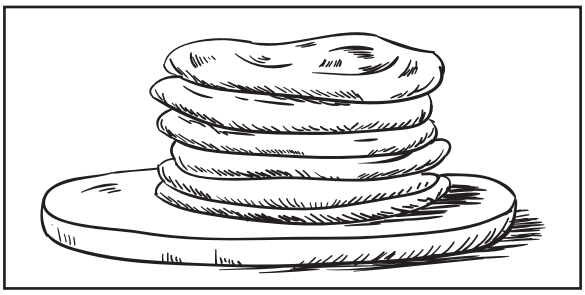

FINAL

THE LIFE CYCLE OF BREAD

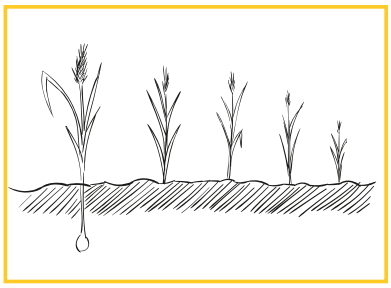

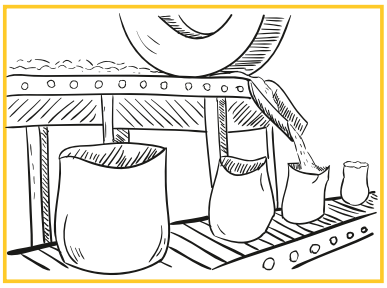

Draw the missing stages to complete the life cycle of bread.

START

FINAL

FINISH

FINAL

THANK-YOU CARD

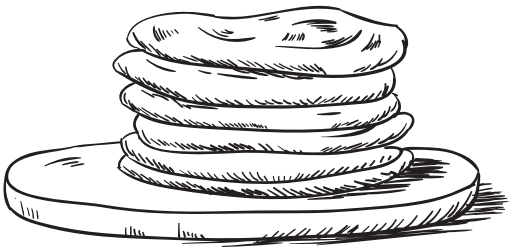

Fill in the card below to thank a baker in your community and invite him or her to your classroom celebration.

FINAL

Cut out your thank-you card. Your teacher will deliver it to a baker in your community.

FINAL

BREAD IN A BAG

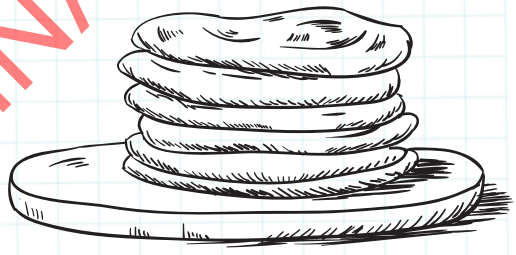

This is the recipe we will use to make our bread dough. Later, you can share it with your family to make bread at home.

Ingredients:

- 240g of Flour
- 5ml of Salt
- 180ml of Milk
- 15ml of Olive Oil
- Large Plastic Bags
- Baking Sheet
- Parchment Paper

FINAL

Instructions

- Mix flour and salt together in the bag.
- Add milk and oil to bag.
- Zip bag closed, and squeeze bag until all ingredients are mixed and smooth.
- Lightly flour the table. Dump dough out and knead for 10–15 minutes.
- Divide dough into 4 equal pieces.
- Use rolling pin to roll each piece flat. Place pieces on baking sheet lined with parchment paper.
- Bake for 8–10 minutes in the oven.

BREAD IS GOOD

Draw and color a picture of you or your family enjoying bread. Complete the sentence below the picture.

FINAL

Bread is good because _____ .

HOW BUSINESS WORKS

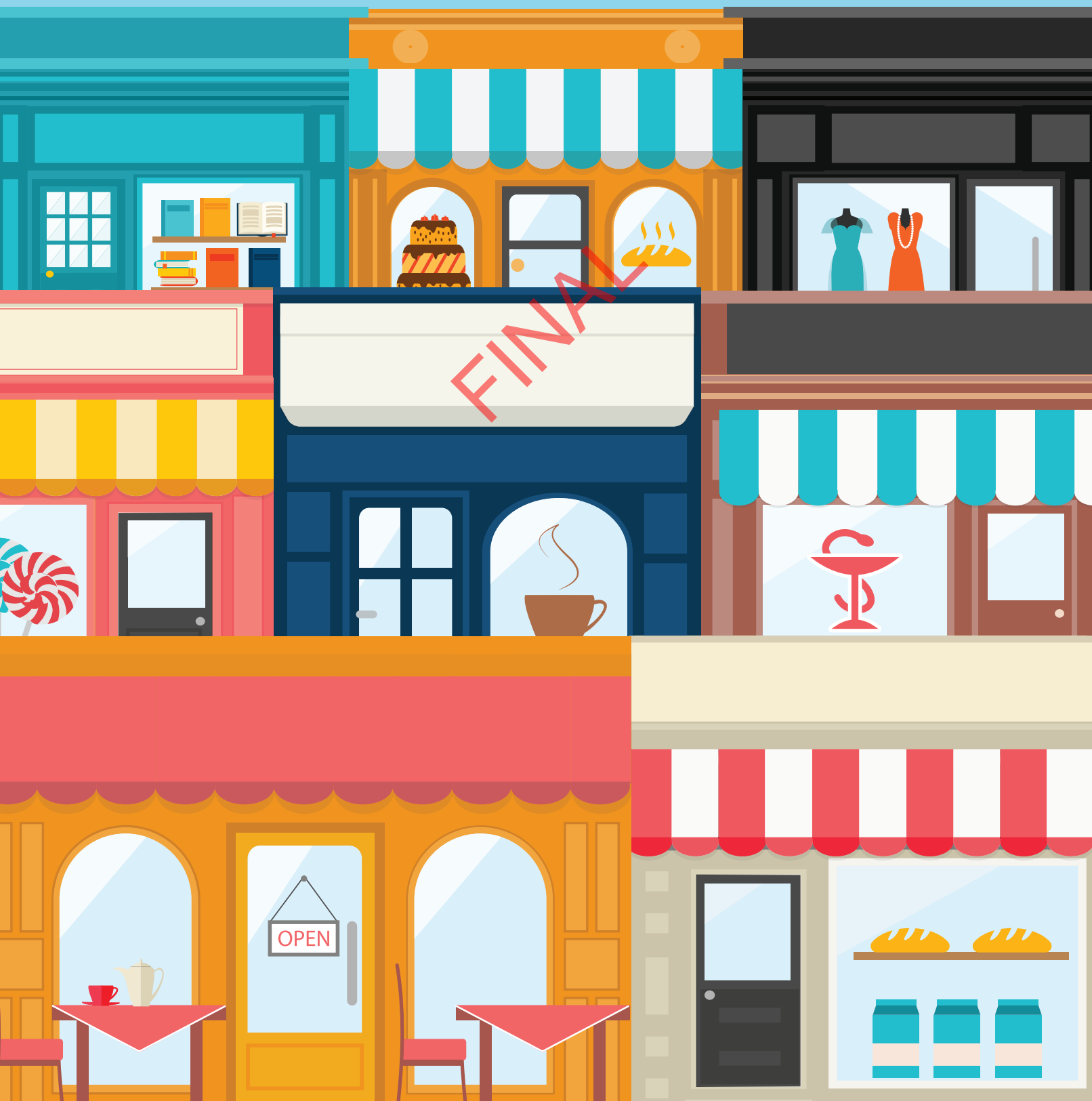

FINAL

FINAL

COMMUNITY BUSINESSES

Cut out each business.

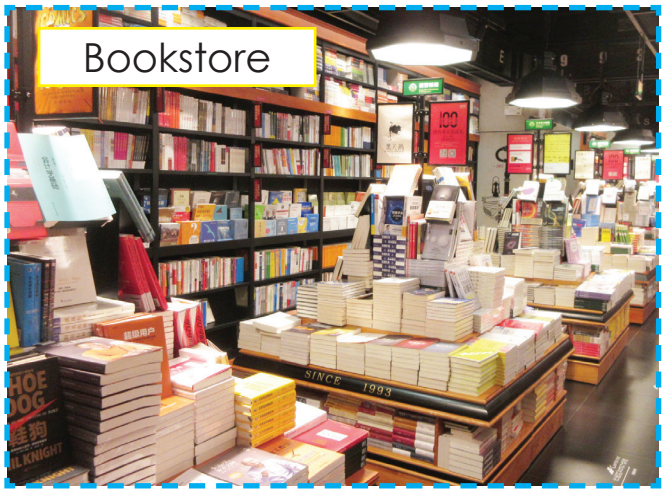

By Taihiva Idosiow - Wikimedia Commons

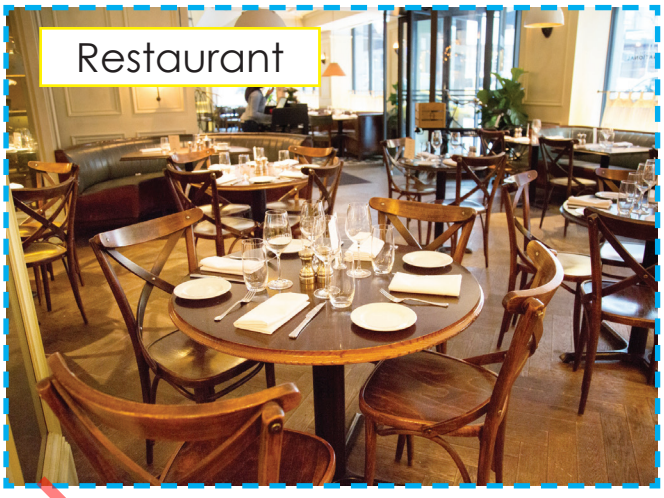

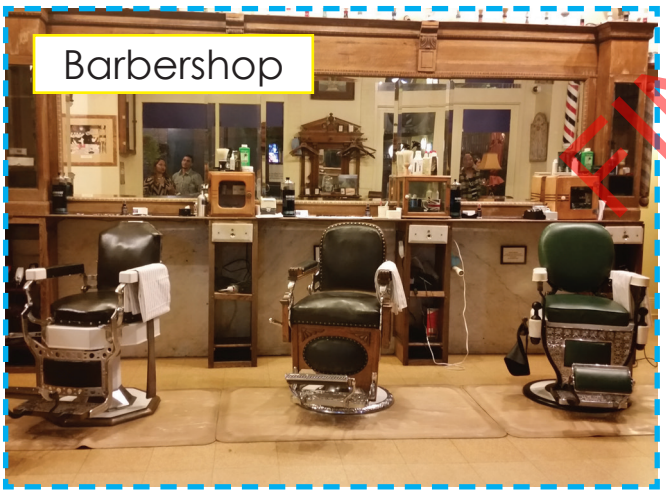

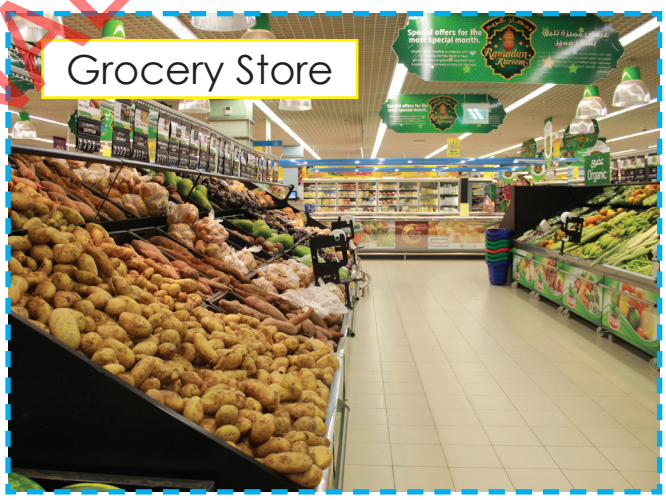

By Gyan Bahadur Khatri - Wikimedia Commons

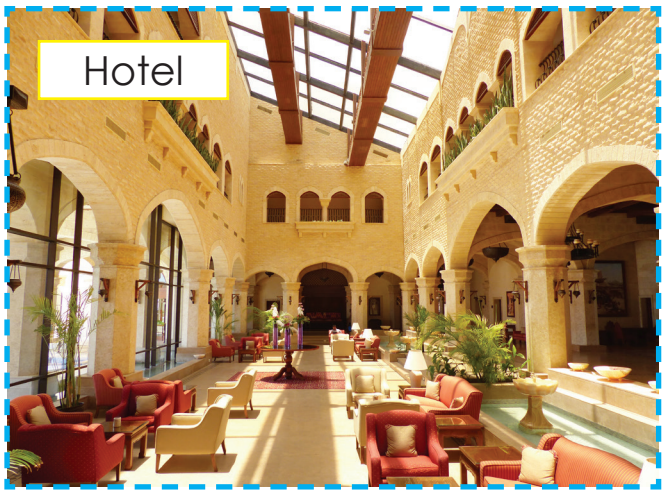

By Simplex2 - Wikimedia Commons

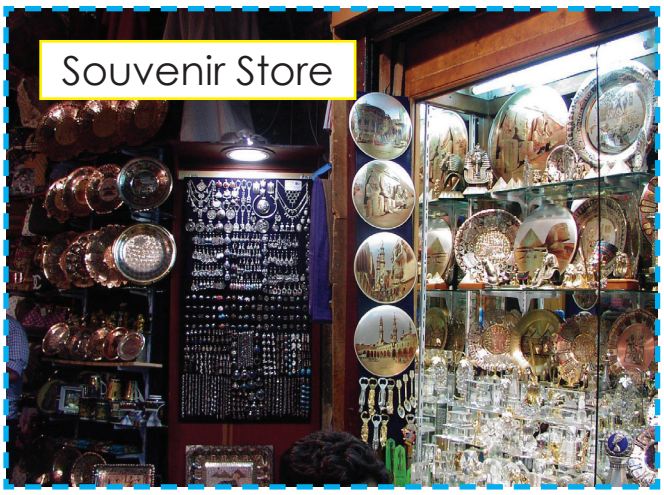

By Mmelouk - Wikimedia Commons

FINAL

FINAL

GOODS AND SERVICES

Draw a business that sells goods. Draw a business that sells a service. Complete the sentences.

A _____ sells **goods** like _____

_____

FINAL

A _____ sells **service** of _____

_____

AT WORK

Read the text below. Underline the **PLACE** in blue. Underline the **JOB** in green. Underline the **TOOLS** in orange.

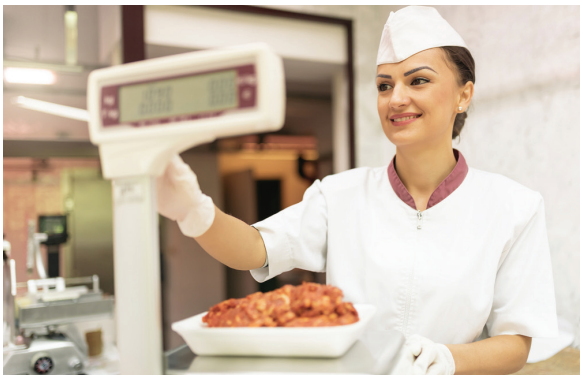

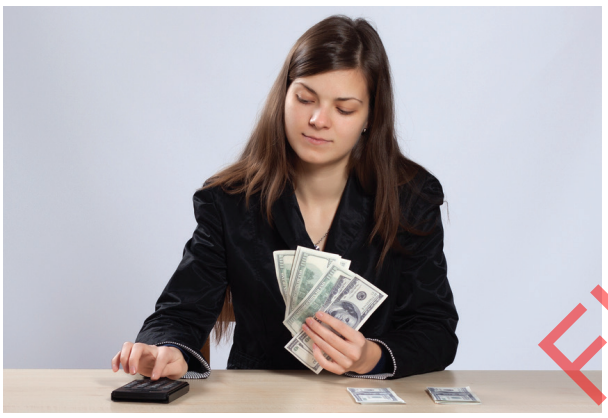

This is a meat market. A butcher works at the meat market. The butcher cuts the meat with a knife. The butcher uses a scale to weigh the meat.

This is a bank. A teller works at the bank. The teller adds up money with a calculator. The teller types amounts of money into the computer.

FINAL

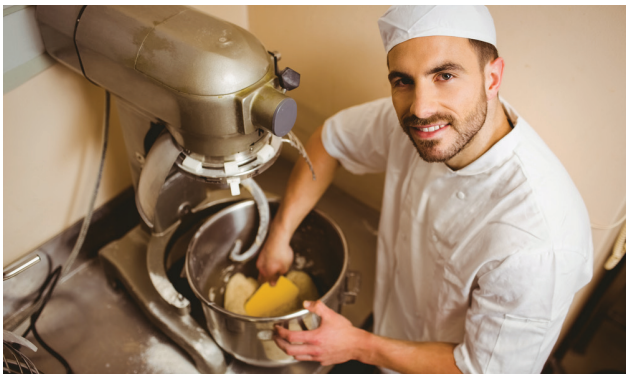

This is a bakery. A baker works at the bakery. The baker uses a mixer to mix the ingredients. The baker puts the bread in the oven to cook.

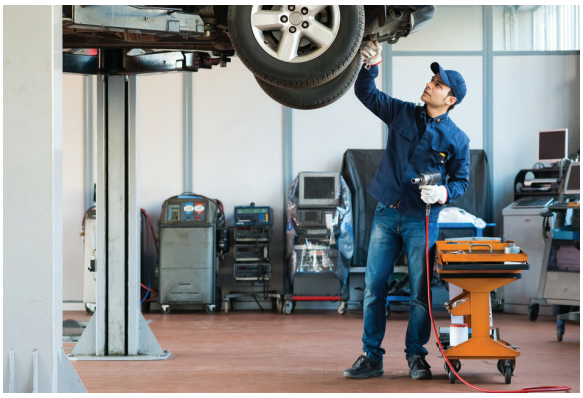

This is a garage. A mechanic works at the garage. The mechanic changes a tire with a wrench. The mechanic uses a funnel to change the oil.

MIXED UP WORK

Match the job with the correct place and tools.

PLACE	JOB	TOOL
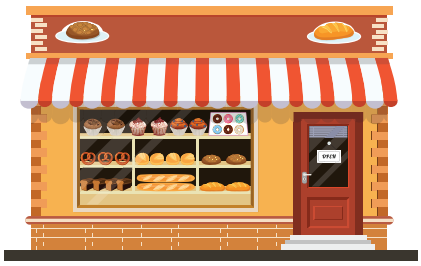	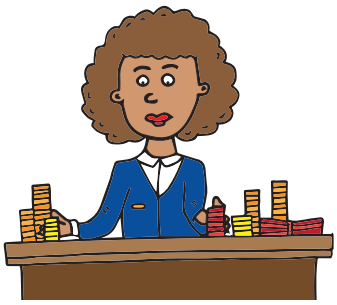	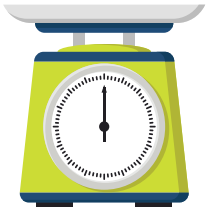
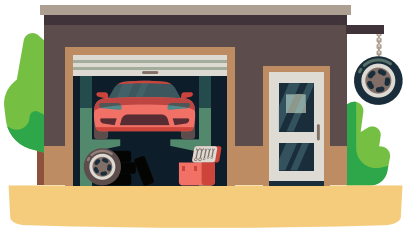	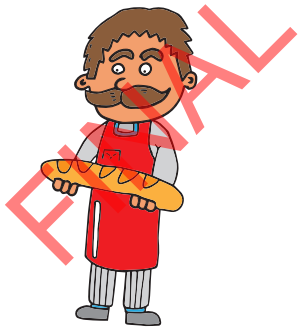	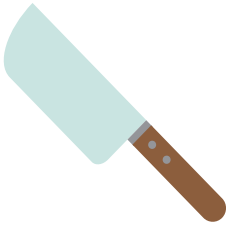
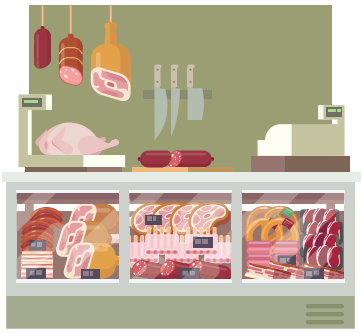	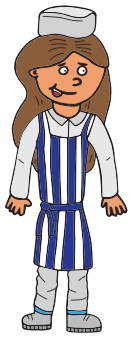	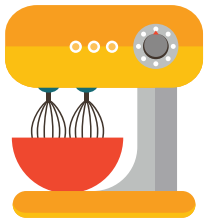
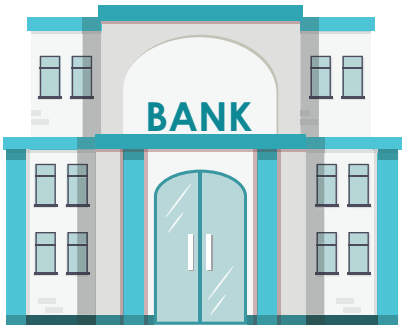	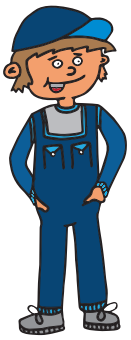	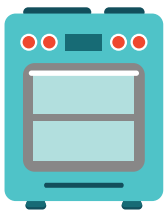
		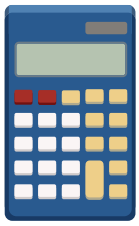
		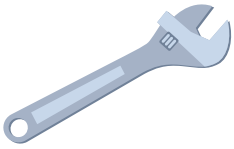

FINAL

MY COMMUNITY BUSINESS

Complete the sentences to describe the business you drew.

In my community, there is a _____ .

A _____ works here.

They use _____ and _____ .

FINAL

"LIVING THINGS" SONG

LIVING THINGS

Living things all grow and change, grow and change,
grow and change
Living things all grow and change
Non-living things do not.

Living things need food and water, food and water,
food and water
Livings things need food and water
Non-living things do not.

Living things need air to breathe, air to breathe,
air to breathe
Living things need air to breathe
Non-living things do not.

Living things move on their own, on their own,
on their own
Living things move on their own
Non-living things do not.

FINAL

LIVING OR NON-LIVING GOODS

Use your pencil to circle the goods that are living. Put an "X" through the goods that are non-living.

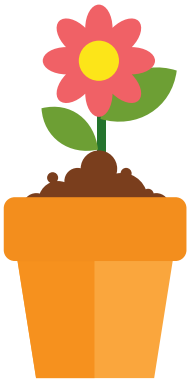

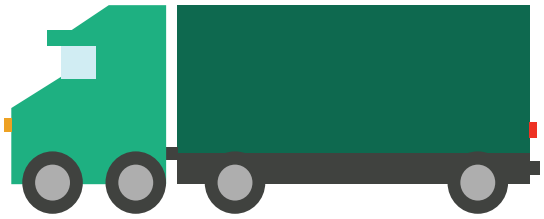

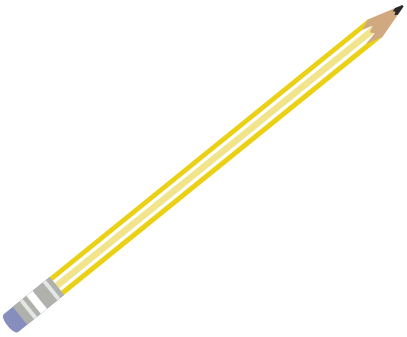

FINAL

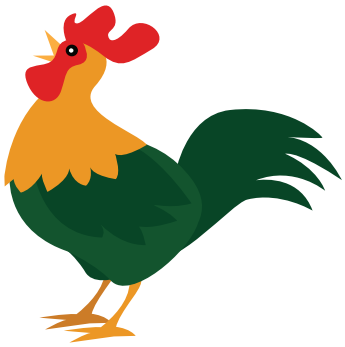

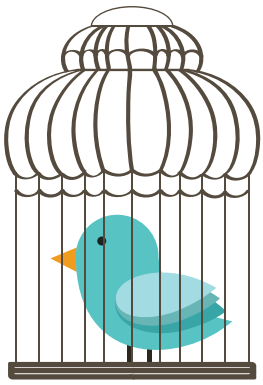

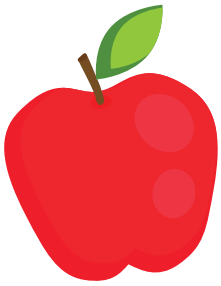

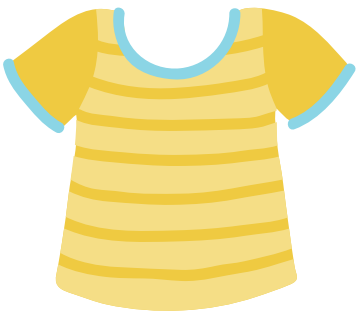

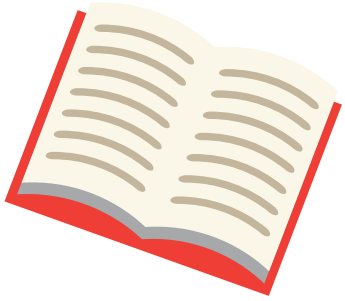

MAN-MADE

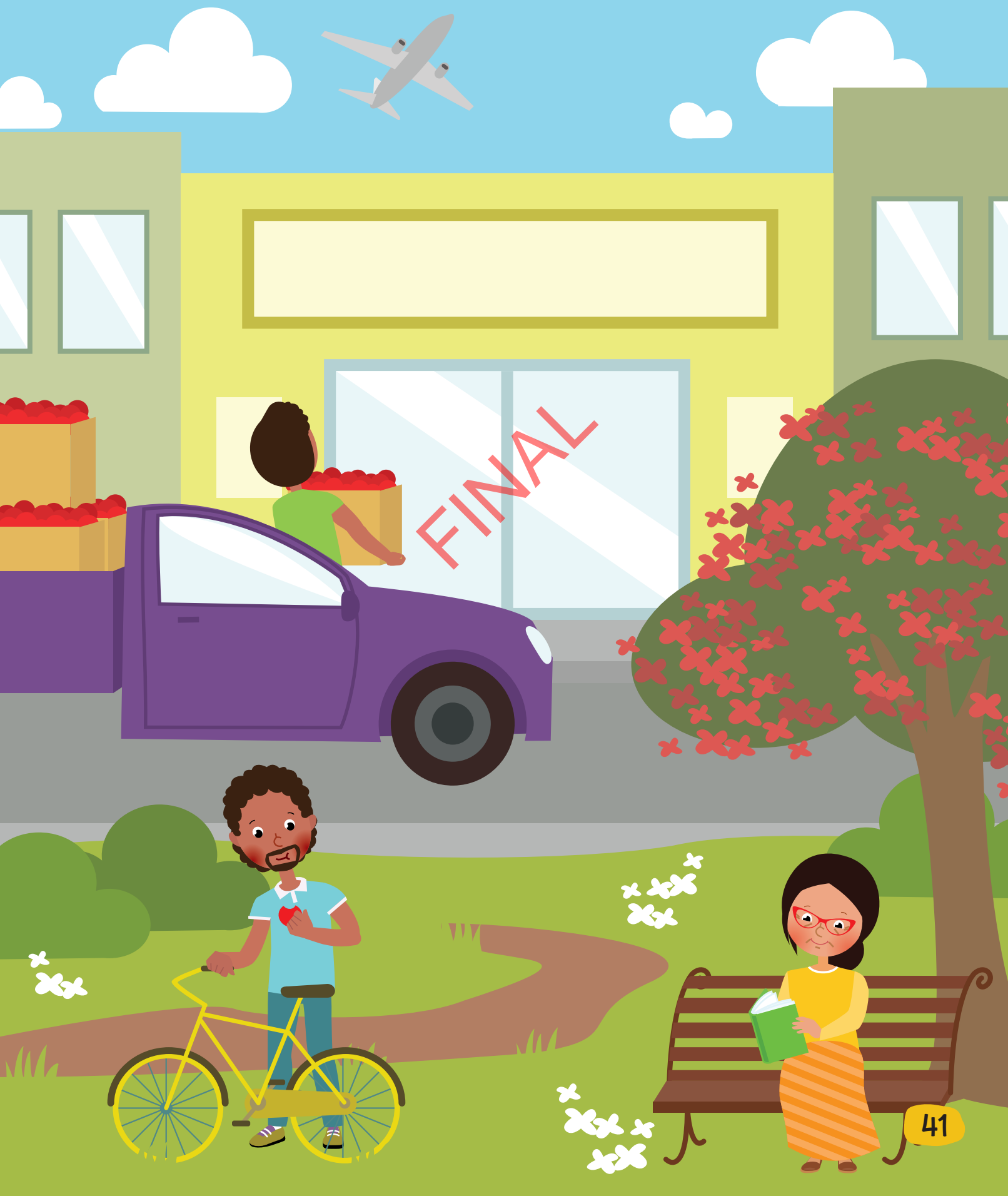

Look at the picture below. Circle the things that are man-made.

TYPES OF TRANSPORTATION

Use your crayons to color the pictures of the types of transportation that would be used to move goods.

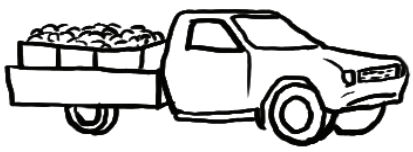

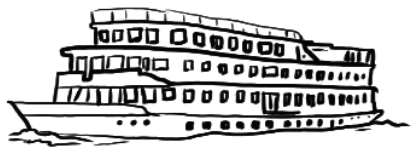

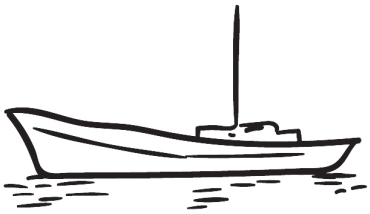

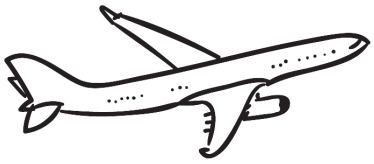

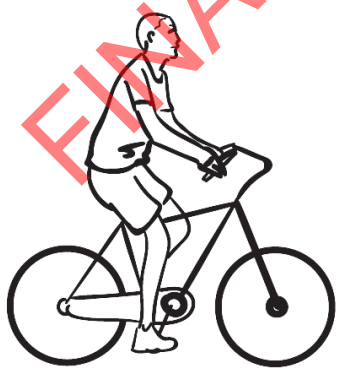

FINAL

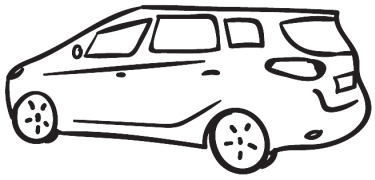

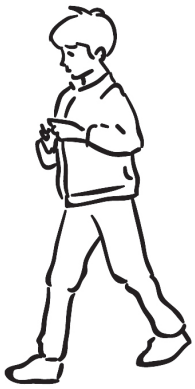

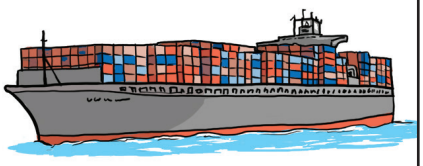

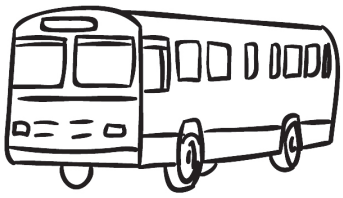

MAGNET INVESTIGATION

Use your scissors to cut out each item from your investigation box.

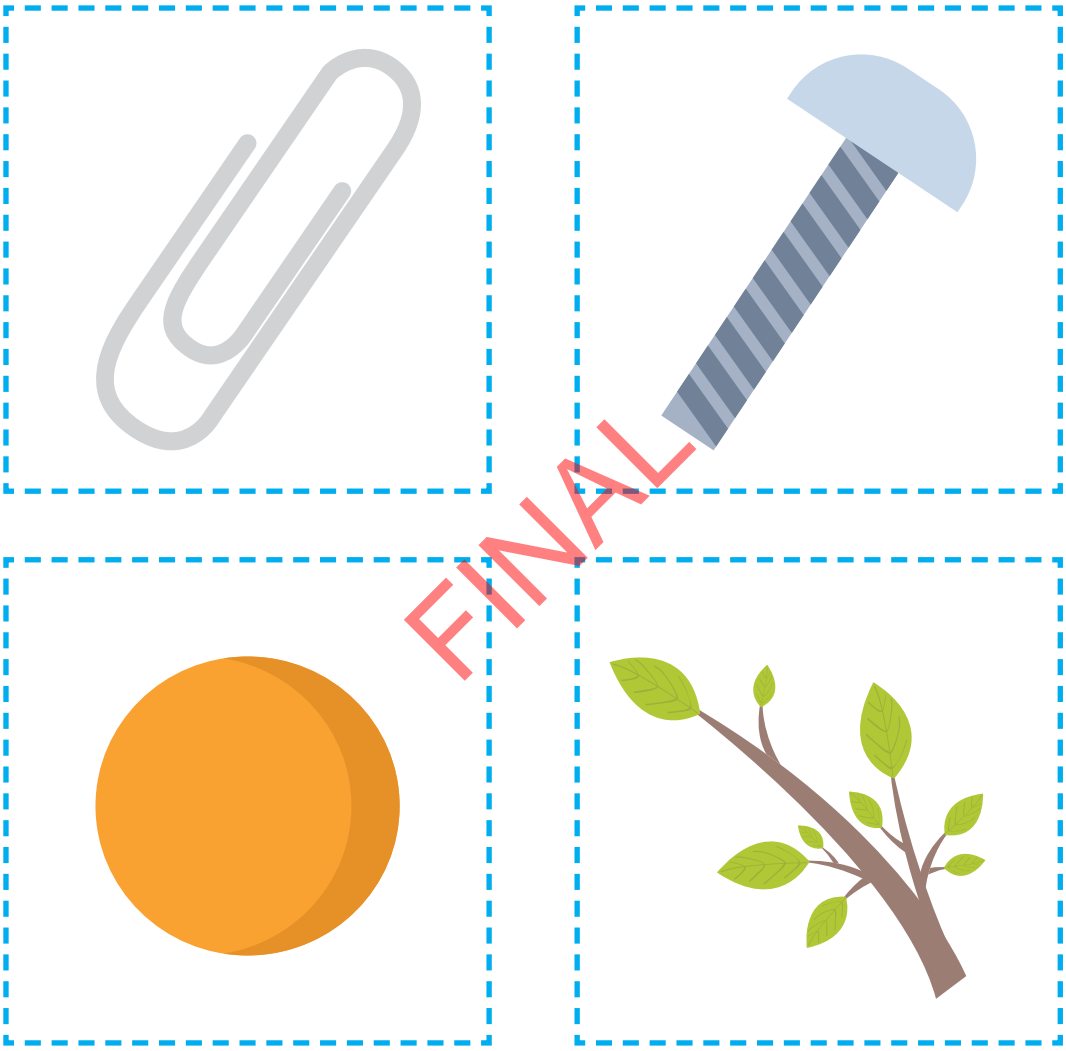

FINAL

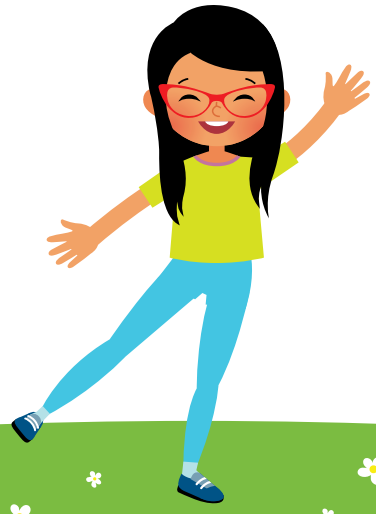

FINAL

DOES IT ATTRACT?

Test each item in your investigation box using your magnet. If the item sticks to the magnet, glue the picture in the "YES" column. If the item does not stick to the magnet, glue the picture in the "NO" column.

YES	NO

FINAL

Complete the definition of "magnet."

A magnet _____ .

COMPASS

Compare the pictures.

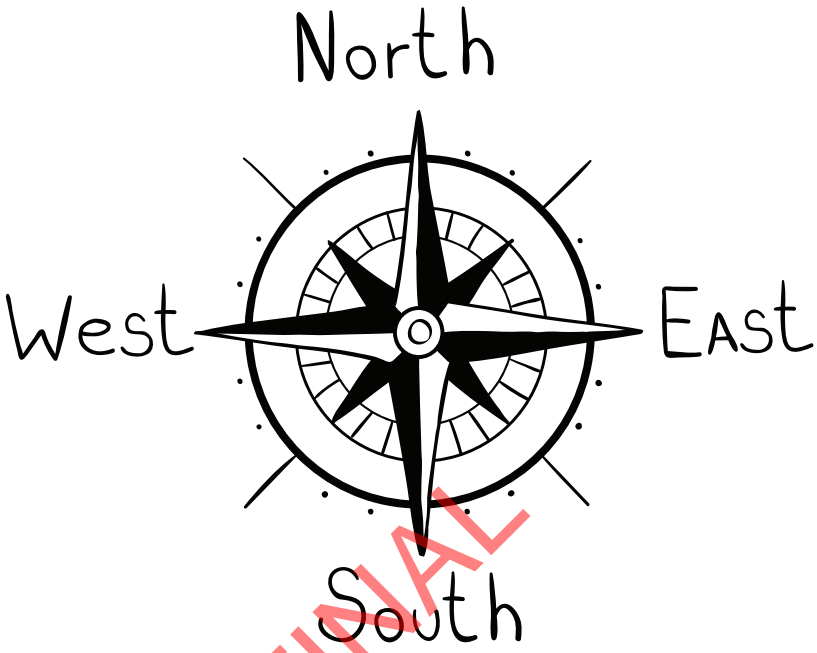

FINAL

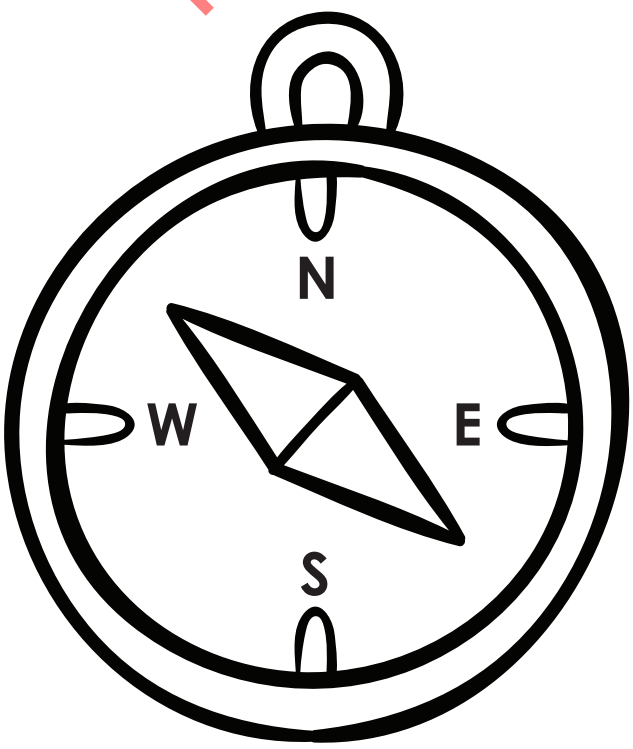

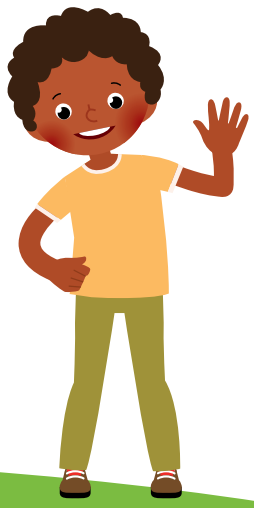

HOW THE SUN MOVES

Use your pencil to draw the sun rising. Then, draw an arrow showing the direction the sun will travel throughout the day.

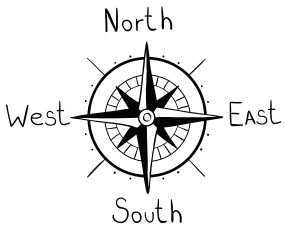

FINAL

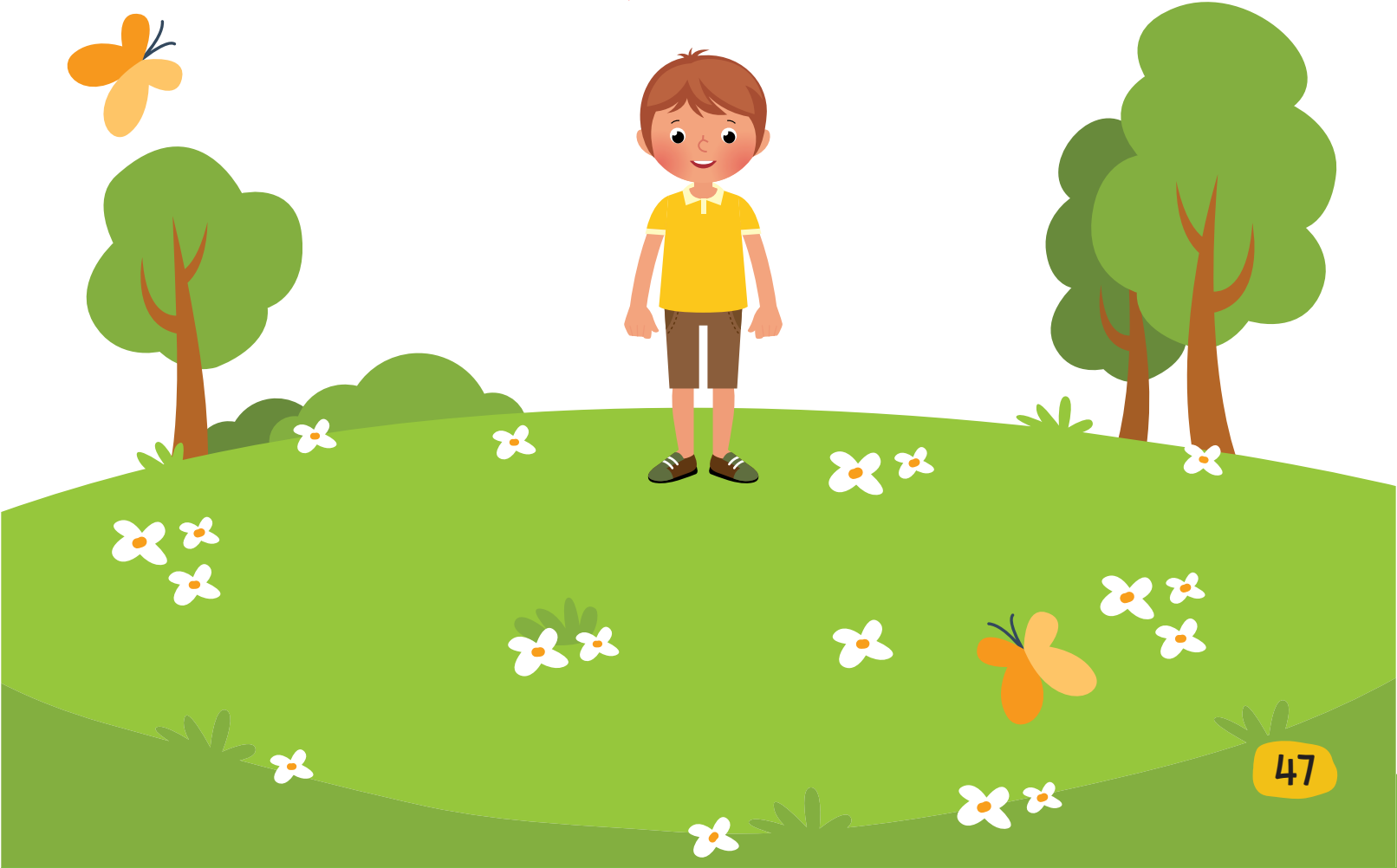

A TOURIST FOR A DAY

Imagine you are a tourist in town for a day. Write a business you will visit at each time shown on the clocks.

School

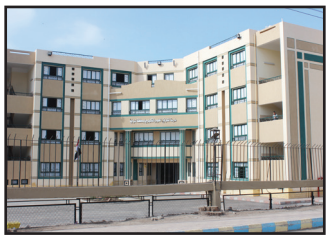

By Kamal Osama Elgazzar - Wikimedia Commons

Restaurant

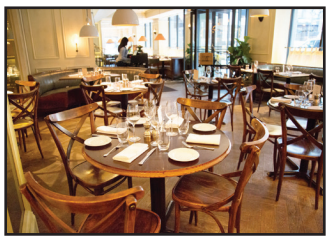

Auto Garage

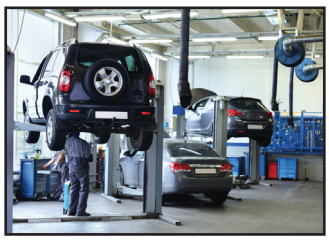

Museum

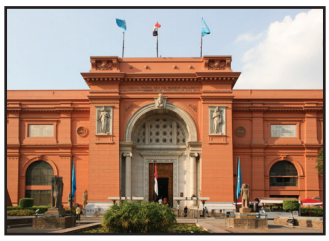

By Diego Delso -Wikimedia Commons

Bakery

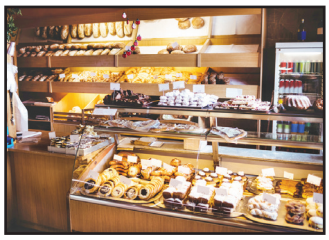

Souvenir Store

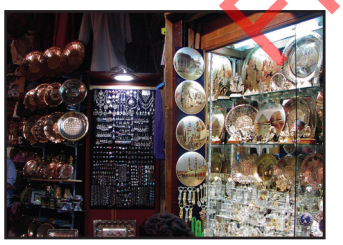

By Mmelouk - Wikimedia Commons

Hotel

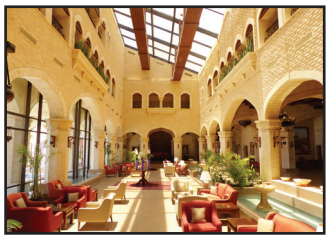

By Simplex2 - Wikimedia Commons

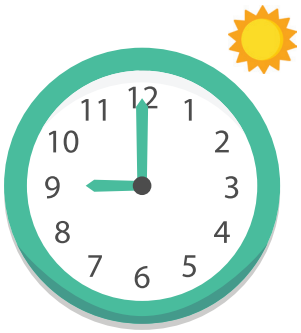

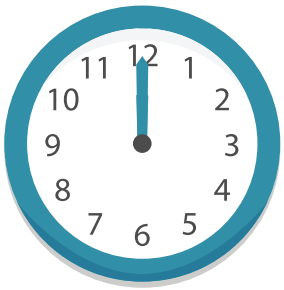

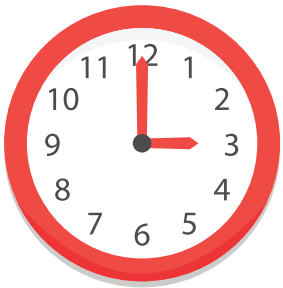

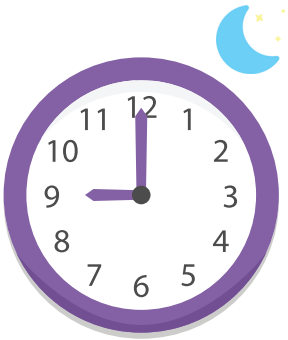

FINAL

COLLAGE

Cut and paste images to create a collage.

FINAL

DESTINATION EGYPT

Imagine you are a tourist flying to Egypt on a vacation. Answer the question. Complete the statement.

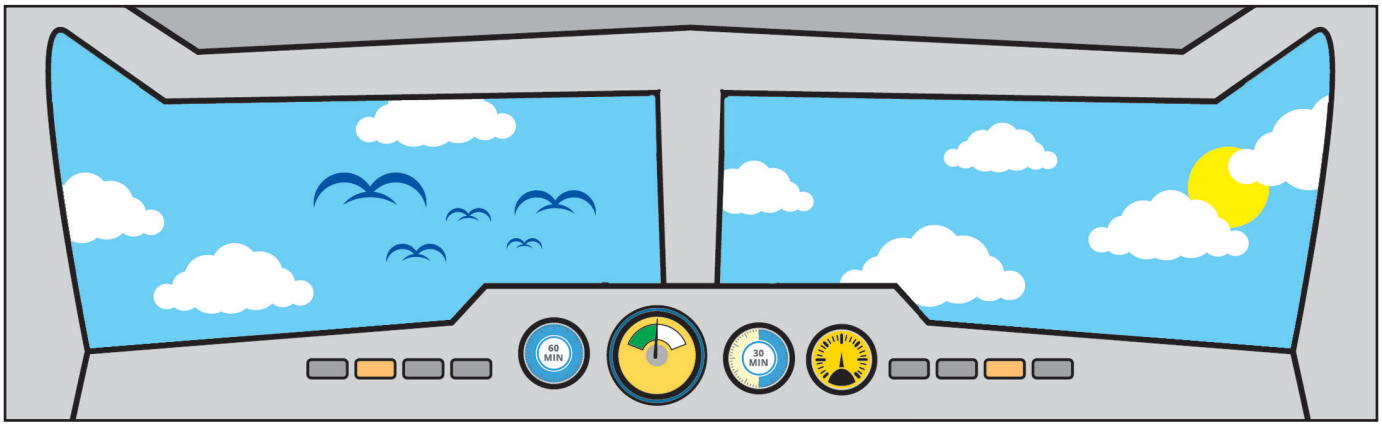

Where did you begin your flight? Circle a country. Trace the flight path.

FINAL

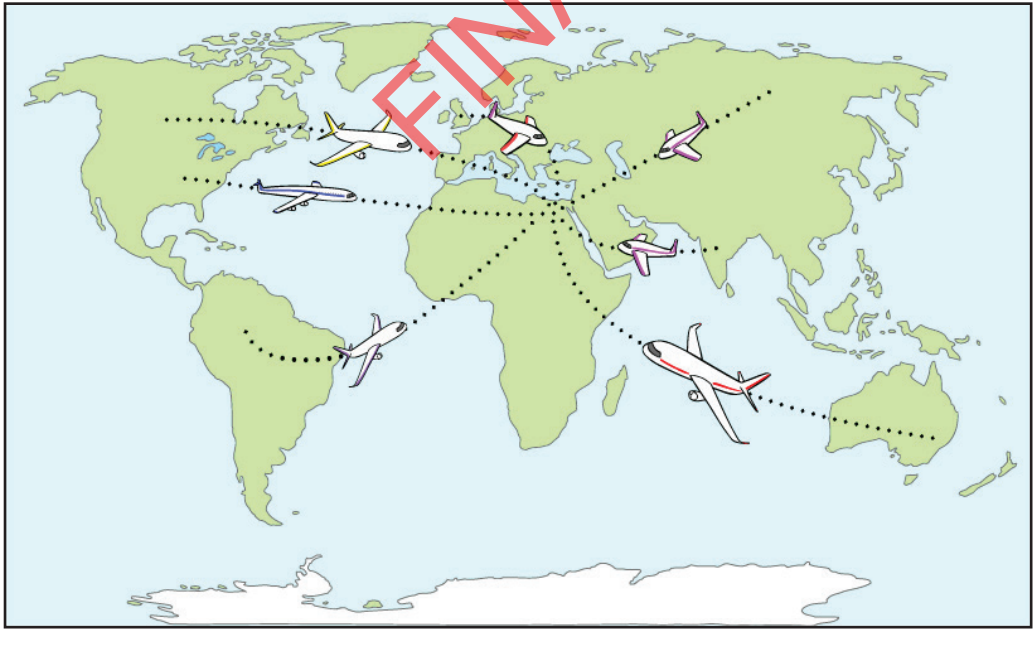

I am excited to visit Egypt because _____

_____

_____

_____

COMMUNITY TOUR

Read the comments below. Then write three more comments. Cut out each box. Place each comment on the business or landmark you think deserves it most.

Delicious food.

Great service.

My favorite place.

Wonderful store.

I love what I bought here.

FINAL

FINAL

LETTER HOME

Write a letter to a friend at home. Tell your friend about your vacation. Fill in the blanks to complete the letter.

Dear _____ ,
(name of friend)

We just visited Egypt.
We saw many businesses and landmarks.

_____

My favorite place was _____ .

_____ _____

I bought a _____ at a _____ store.

_____

The food was delicious at _____ .

Wish you were here too.

Sincerely,

_____

_____
(your name)

FINAL

FINAL

HOW THE WORLD WORKS CHAPTER 3

BUYING, SELLING, AND SAVING

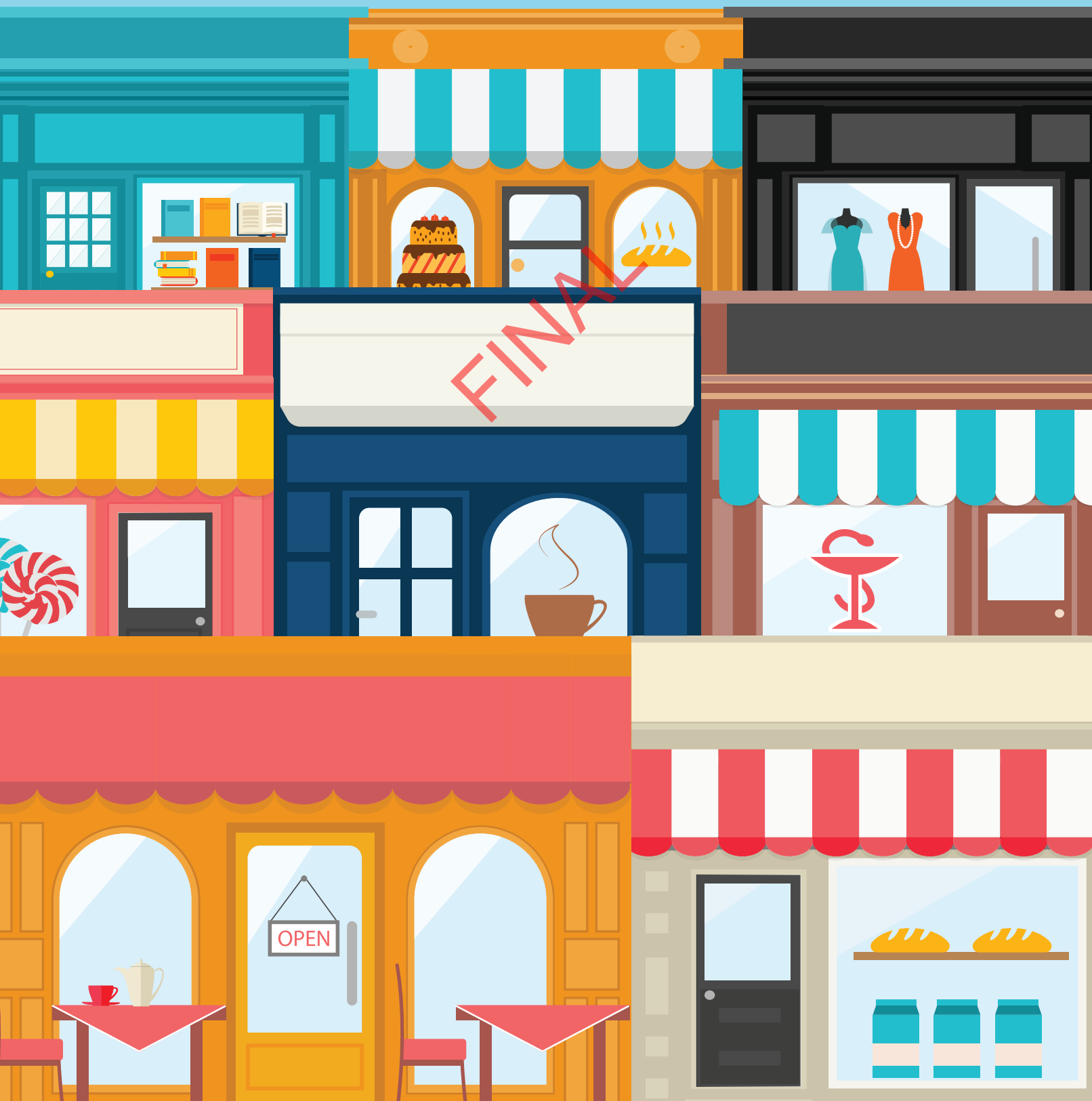

FINAL

FINAL

PERSONAL HYGIENE

Look at the pictures. Use the Word Bank to write the names of tools used on the lines. Some answers may be used more than once.

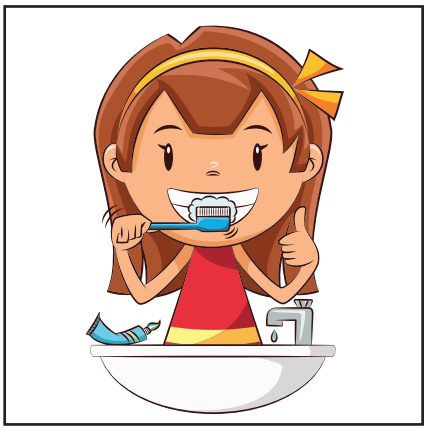

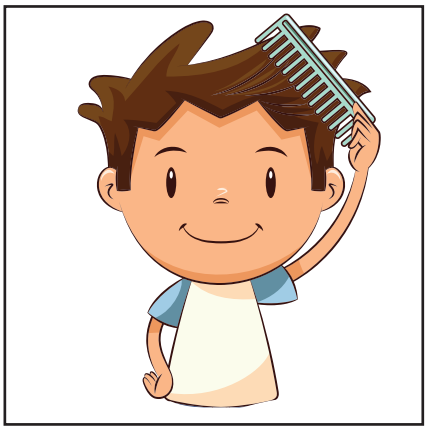

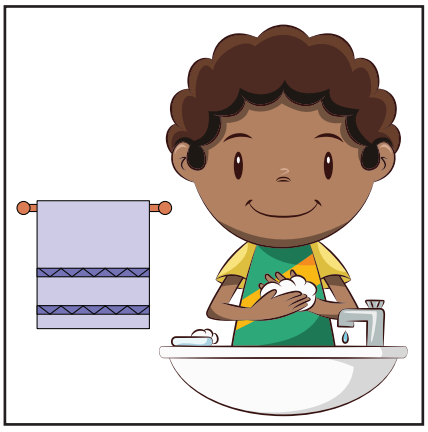

FINAL

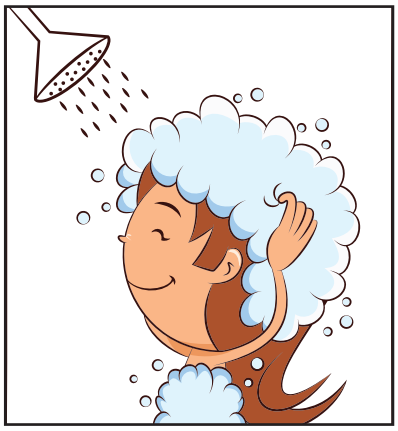

Toothbrush | Soap | Shampoo | Toothpaste | Towel | Comb

CONSERVE WATER

Sing the song. Underline ways to conserve water.

Conserve water every day,
Every day, every day.
Conserve water every day,
Please do not waste it.

Turn it off when not in use,
Not in use, not in use.
Turn it off when not in use,
Please do not waste it.

Shorter showers save water,
Save water, save water.
Shorter showers save water,
Please do not waste it.

Tell adults about a leak,
About a leak, about a leak.
Tell adults about a leak,
Please do not waste it.

Conserve water every day,
Every day, every day.
Conserve water every day,
Please do not waste it.

FINAL

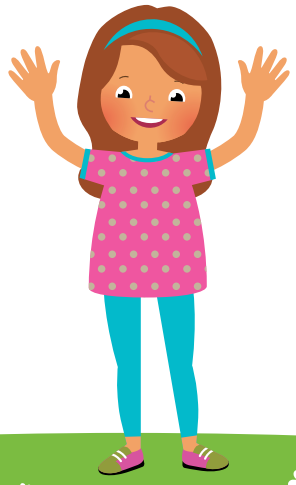

DAILY DIET

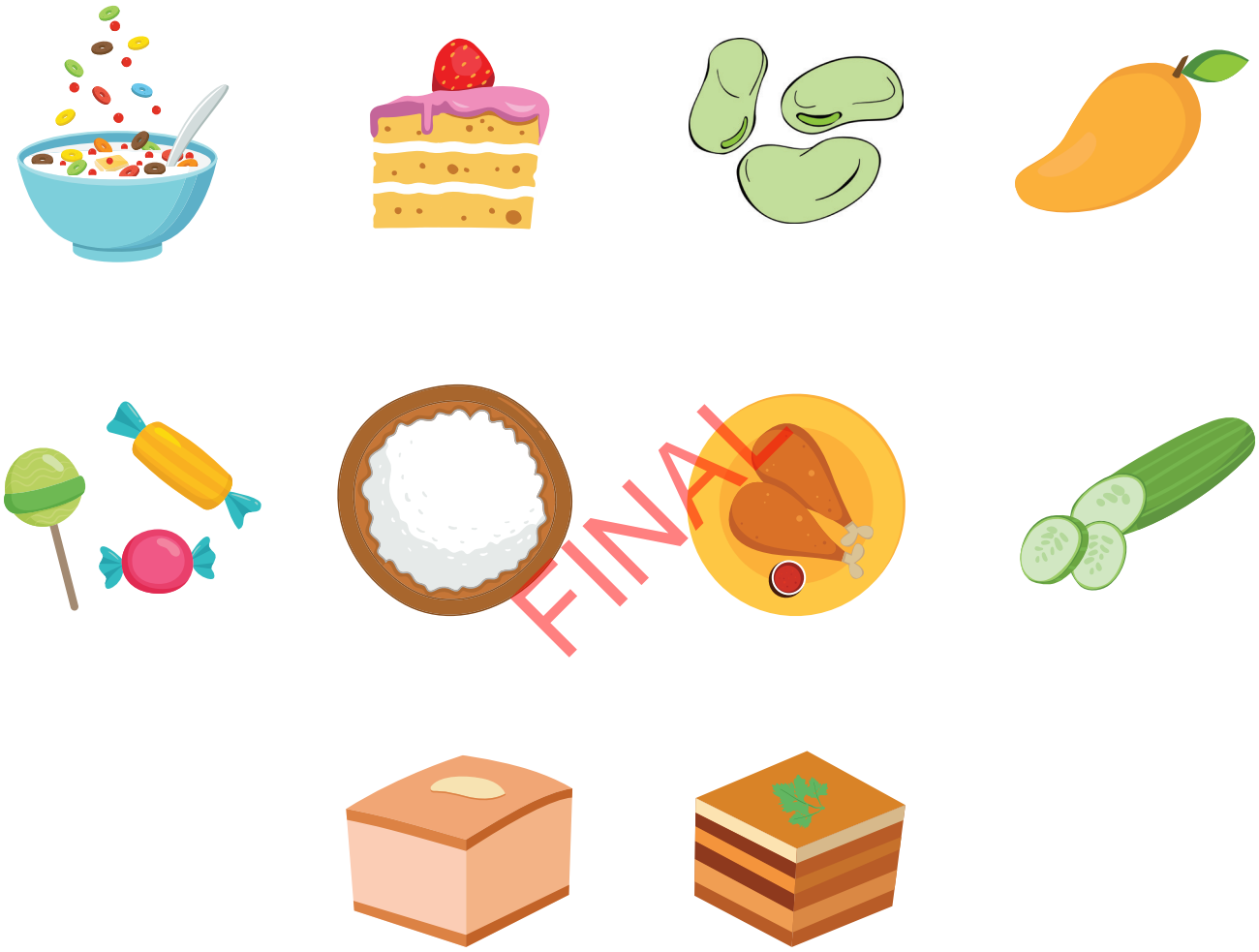

Circle the healthy foods we can eat every day.
Complete the sentence.

_____

_____ foods are healthy foods.

MY HEALTHY MEAL

Draw a healthy meal. Make a list of the food you will need to make the healthy meal.

FINAL

MY GROCERY LIST:

GOING SHOPPING

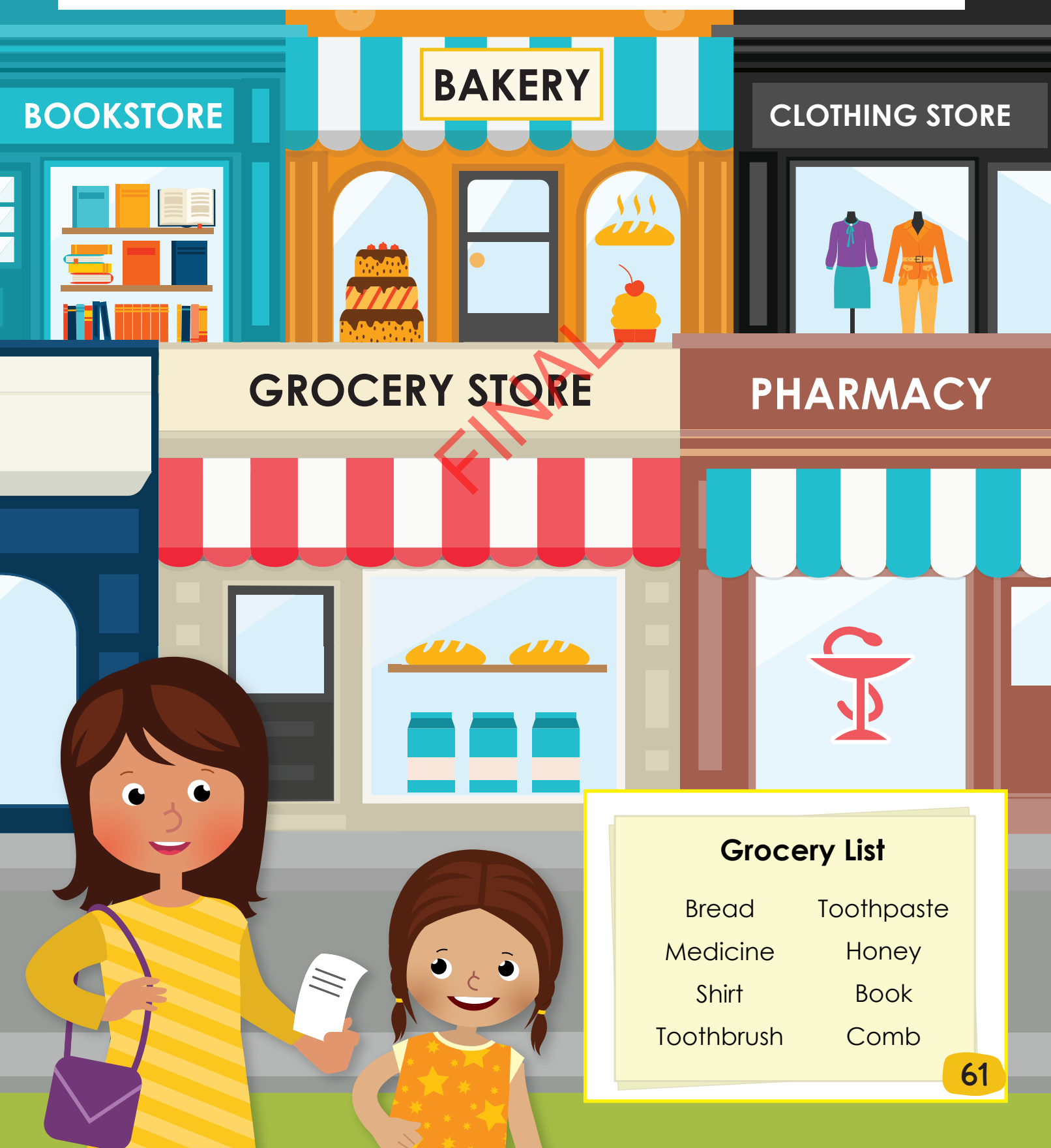

Nadia and her mother are tourists in a new town. Nadia lost one of her bags. They need to replace the items on the list below. They are also hungry. Which stores should they visit?

Read the shopping list. Look at the stores. Match the shopping list item with the store where it is sold.

FINAL

Grocery List

Bread	Toothpaste
Medicine	Honey
Shirt	Book
Toothbrush	Comb

SHOPPING FOR NADIA

Read the story.

Nadia and her mother are tourists in a new town. When they arrived, Nadia realized she lost a bag on the trip. This morning, they are shopping. These are the goods they still need to buy:

Grocery List

Bread	~~Toothpaste~~
Medicine	Honey
Shirt	Book
~~Toothbrush~~	~~Comb~~

First, they go to the bakery to buy bread. It smells good. Nadia's mother pays the baker 5 LE.

FINAL

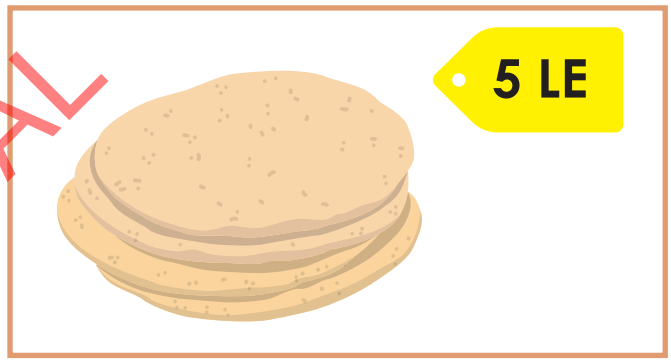

Next, they go to the grocery store to buy honey. Nadia's mother pays the grocer 5 LE.

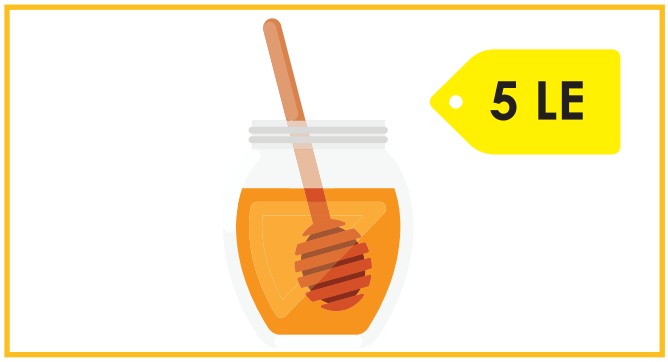

Next, they go to the pharmacy to buy medicine. Nadia's mother pays the pharmacist 9 LE.

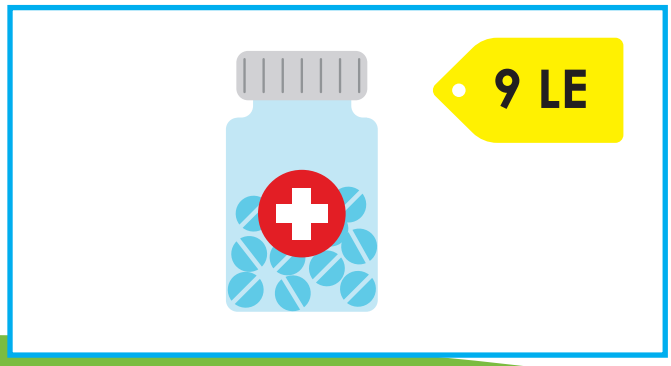

SHOPPING FOR NADIA

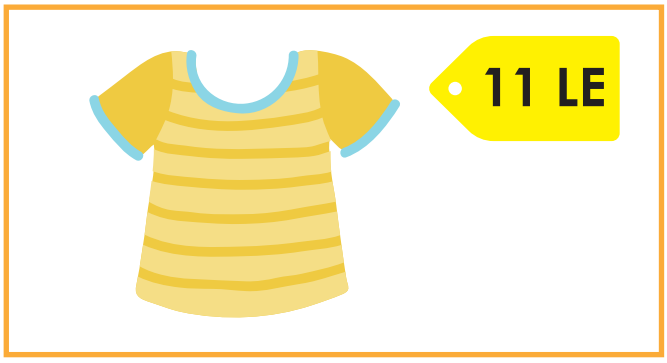

Then, they go to the clothing store to buy a shirt. Nadia's mother pays 11 LE for the shirt.

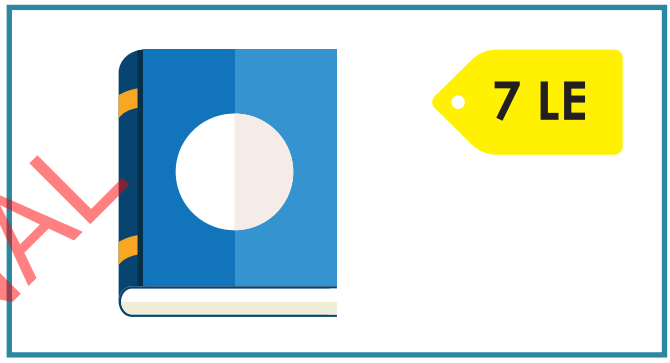

Finally, they go to the bookstore to buy a book. Nadia wants to read on the train ride home. Nadia's mother pays the book seller 7 LE.

FINAL

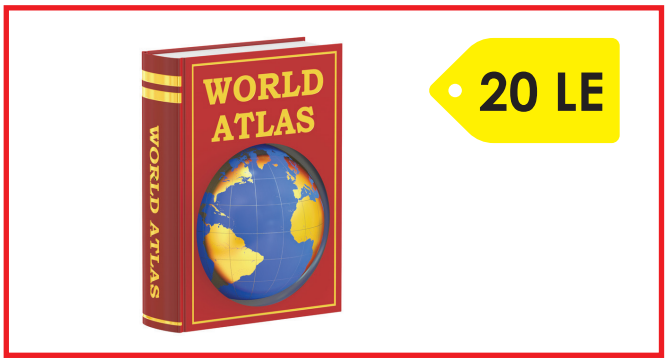

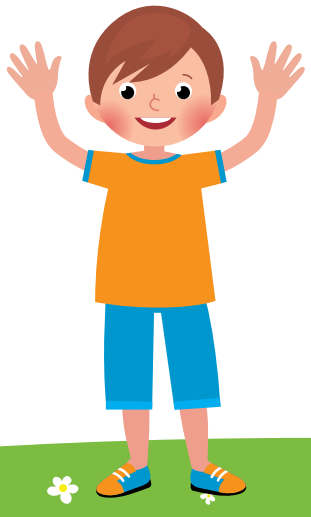

Nadia sees a book of maps she wants at the bookstore. It costs 20 LE. She will save her money so she can buy it next time.

FINAL

STORES NADIA VISITS

Cut out each square. Glue the events in the order they happened on the next page.

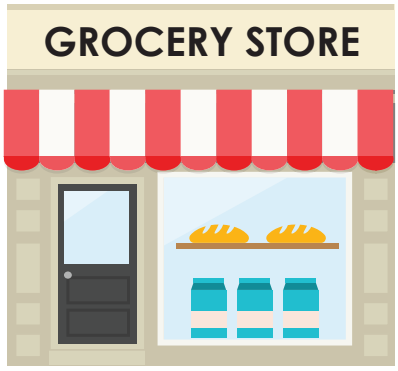

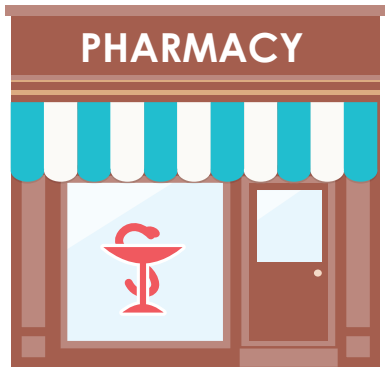

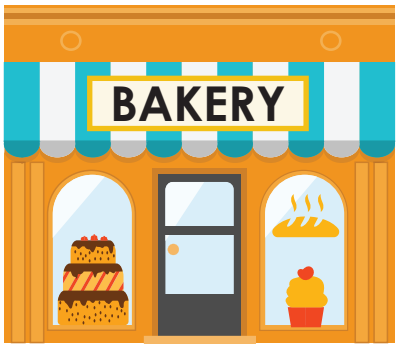

FINAL

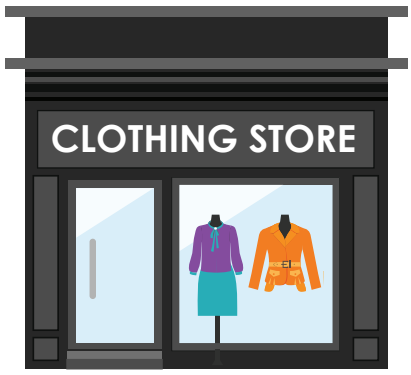

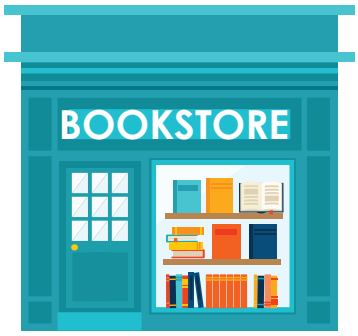

FINAL

WHERE DID NADIA GO NEXT?

Glue the events of the story in the order they happened.
Write the order of the event on the line next to your picture.

First

Fourth

FINAL

LET'S GO SHOPPING WITH NADIA

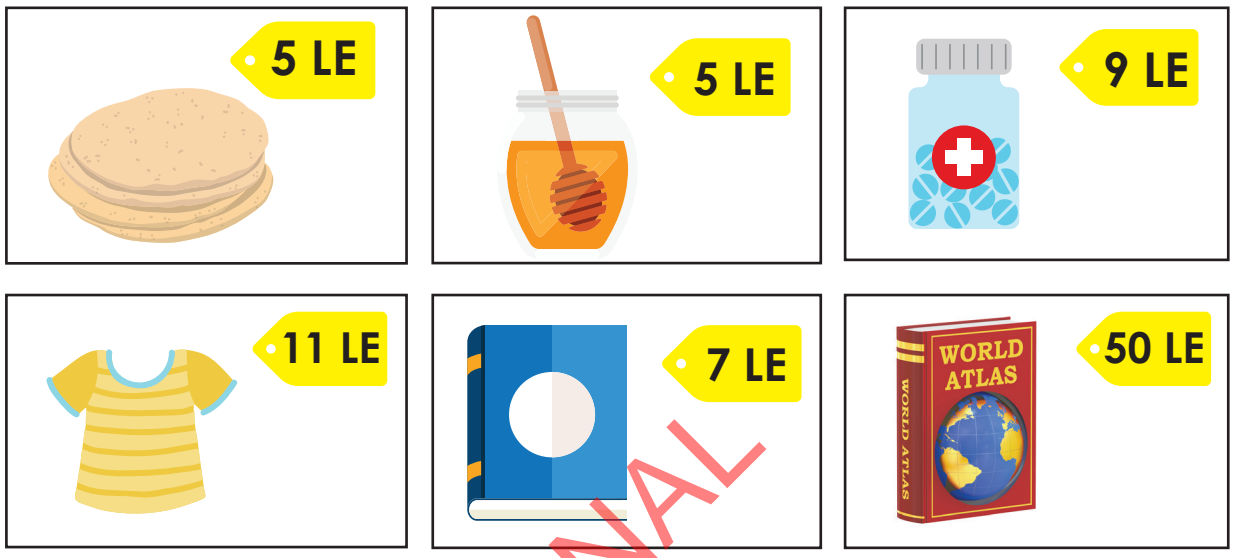

Circle the good that costs the most. Draw a triangle around the good that costs the least. Choose two goods to buy. Complete the sentences.

FINAL

I will buy the _____ .

It costs _____

I will buy the _____ .

It costs _____

_____ + _____ = _____

I need _____ pounds to buy these goods.

PRACTICE SHOPPING

Cut out each personal hygiene tool. Use the goods to role play shopping.

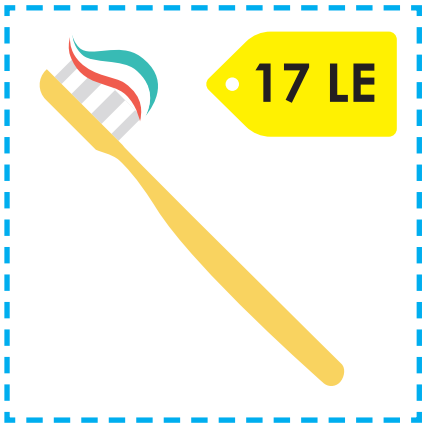

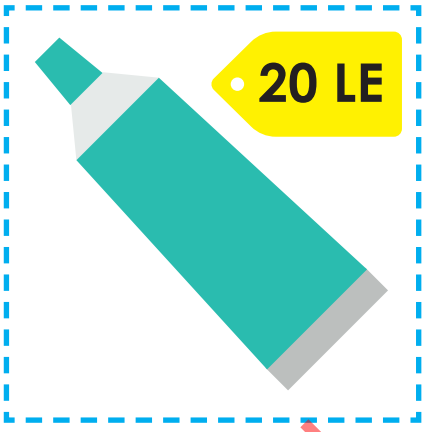

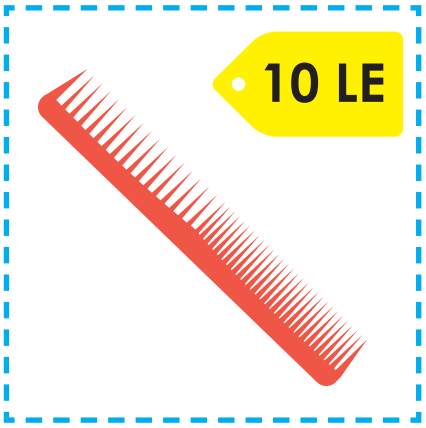

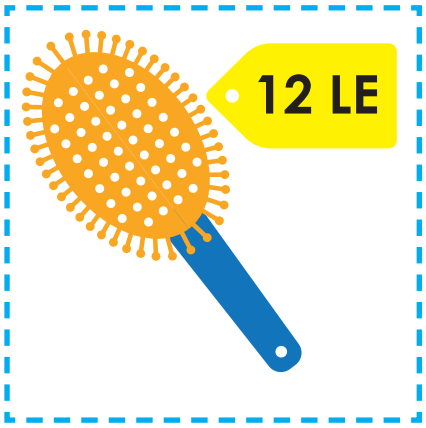

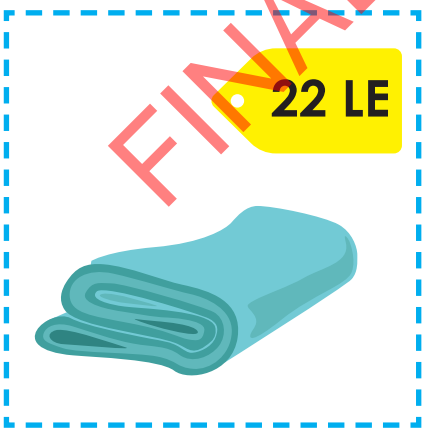

FINAL

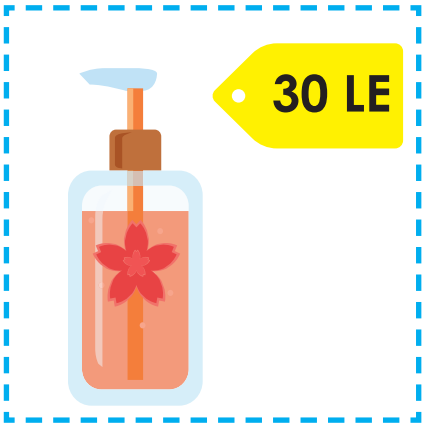

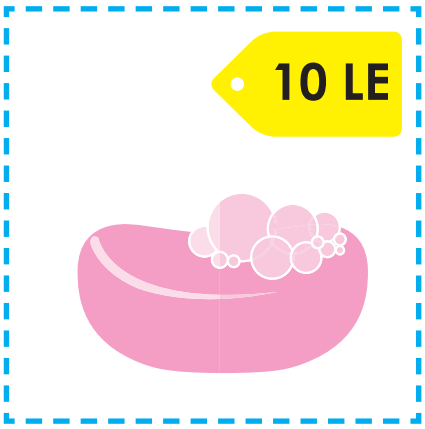

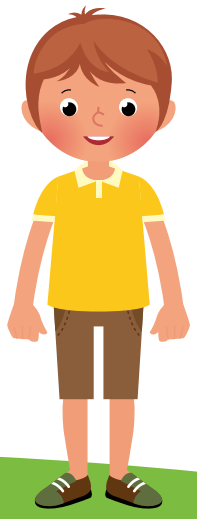

FINAL

WHAT DID I BUY?

Complete the sentences. Draw the notes you used. Draw a picture of you using the item you bought.

At the store, I bought a _____ .

This item cost _____ .

I used [ ] to buy the good.

FINAL

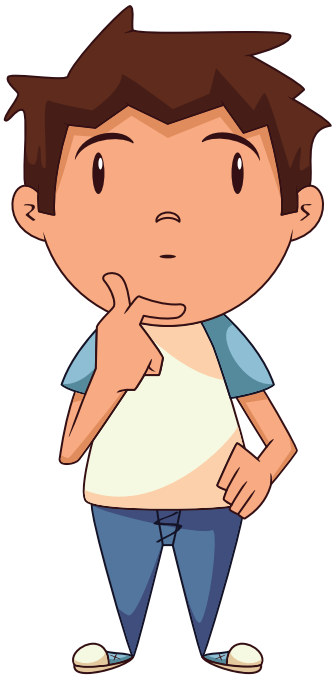

This is a picture of me using my new purchase:

BRAINSTORMING

You will write a play about buying and selling goods.
The first step is to brainstorm with your group.
Setting: Where will your play take place?
Characters: Who will be in your play?
Events: What will happen in your play?

CHARACTERS
Who?

SETTING
Where?

FINAL

EVENTS
What happens?

WRITING OUR SCRIPT

Complete the sentences below to create your script.
Then assign one character to each group member.

The _____ is working in the _____ .
(type of store worker) (type of store)

Customer 1 arrives at the store.

Store worker 1: Hello, can I help you?

_____

Customer 1: I am looking for _____ .
(good from the store)

FINAL

Store worker 1: Of course. Let me show you where it is.

_____

Customer 1: How much does _____ cost?

_____

Store worker 1: It costs _____ .
(cost of good)

_____

Customer 1: Here is _____ .
(amount of money)

Customer 1 hands store worker 1 money for the item.

_____

_ _ _ _ _ _ _ _ _ _

Store worker 1: Thank you. Here is your _____.
(good from the store)

Store worker 1 hands the item to customer 1.

Customer 1: Thank you.

Store worker 1: Nice doing business with you.

Customer 1: You too. Have a nice day.

Customer 1 leaves the store.

Store worker 2 stands behind the cash register.

Customer 2 arrives at the store.

Store worker 2: Hello, can I help you?

FINAL

_____

_ _ _ _ _ _ _ _ _ _ _ _

Customer 2: Do you have any _____?
(good from the store)

Store worker 2: I think so. Let me show you where.

_____

_ _ _ _ _ _ _

Customer 2: Here it is, thank you. How much does _____

_____

_ _ _ _ _ _ _ _ _ _ _ _

_____ cost?

_____

_ _ _ _ _ _ _ _ _ _ _

Store worker 2: It costs _____.
(cost of good)

Customer 2: Here is _____.
(amount of money)

Customer 2 hands store worker 2 money for the item.

Store worker 2: Thank you. Here is your _____.
(item from the store)

Store worker 2 hands the item to customer 2.

Store worker 2: Thank you for your business.

Customer 2: Have a nice day.

Customer 2 leaves the store.

FINAL

Customer 1 = _____

Customer 2 = _____

Store worker 1 = _____

Store worker 2 = _____

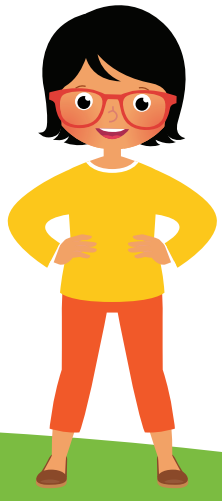

COSTUMES AND PROPS

Decide what costumes and props should be used in your play.

COSTUMES

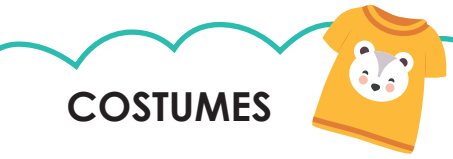

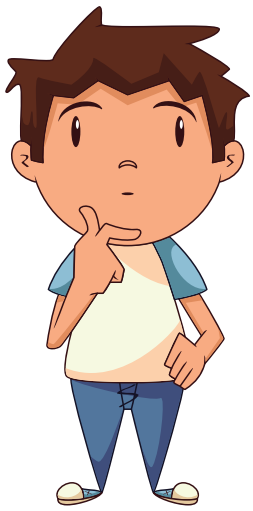

PROPS

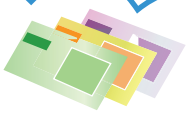

FINAL

I will try to bring in:

COMMUNICATION

CHAPTER 1

STORYTELLING

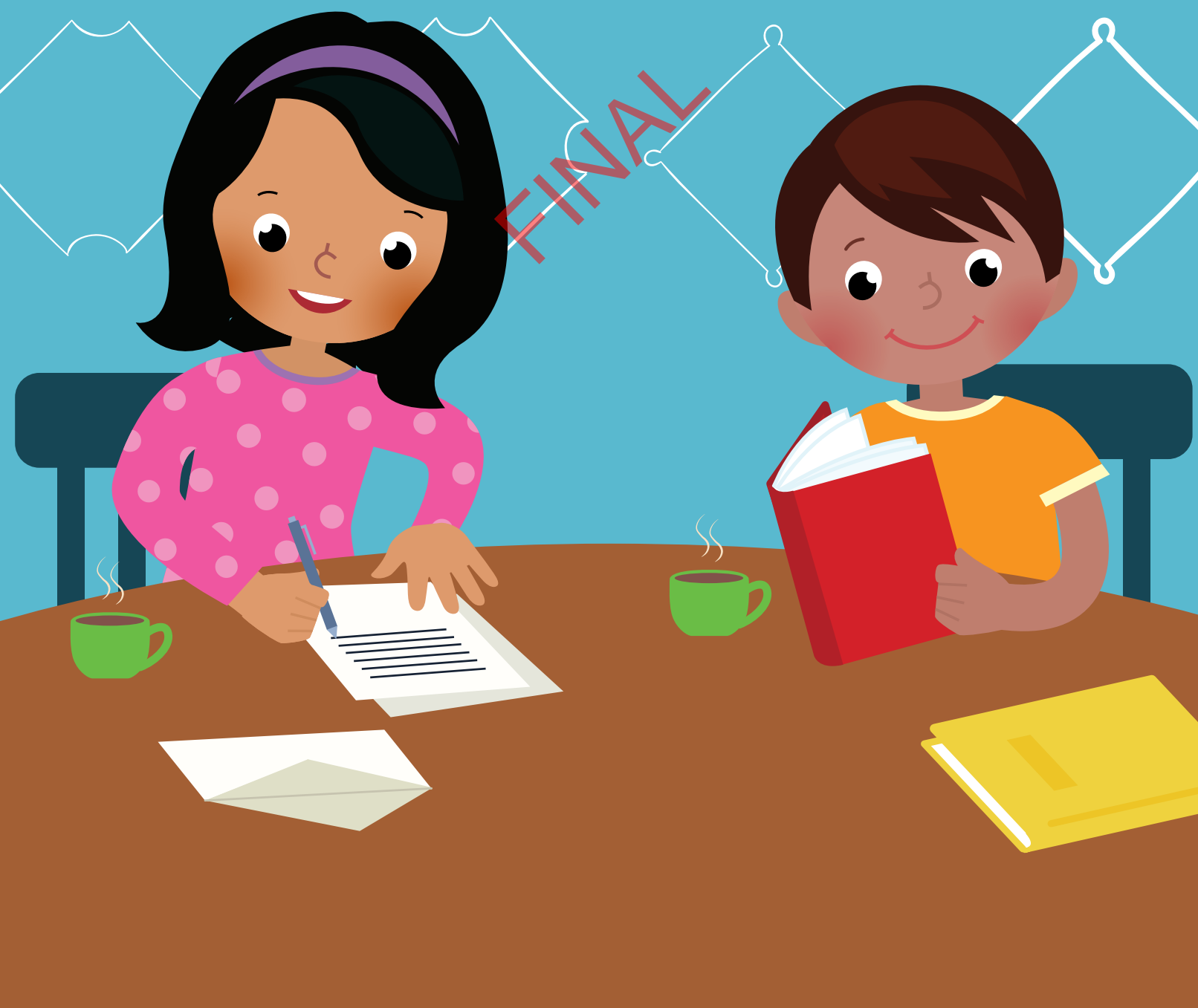

FINAL

FINAL

FIVE SENSES SCAVENGER HUNT

Search for objects in the classroom that you can see, smell, taste, touch, and hear. Draw and label what you find.

SIGHT	
SMELL	
TASTE	
TOUCH	
HEAR	

FINAL

DESCRIBING MATERIALS

Look at the two objects on a line. Choose the correct word that describes each object. Write the correct word on the line under the picture.

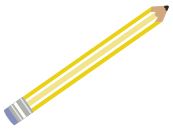

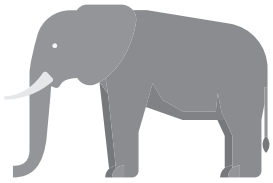

Sight

small

large

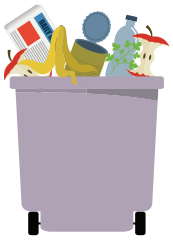

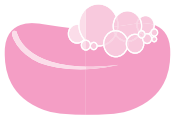

Smell

fresh

stinky

FINAL

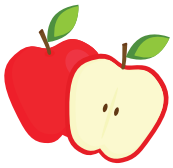

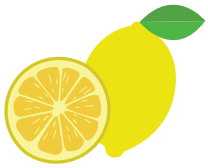

Taste

sweet

sour

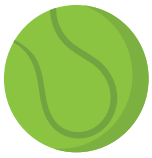

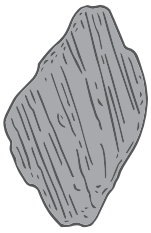

Touch

smooth

bumpy

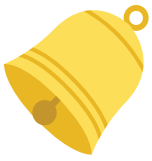

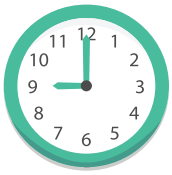

Hearing

ticking

ringing

FINAL

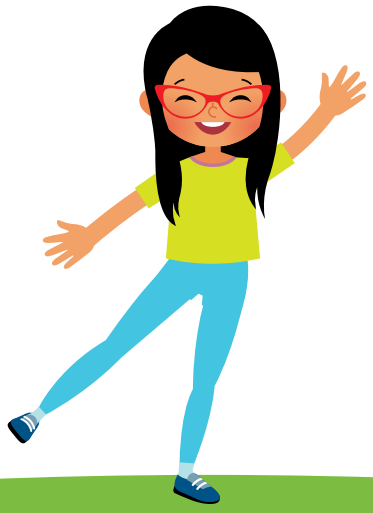

SARA BAKES A CAKE

Read the story. Cut out the pictures. Glue the pictures in the order they happened in the story.

Sara is hungry. She decides to bake a cake with her friends. First, Sara gets the ingredients. Next, Sara mixes the ingredients. Then, Sara puts the ingredients in the pan. Sara puts the pan in the oven. The cake smells delicious as it bakes. Sara hears the timer ding. The cake is done. Sara eats the cake with her friends. Yum!

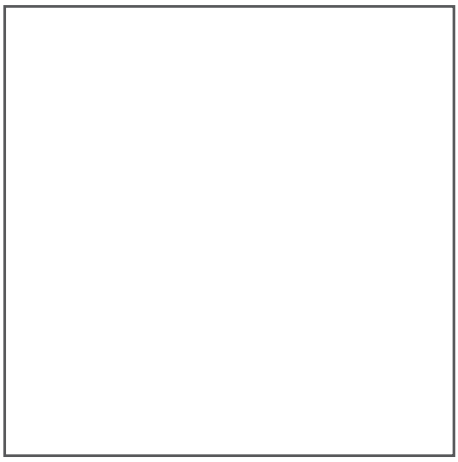

1

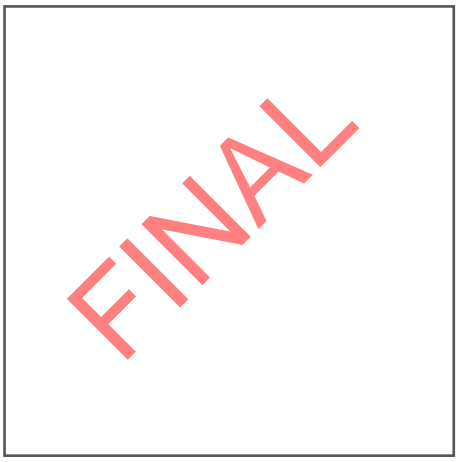

2

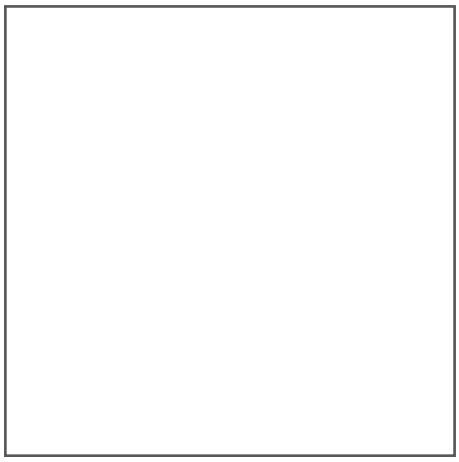

3

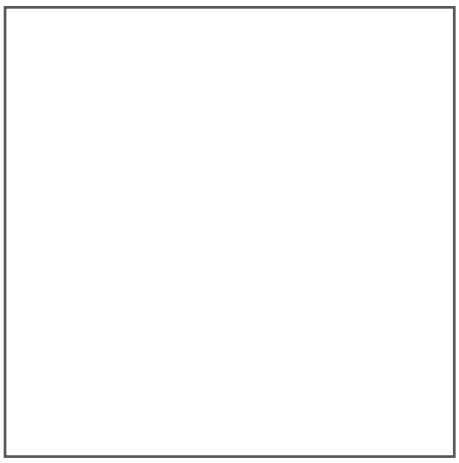

4

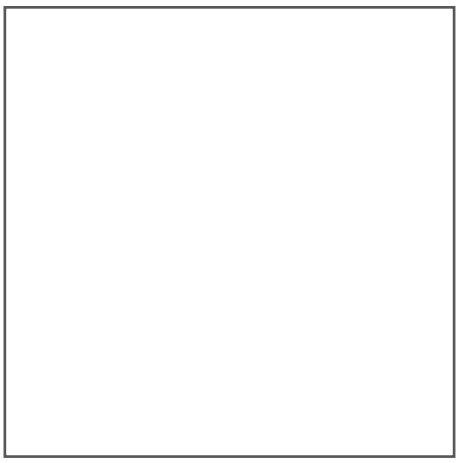

5

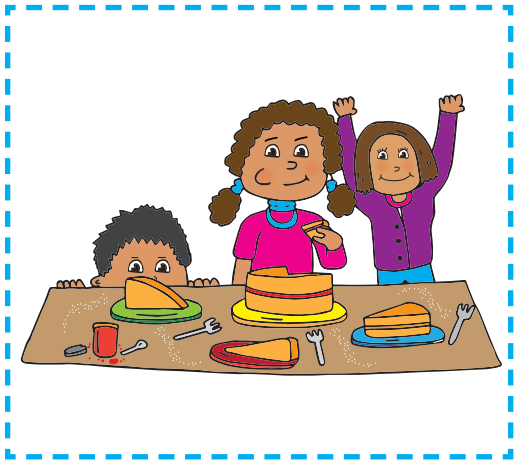

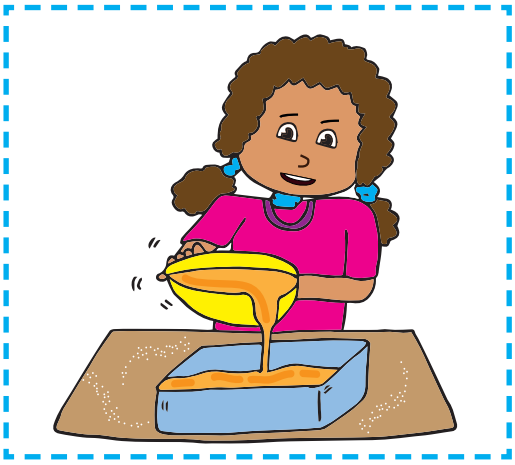

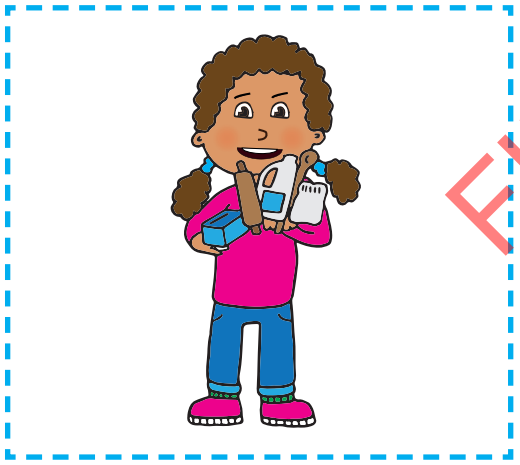

FINAL

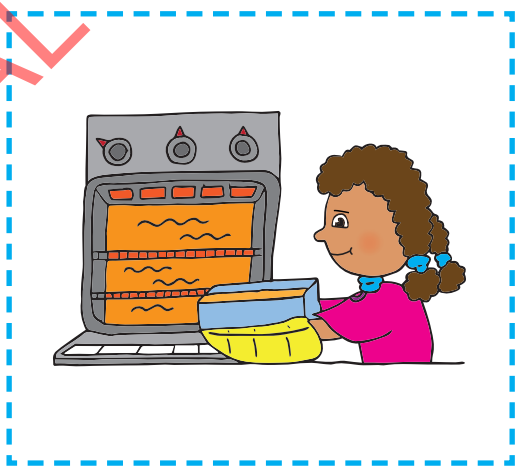

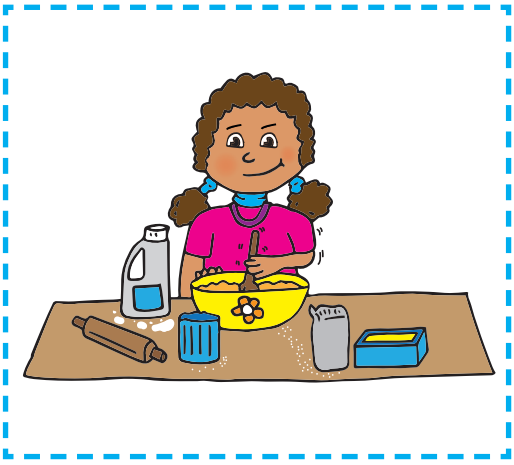

FINAL

A MIXED-UP STORY

Read the story. Put the sentences in the correct order.

Wael threw a ball for his dog.

The dog picked up the orange.

The dog dropped the orange and chased the ball.

Wael bought an orange at the store.

Wael dropped the orange in the street.

FINAL

CAN PICTURES TELL A STORY?

Look at the pictures. What story do the pictures tell?

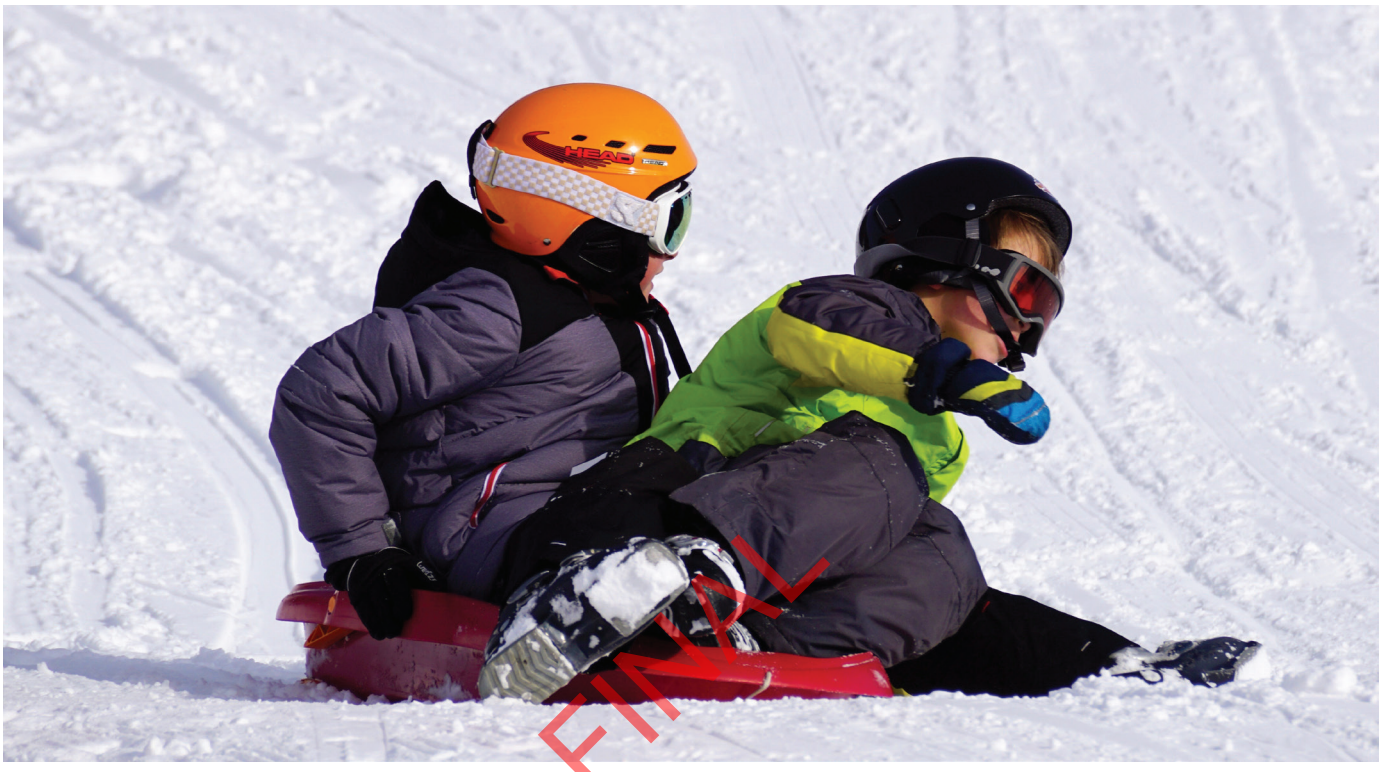

FINAL

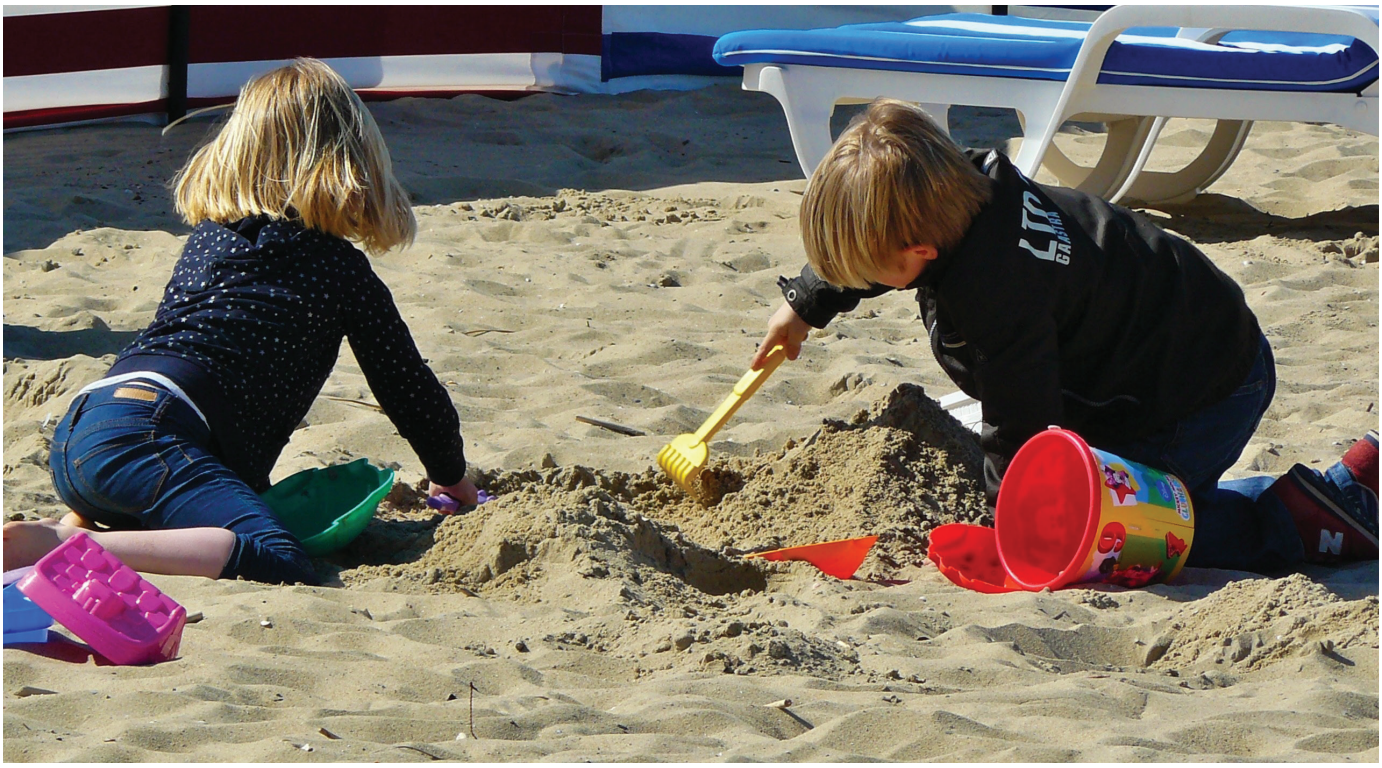

MY FAVORITE PLACE

Draw a picture of your favorite place.

FINAL

MY MAIN CHARACTER

Draw a picture of your main character.
Add important details.

FINAL

MY STORY-BEGINNING

Draw your story. Draw the beginning of the story in the circle.
Draw the middle of the story in the two rectangles.
Draw the end of the story in the square.

FINAL

MY STORY-MIDDLE

FINAL

MY STORY-END

FINAL

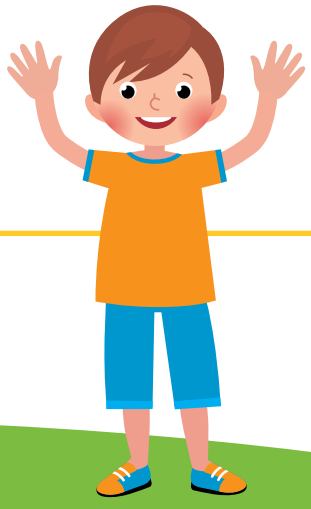

FINAL

THINKING ABOUT MY TRIP–SENSES

Complete each sentence to describe your trip. You will not use all of the senses in your final story.

SIGHT: What did you see on your trip?

I saw _____ .

SOUND: What did you hear on your trip?

I heard _____ .

SMELL: What did you smell on your trip?

I smelled _____ .

TASTE: What did you eat while on your trip?

I ate _____ .

TOUCH: What did you touch while on your trip?

I touched _____ .

FINAL

FINAL

STORY TIME

Read the passages below. Use the key to highlight words describing sight, sound, smell, taste, and touch in the correct color.

FIVE SENSES COLOR KEY

BLUE
Sight (Eye)

GREEN
Smell (Nose)

ORANGE
Touch (Finger)

YELLOW
Sound (Ear)

RED
Taste (Mouth)

FINAL

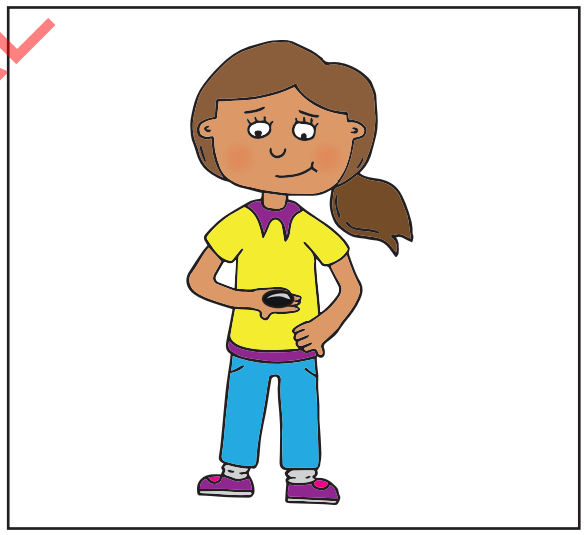

A girl was on her way to school when she saw a shiny black rock. She reached down to pick it up. The rock was hard and smooth.

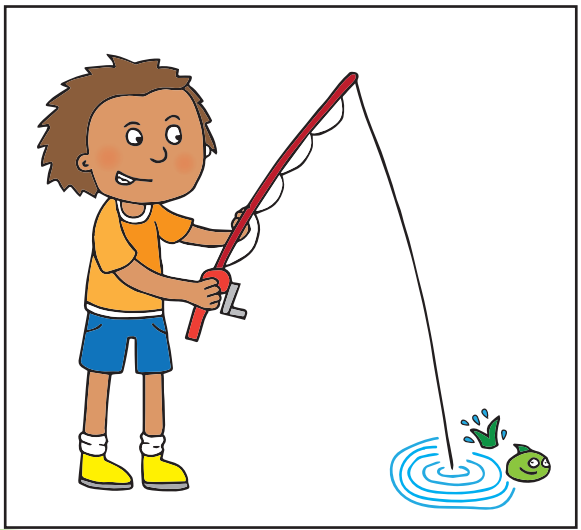

A boy went fishing. He smelled the salty air. The boy almost caught a fish. He heard the fish splash in the water before it got away.

FINAL

DESCRIBING MY TRIP

Describe the setting, characters, and events.

WHERE did you go on your trip?

SETTING _____

I went to _____ on my trip.

WHO went on the trip with you?

CHARACTERS _____

I went on my trip with _____ .

FINAL

WHAT did you do on your trip?

EVENTS _____

I _____ .

EVENTS _____

I _____ .

FINAL

PUTTING IT ALL TOGETHER

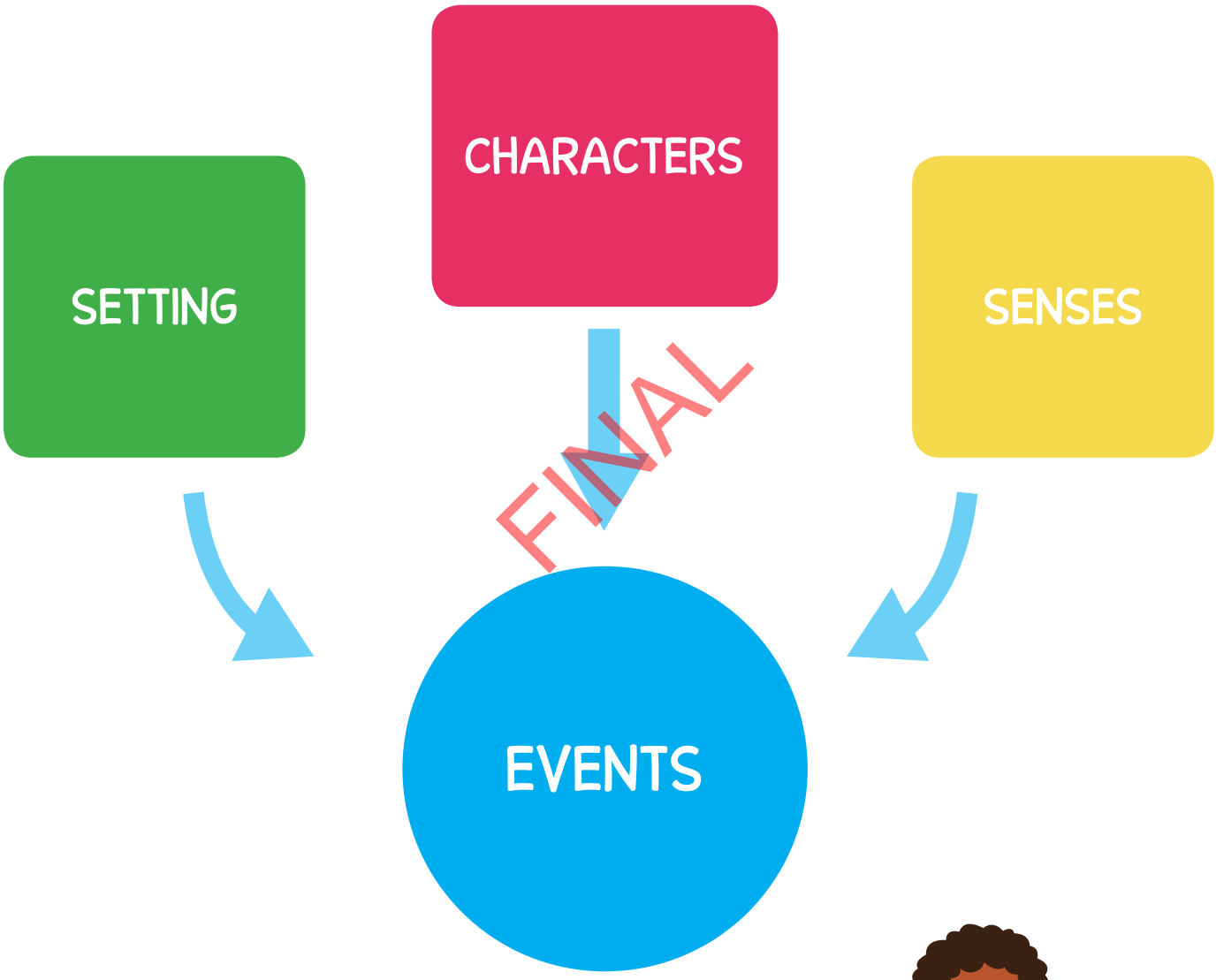

A story has all of these parts. Your teacher will help you put them all together.

FINAL

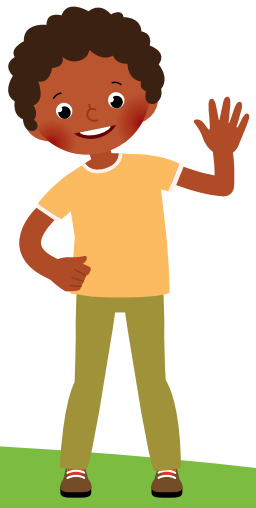

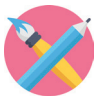

BEGINNING → MIDDLE → END

SENTENCE ORDER

First, put the sentences in order. Second, give your story a title. Third, write a sentence to end your story.

TITLE:

BEGINNING

MIDDLE

END

FINAL

ILLUSTRATION

Draw a final illustration for your story.

FINAL

FINAL

NARRATIVE EVALUATION

Review four personal narratives. Cut each out and hand to the authors.

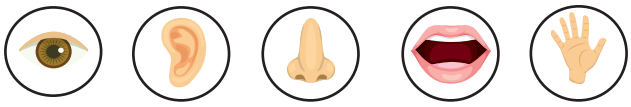

The author read clearly and with correct volume.

☆☆☆☆☆

The author described these senses:

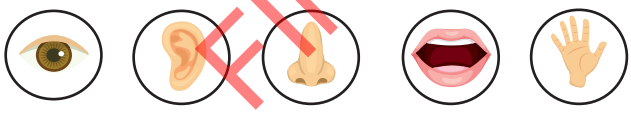

The author read clearly and with correct volume.

☆☆☆☆☆

The author described these senses:

FINAL

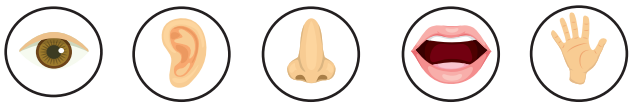

The author read clearly and with correct volume.

☆☆☆☆☆

The author described these senses:

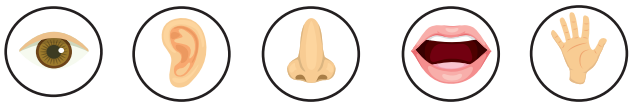

The author read clearly and with correct volume.

☆☆☆☆☆

The author described these senses:

FINAL

COMMUNICATING WITH NUMBERS

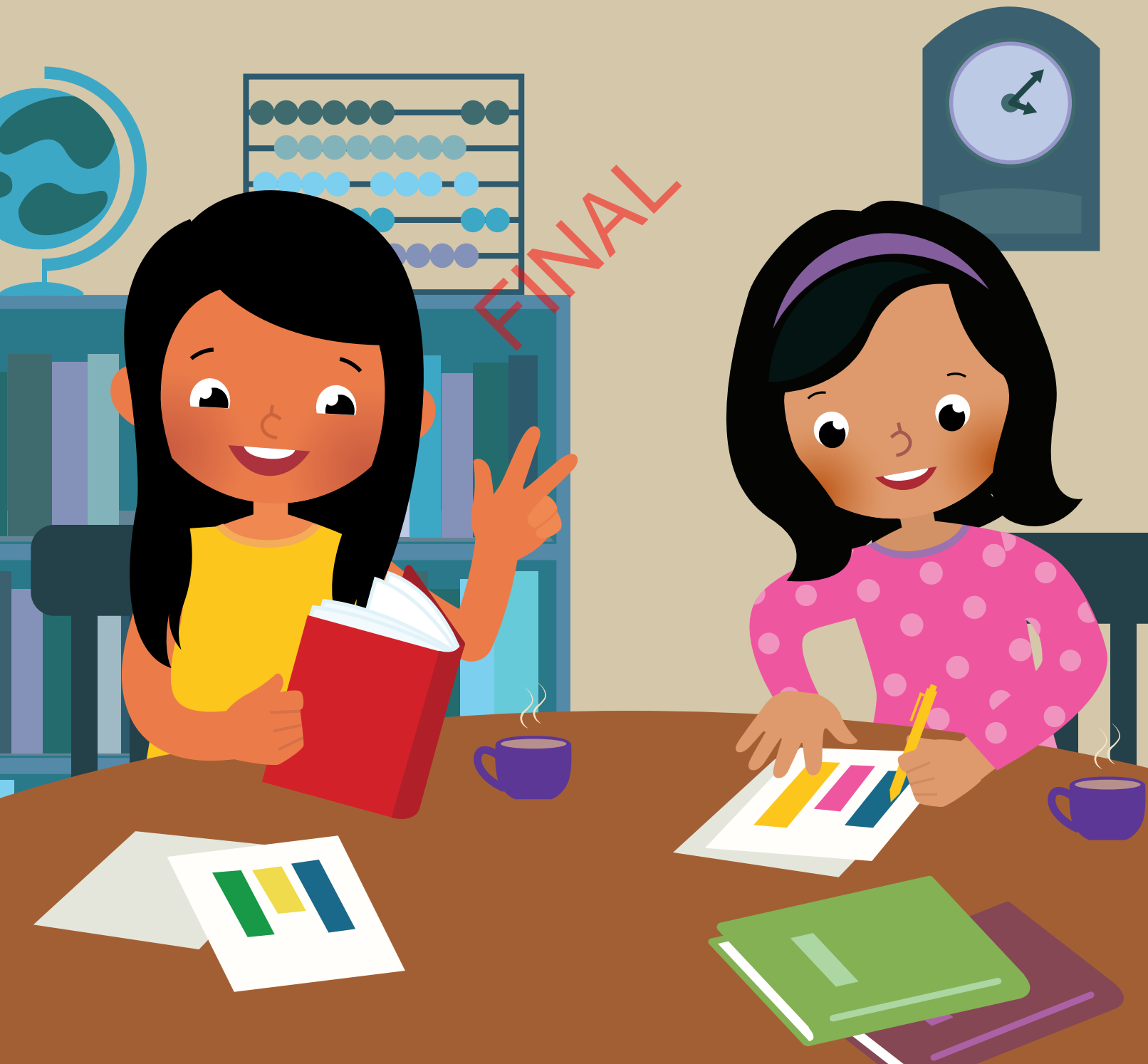

FINAL

FINAL

NUMBERS IN OUR WORLD

Find the numbers in the images on the page. Discuss what information the numbers communicate.

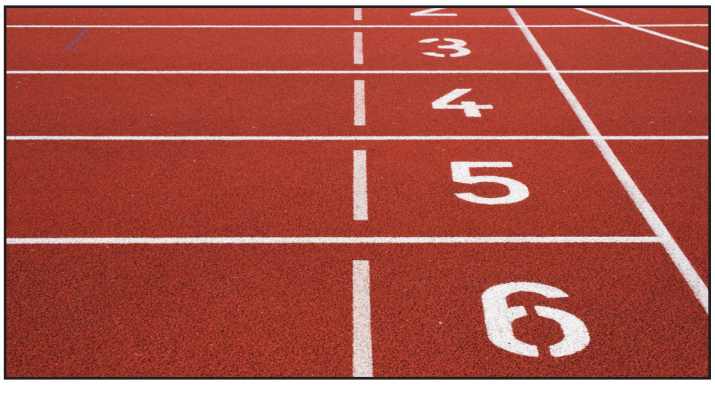

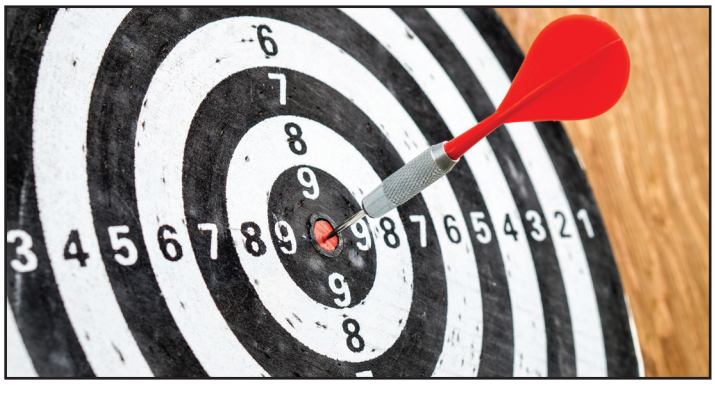

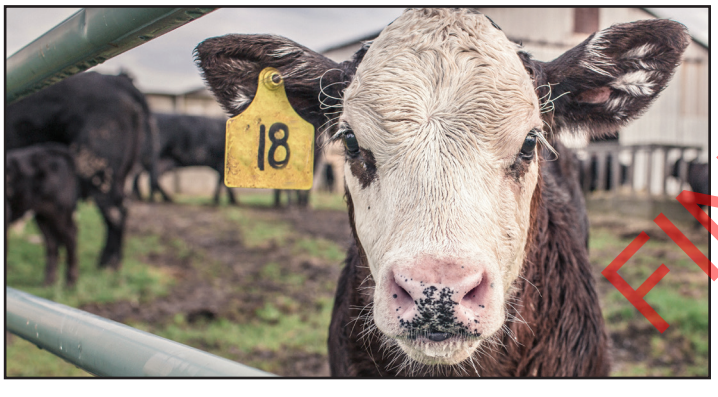

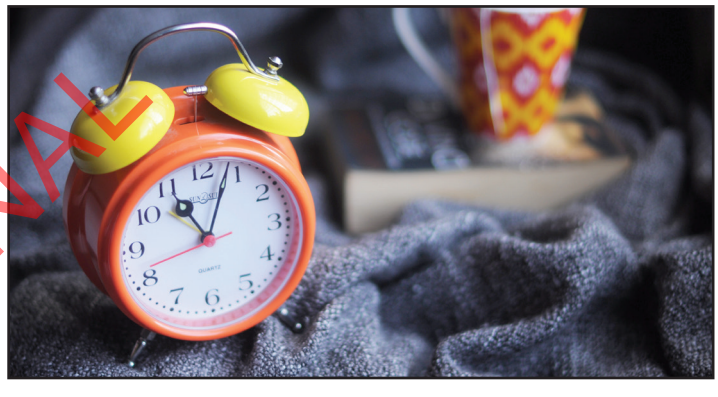

FINAL

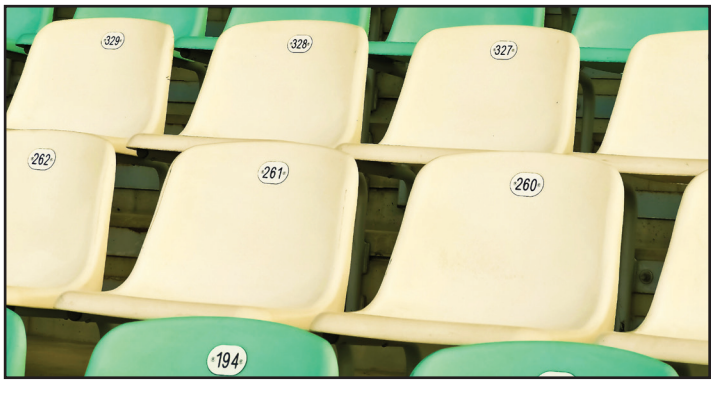

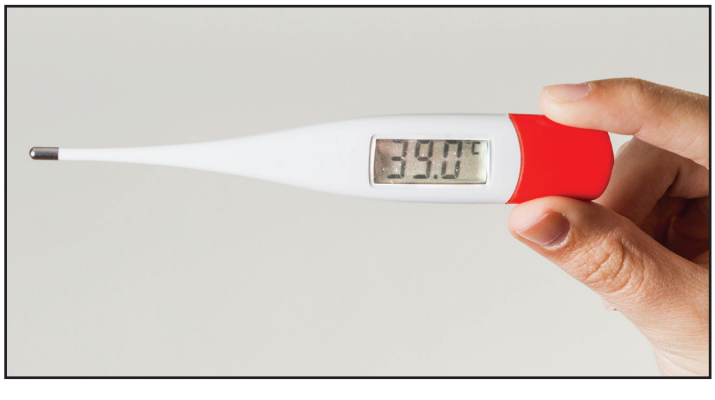

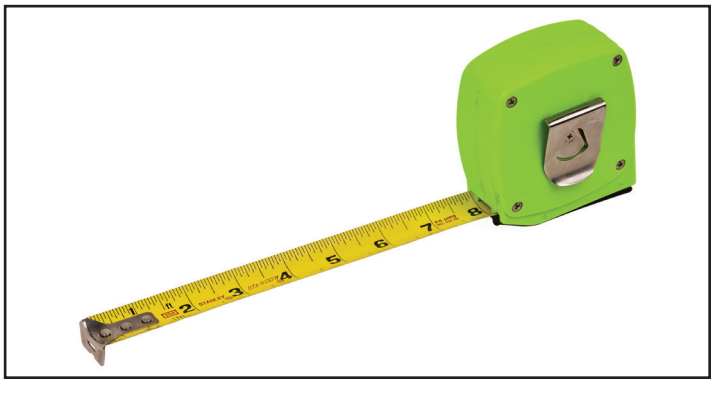

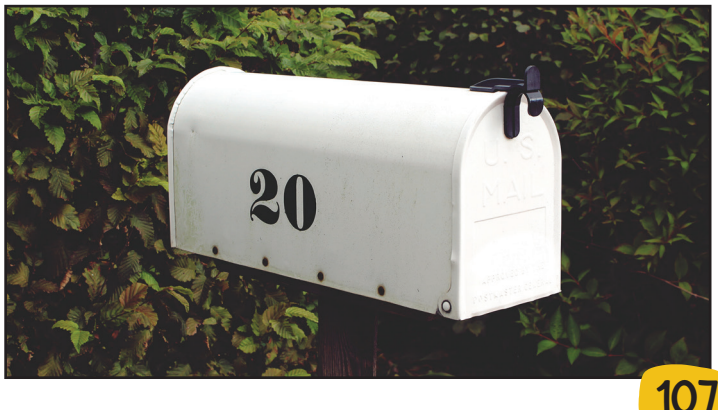

MENU NUMBERS

Circle the numbers that communicate price in green. Circle the numbers that communicate time in yellow. Circle the remaining numbers in blue. What information do they communicate?

SOUPS

(1 bowl – 345 ml)

Lentil Soup – 4 LE

Molokhia – 4 LE

SALADS

Green Salad – 5 LE

Yogurt Salad – 7 LE

APPETIZERS

Mixed Olives – 2 LE

Falafel – 4 LE

DIPS

Homus – 3 LE

Tahini Sauce – 3 LE

DRINKS

Bottled Water – 1 LE

Mowz bil-Laban (banana with milk) – 3 LE

The Grill

4000 Qasr Al Nile, Cairo Governorate, Egypt

Hours

11:00 – 8:00 daily

02-5555-1111

FINAL

USEFUL NUMBERS

Think about a time when numbers gave you information.
Draw a picture. Complete the sentence .

FINAL

I use numbers to _____ .

MISSING NUMBERS

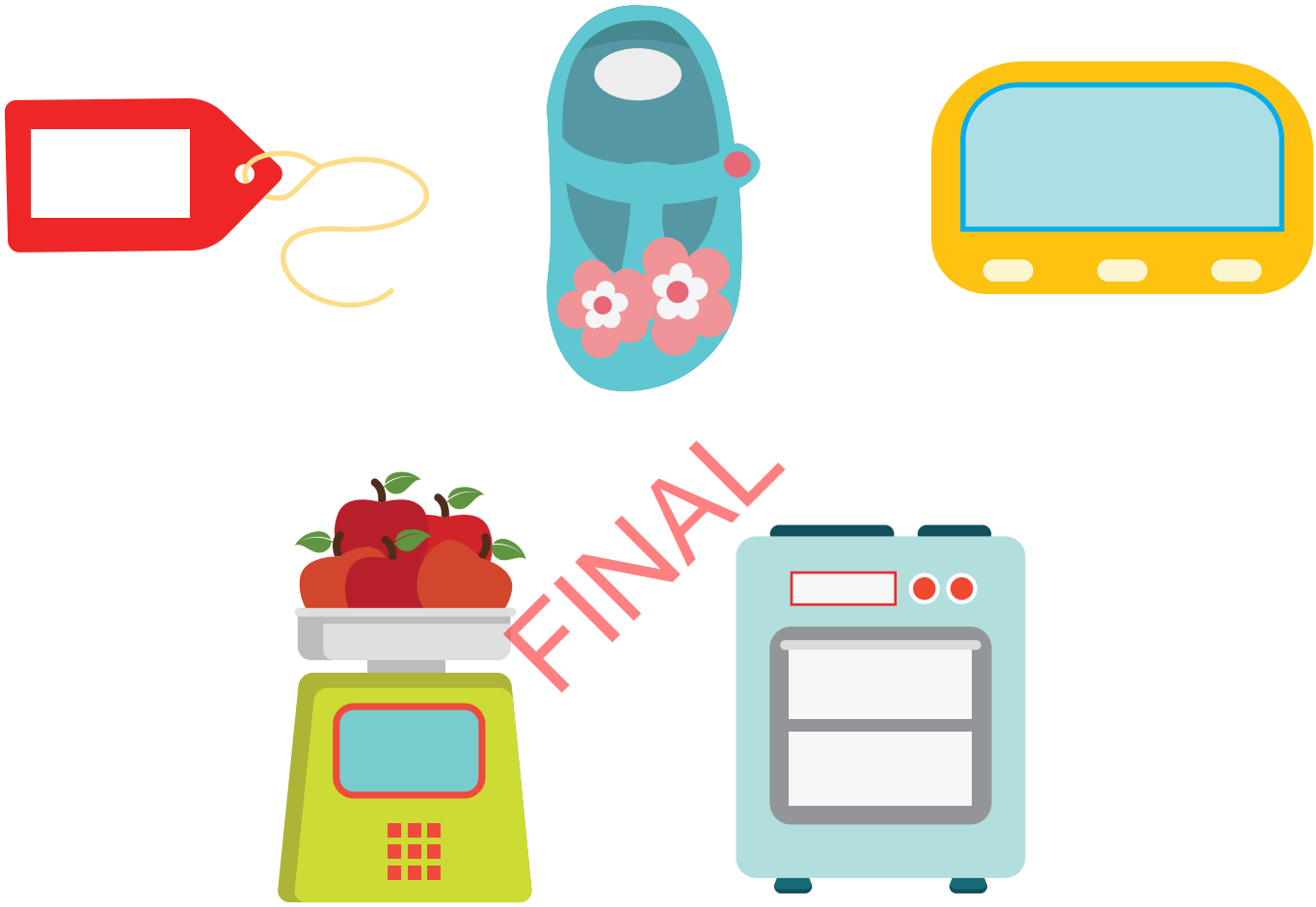

The numbers are missing. Can you help? Use the number bank to put the numbers back where they belong.

NUMBER BANK

90°C	3:00	**30**	2 KG	10 LE

NUMBER SCAVENGER HUNT

Find numbers around the school. Draw and label a picture of two places you see numbers. What information do the numbers tell you?

NUMBERS	INFORMATION

FINAL

FINAL

I WONDER

Think of a question that has two choices for answers. Write your question and two choices on the lines. Cut out your question on the dotted lines.

MY QUESTION

FINAL

Choice 1

Choice 2

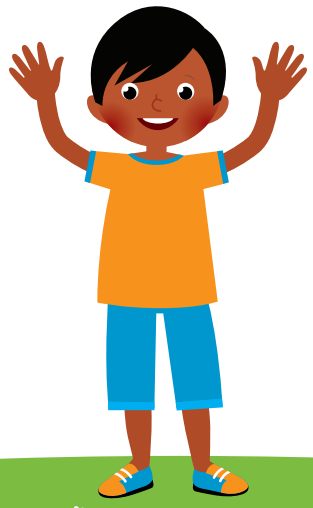

FINAL

FAVORITE FRUIT

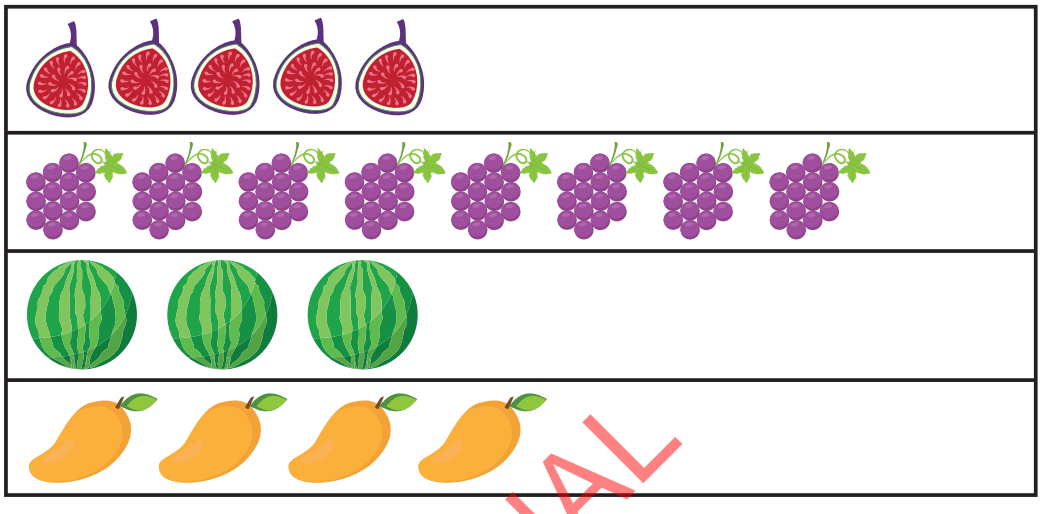

Use the survey information to answer the questions.

The class is going to have fruit for a snack.
The teacher asks the class to choose a favorite fruit.

FINAL

How many students like figs the best? _____

How many students like grapes the best? _____

How many students like melons the best? _____

How many students like mangoes the best? _____

Which fruit is the favorite of most students?

_____

_____

The teacher will buy two kinds of fruit. What should the teacher buy?

_____

_____

COMPARING WITH GRAPHS

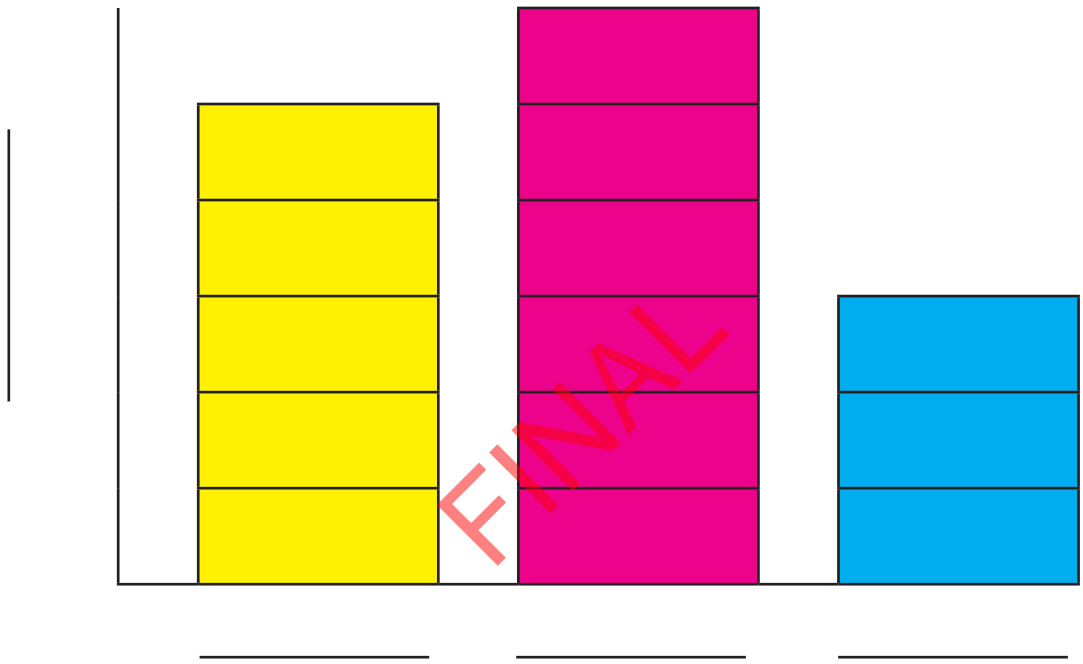

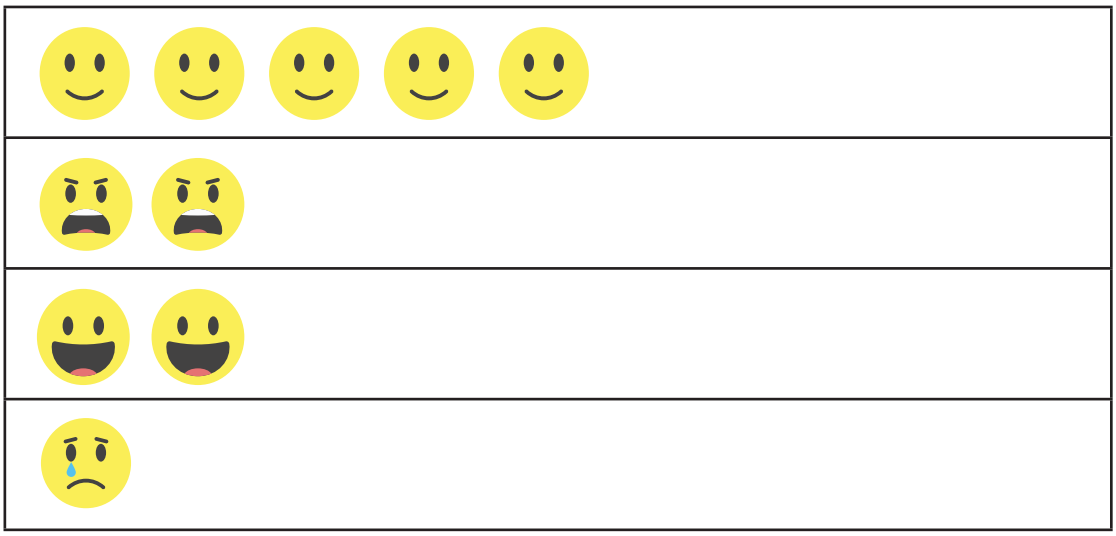

There are two types of graphs. What do you know from reading the graphs?

FINAL

OUR BAR GRAPH

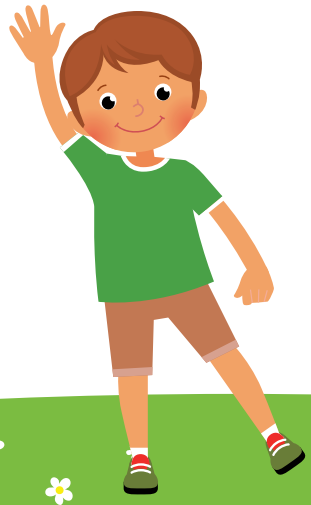

Write your survey question, then answer it as a group. Make a bar graph. Write two things you know from your group's answers. Use comparing words like: more than, less than, equal to, or same as.

Our survey question is: _____

_____ ?

FINAL

_____ say _____ .

(number) (choice 1)

_____ say _____ .

(number) (choice 2)

OUR BAR GRAPH

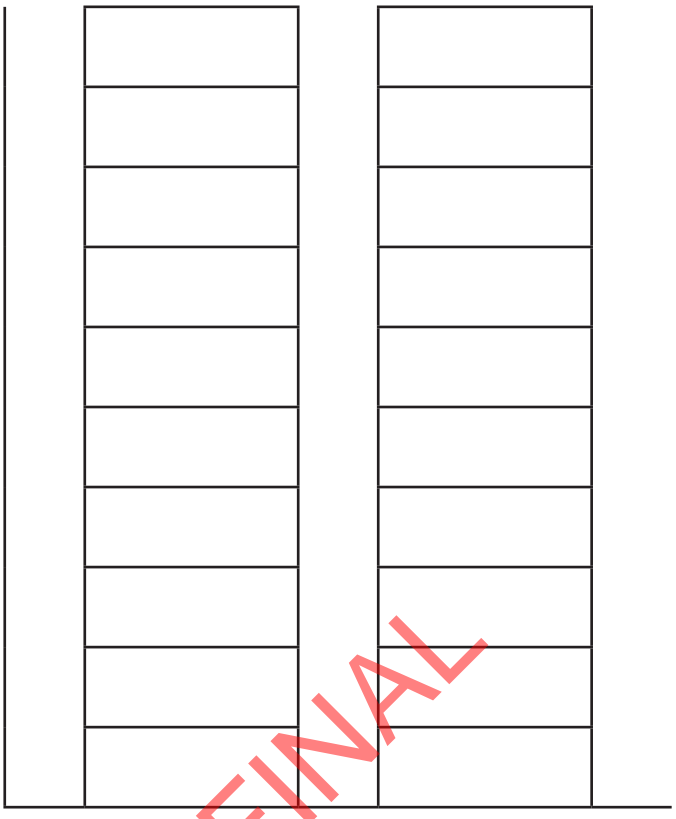

FINAL

What answers do you have for your question?

1.

2.

ONE MINUTE

How long is one minute? Complete the chart.
Predict and test ways to count one minute.

Action	Predict	Test
Do jumping jacks		
Count silently		
Hop on one foot		

FINAL

Which was the best way to time a minute?

Why do you think it is the best way?

PLANNING A PARTY

Read the letter. How can you help Loai?

Dear Friends,

I want to plan a party for my family.

Can you help me?

This is what I know:

The party will be in the afternoon.
We want to play 2 games.
We will have food for everyone.

We need a schedule for our party.
These are my questions:

How long should the party be?
What games can we play?
When should we eat?
When should we play games?

Thank you for your help.
The party will be fun.

Loai

FINAL

PARTY SCHEDULE

Make a schedule for Loai's party.

1. How many hours will the party be?

2. What games should Loai play at the party?

FINAL

	What will we do?	
First		
Second		
Third		

NUMBER BANK

Hours | Eat | Play game

TECHNOLOGY WITH NUMBERS

Look at the images. Which pictures show technology?

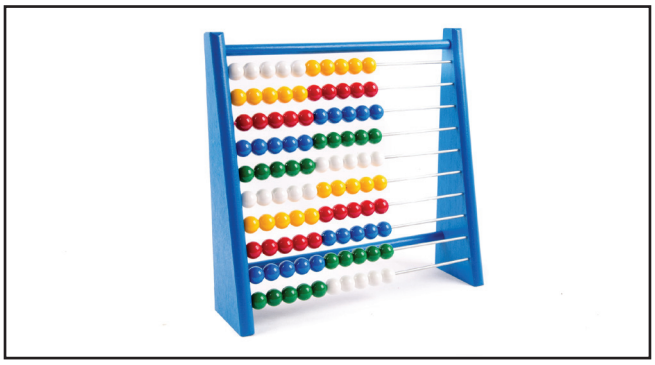

Egyptians used the abacus about 4000 years ago. The abacus is also called a counting frame.

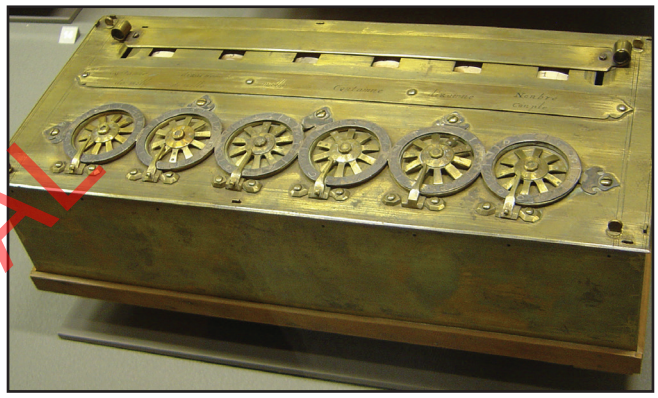

Pascal's Calculator was invented over 300 years ago. It adds and subtracts two numbers. It uses repeated addition and subtraction.

By David.Monniaux- Wikimedia Commons

FINAL

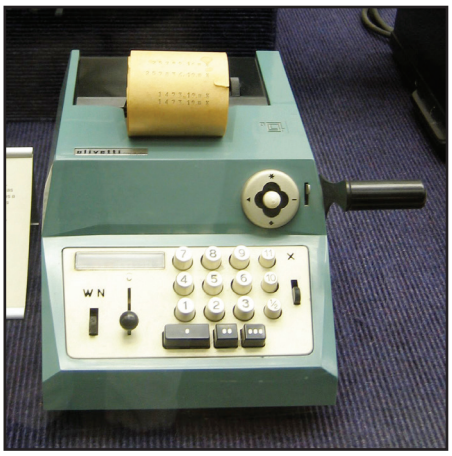

This is an adding machine.
How does it work?

By graphiclunarkid- Flickr

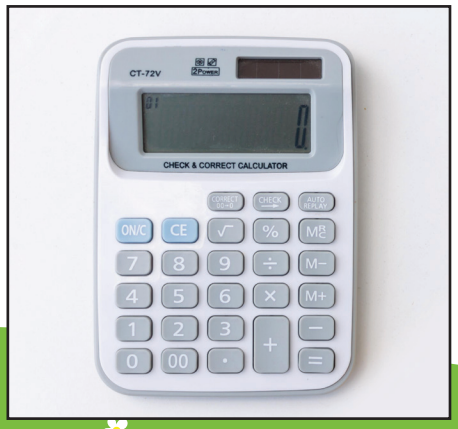

How is this calculator different from the other examples?

ABACUS

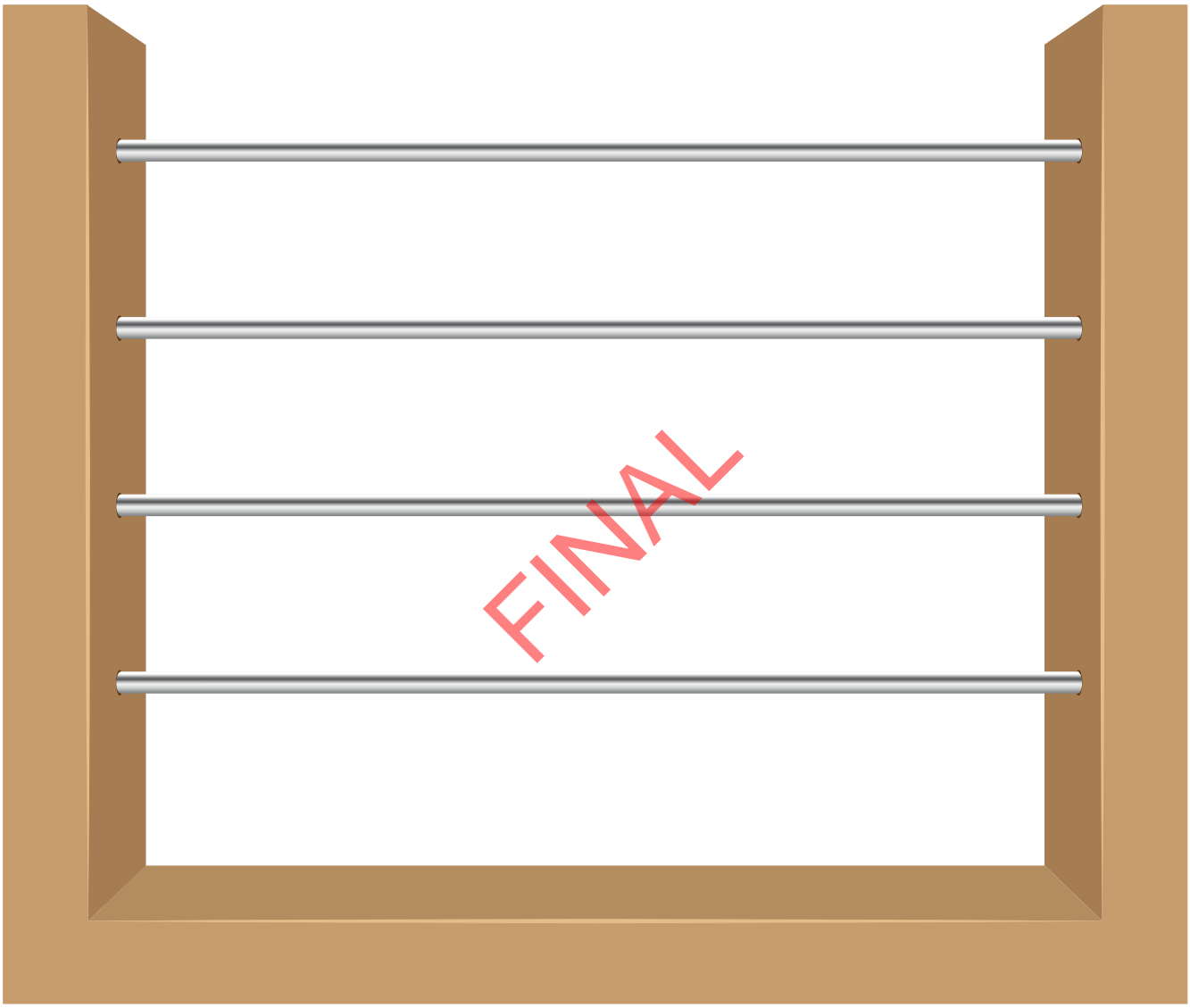

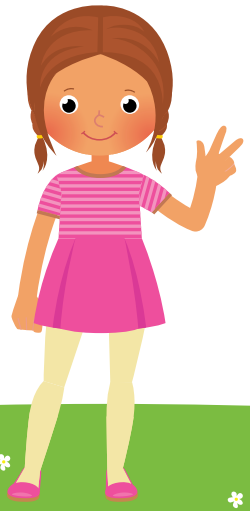

Line up small objects to create your own abacus.

MATH STORIES

Complete the missing information. Circle the correct operation for each story. Then create a math story of your own.

1. 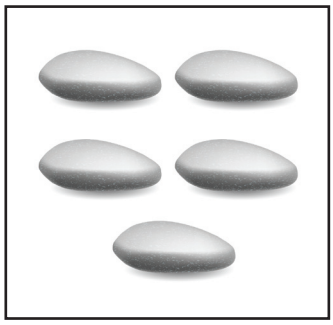 + 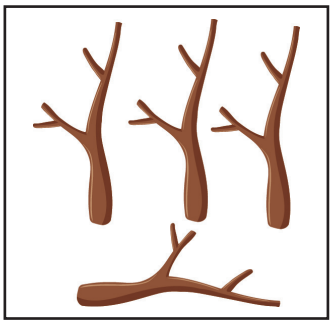 = 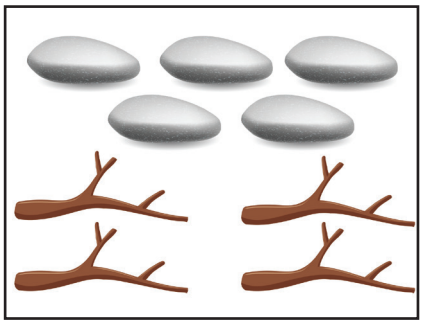

5 + 4 = _____

Is this an addition or subtraction math story?

FINAL

2.

_____ _____ = _____

Is this an addition or subtraction math story?

MY OWN PERSONAL MATH STORIES

Create your own addition and subtraction math stories.

Addition Math Story

_____ + _____ = _____

FINAL

Subtraction Math Story

_____ - _____ = _____

FINAL

MATH PAINTING EVALUATIONS

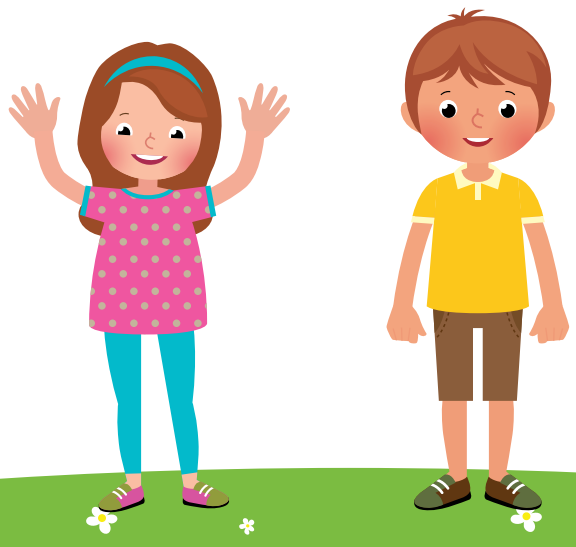

Review your own paintings. Listen to the presentations in your group. Use the evaluations below to comment on your friends' paintings.

I spoke clearly and with correct volume. ☆☆☆☆☆

My best detail was _____

_____

_____

I liked my _____ painting best.

(addition / subtraction)

FINAL

FINAL

Name:

My friend spoke clearly and with correct volume.

☆☆☆☆☆

My friend's best detail was

FINAL

Name:

My friend spoke clearly and with correct volume.

☆☆☆☆☆

My friend's best detail was

FINAL

COMMUNICATING WITH ART

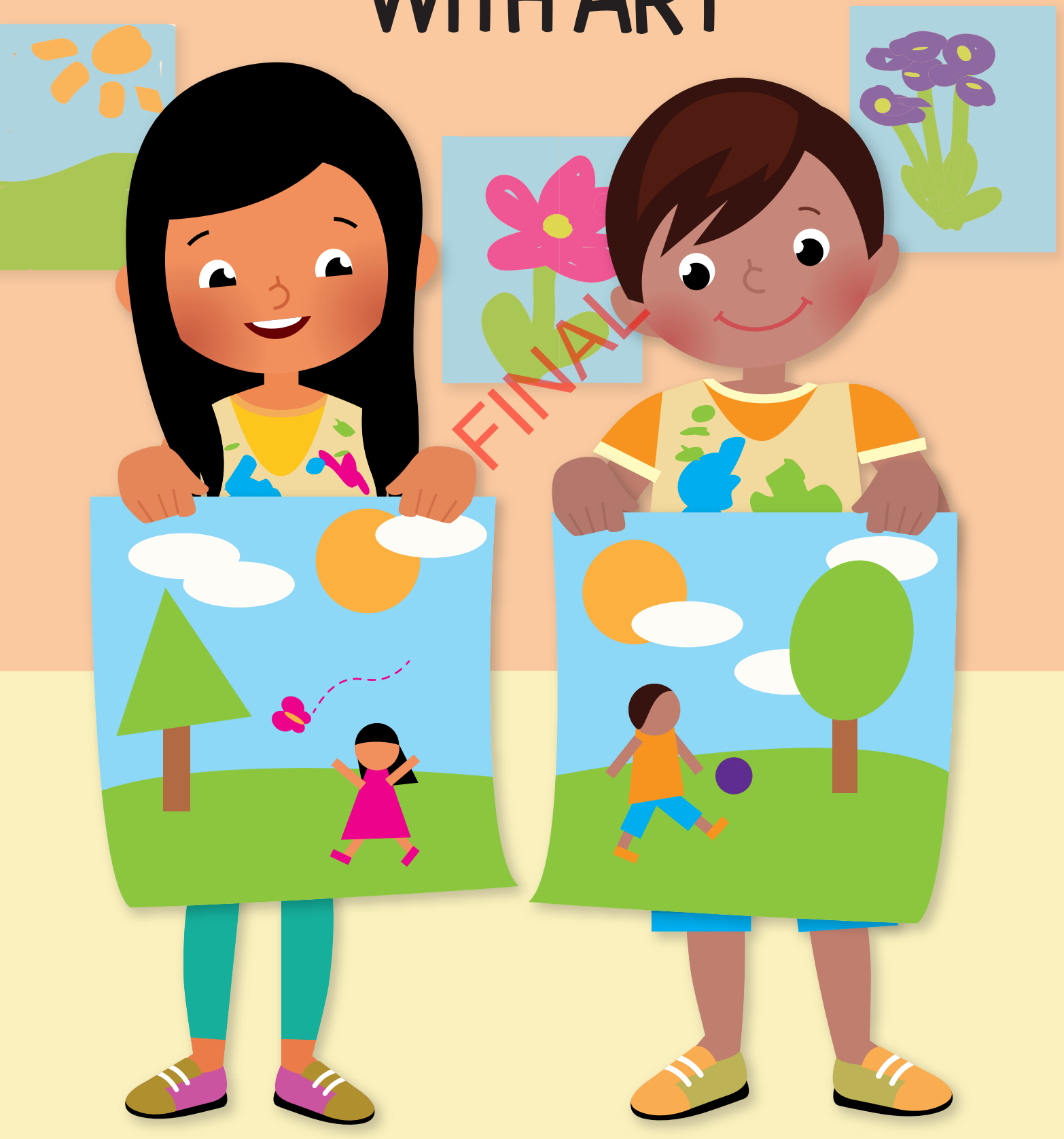

FINAL

FINAL

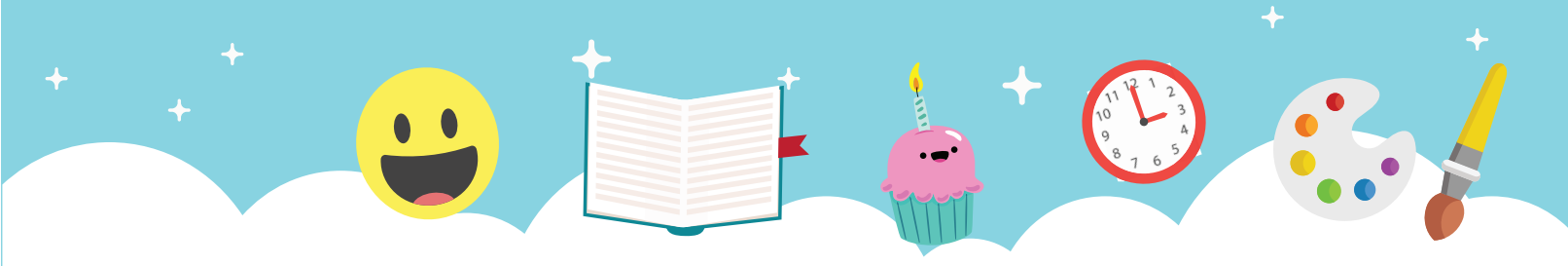

COLORFUL ME

Draw six things about you.

FINAL

IF YOU MOVE AND YOU KNOW IT

Read the words to the song together. Then sing the song together. Write one more verse to the song.

IF YOU MOVE AND YOU KNOW IT

If you are playing on the playground, spin around.
If you are playing on the playground, spin around.
If you are playing on the playground, spin around really fast.
If you are playing on the playground, spin around.

If you are playing with a ball, kick it high.
If you are playing with a ball, kick it high.
If you are playing with a ball, kick it high into the sky.
If you are playing with a ball, kick it high.

FINAL

ART SHOW WEBSITE

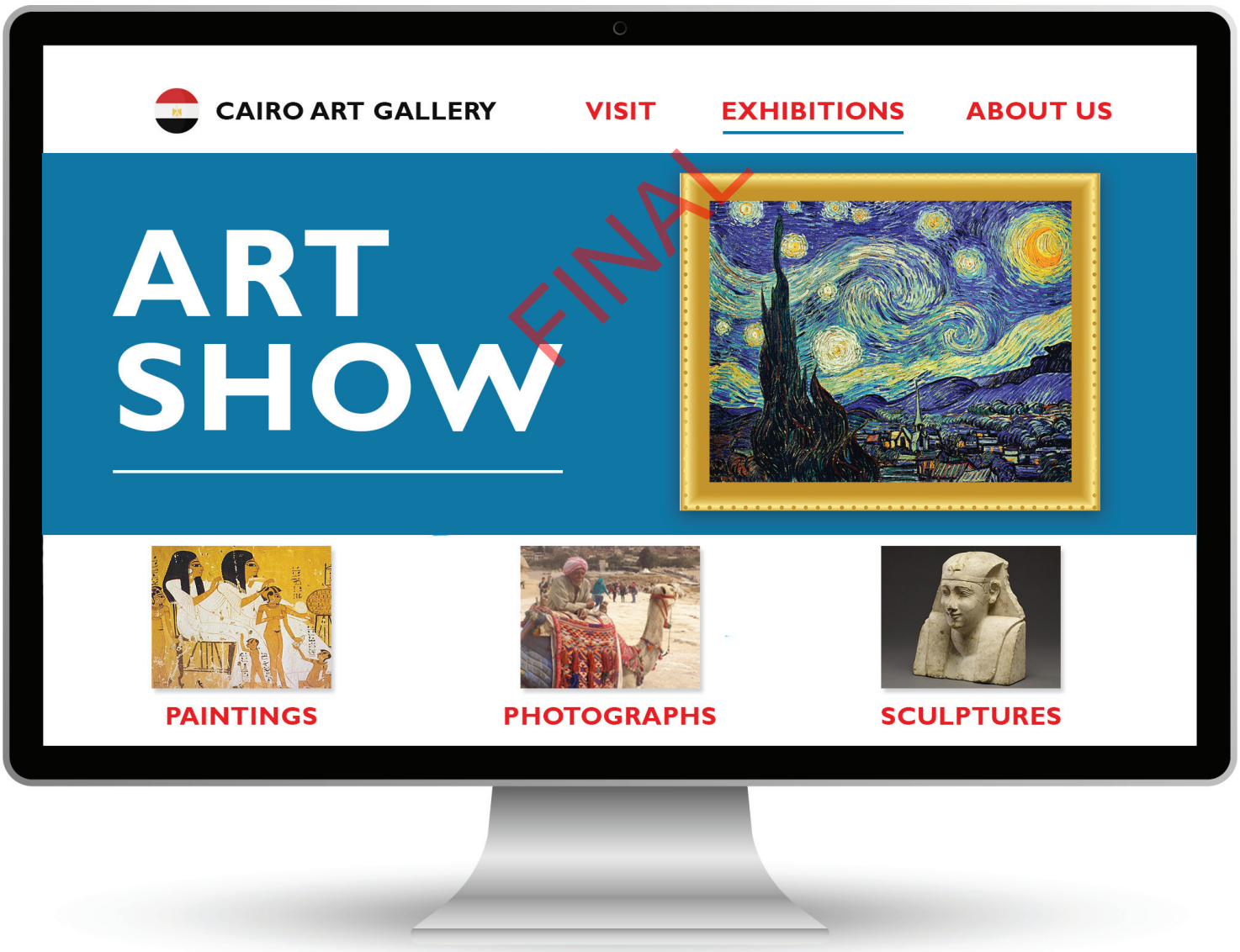

Use the website to learn more about the upcoming art show.

Before going to the art show, Habiba searches online for more information. The website says there are photographs, paintings, and sculptures at the art show.

HABIBA GOES TO THE ART SHOW

Read the story.

Habiba is happy to go to the art show. Her mother tells her not to touch the art. Habiba nods yes. She knows that the art is special.

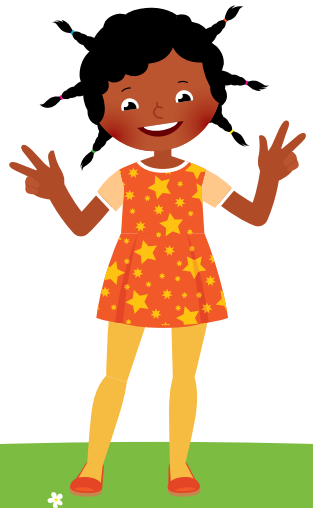

Habiba sees a photograph of the Pyramids of Giza. She would like to visit the pyramids. Habiba thinks about the Ancient Egyptians. She is proud of their accomplishments.

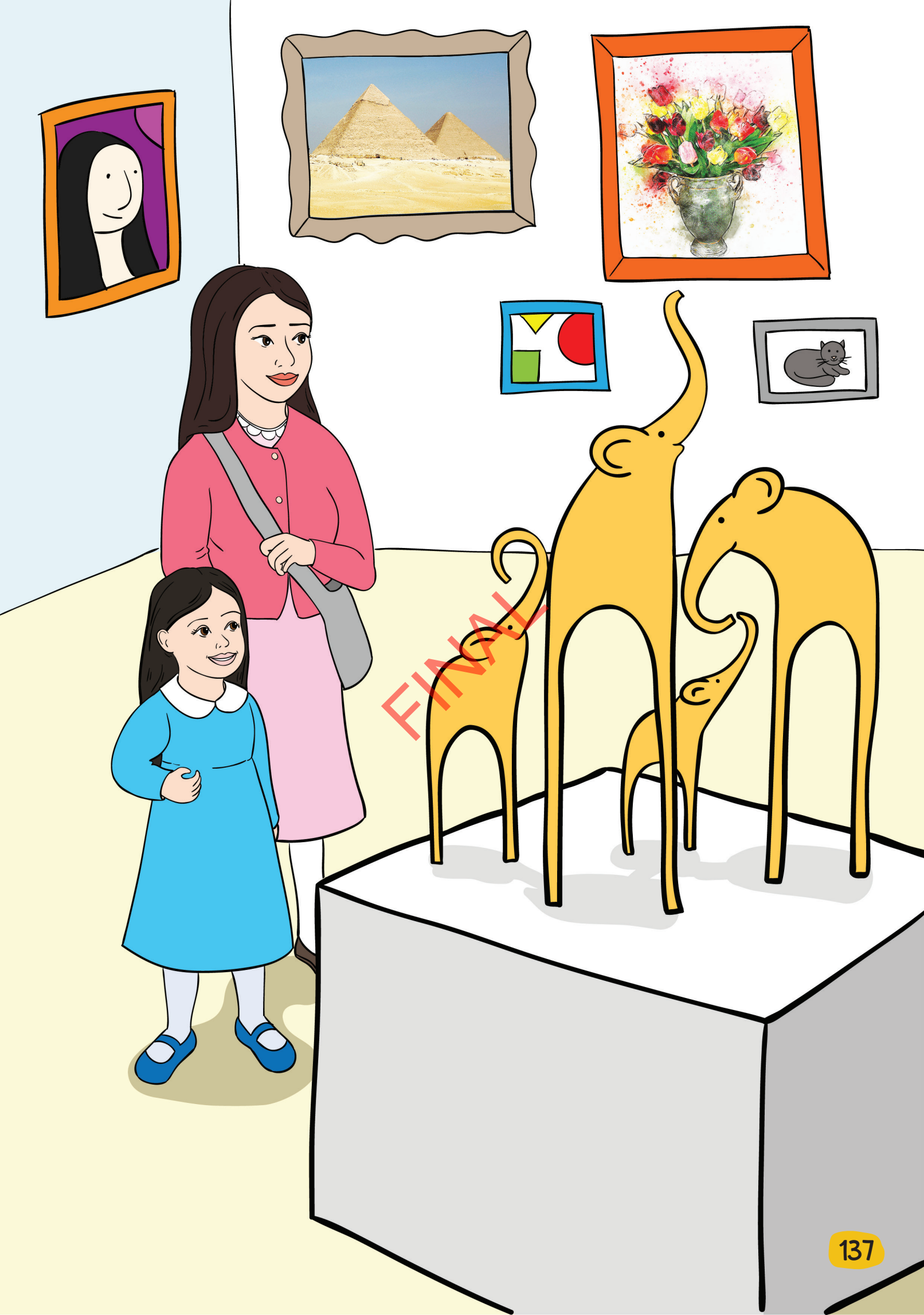

Habiba sees a painting of flowers. The flowers are tulips. They are different colors. She thinks the flowers are pretty.

FINAL

Habiba sees a sculpture of an elephant family. She thinks of her family. They take care of her. She loves her family.

Habiba had fun at the art show. She is going to go home and be an artist. Will she be a sculptor? A photographer? A painter?

FINAL

IF I WERE AN ARTIST

Draw a picture and complete the sentence.

FINAL

If I were an artist, I would be a _____ .

WORD BANK

Photographer | Actor | Dancer | Musician | Painter | Sculptor

BIRD SCULPTURES

Look at the sculptures. These are made from different materials. What materials do you think each is made from?

WORD BANK

Wood | Paper | Metal | Fabric | Plastic

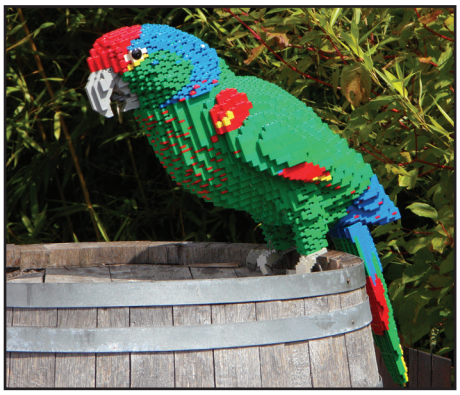

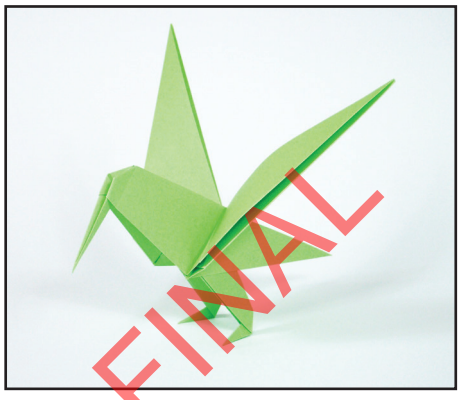

FINAL

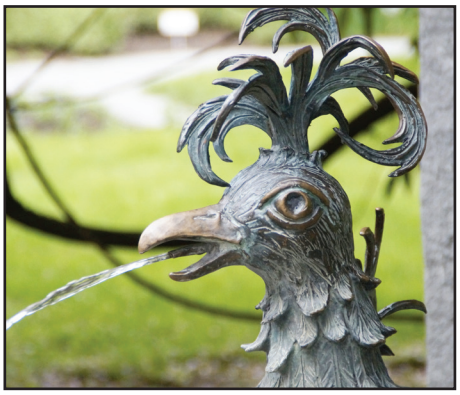

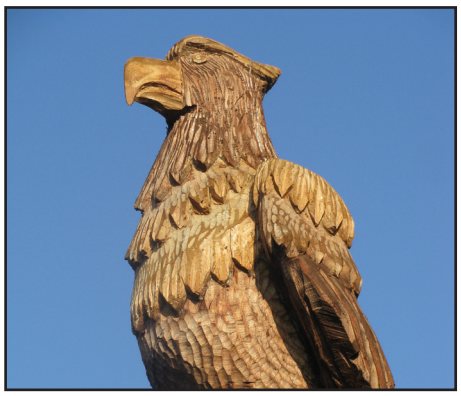

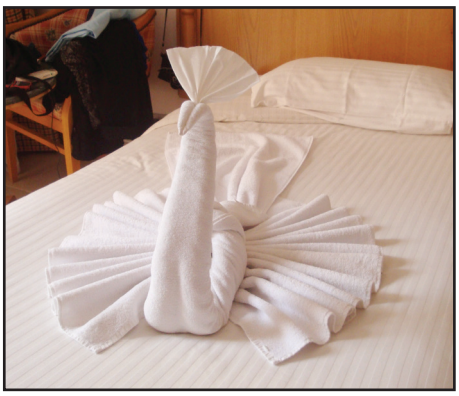

MASKS

Look at the masks. How can these masks help you create your own mask?

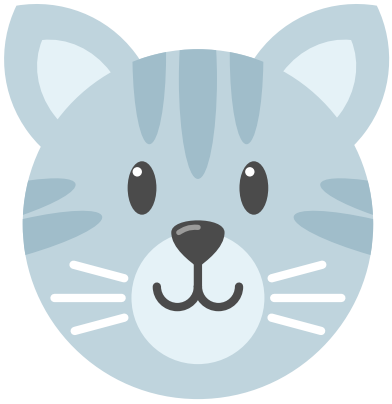

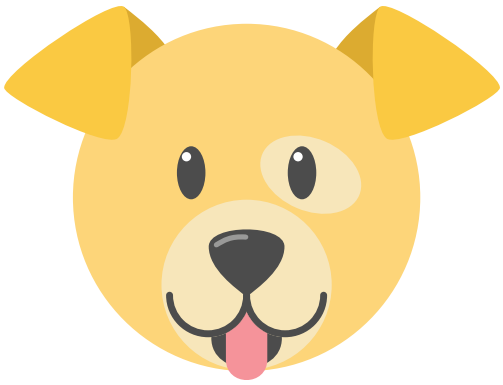

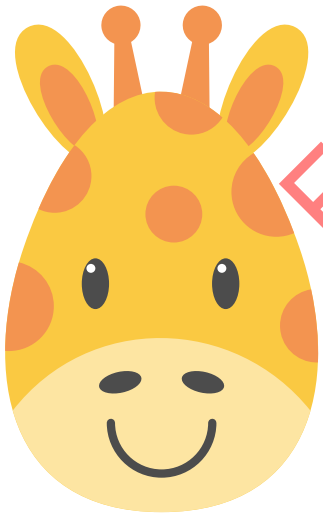

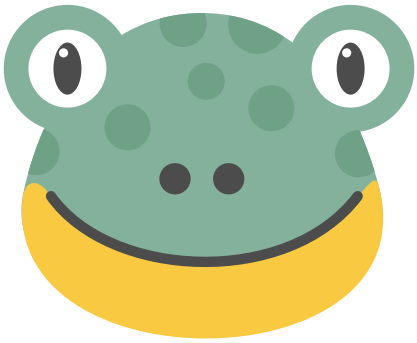

FINAL

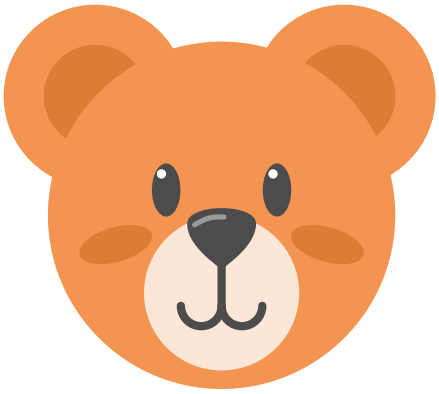

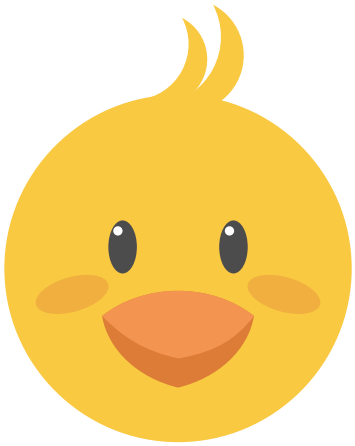

MASK PATTERN

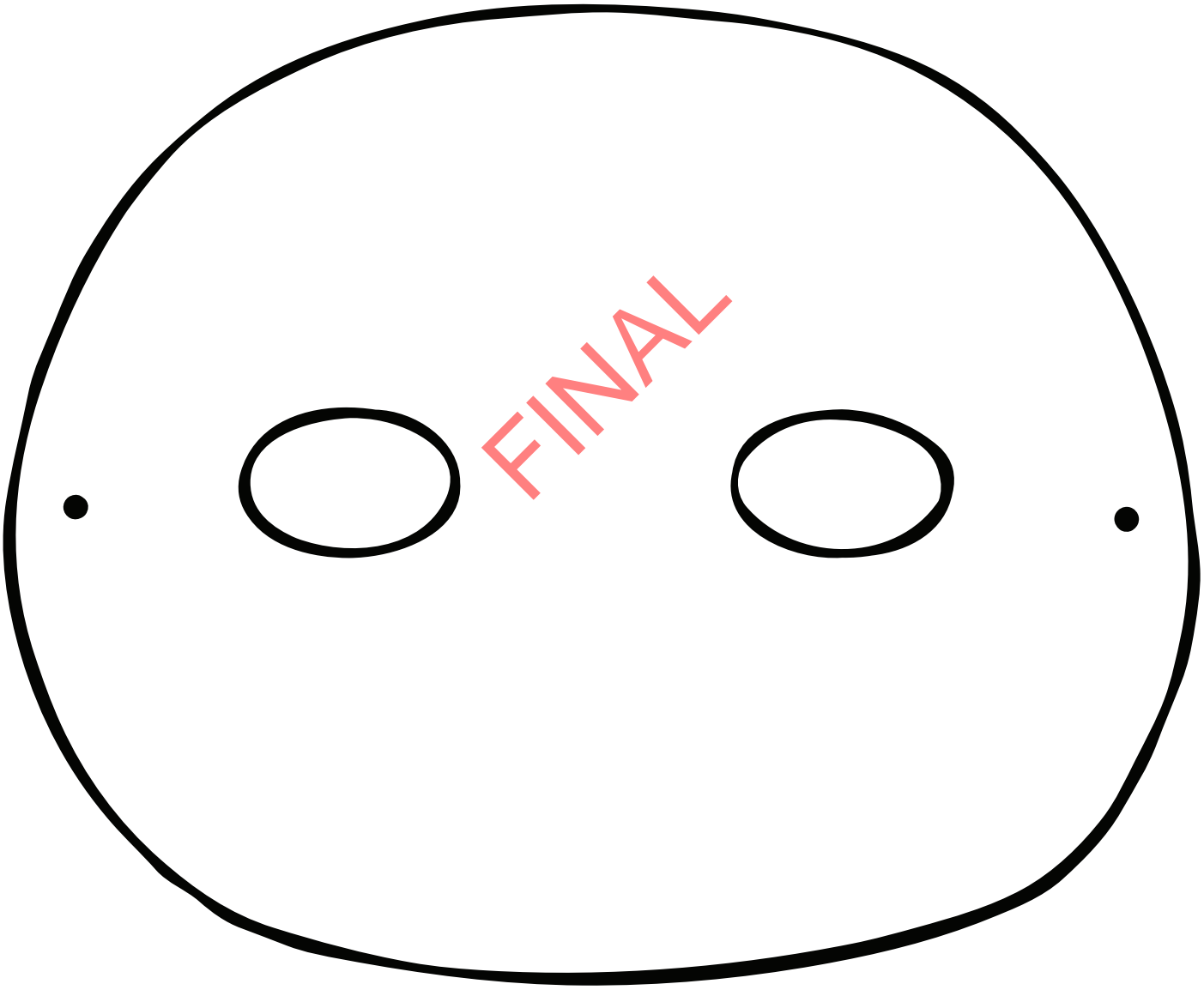

Use the pattern to make your mask. When you finish, cut and trace your pattern.

FINAL

SHOPPING SCRIPT

Read the buying and selling script together as a class.
Then, identify and discuss the message being communicated.

Customer arrives at the store.

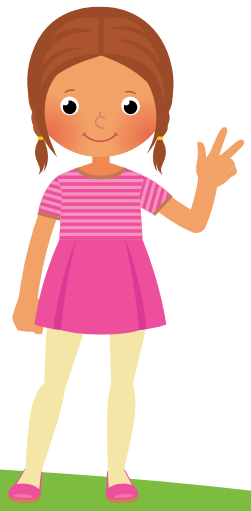

Store worker: Hello, can I help you?

Customer: I am looking for loaves of bread.

Store worker: Of course. Let me show you where they are.

Customer: How much do the loaves cost?

Store worker: They cost 7 LE.

Customer: Here is 7 LE.

Customer hands store worker money for the items.

Store worker: Thank you. Here is your bread.

Store worker hands the item to customer.

Customer: Thank you.

Store worker: Nice doing business with you.

Customer: You, too. Have a nice day.

Customer leaves the store.

FINAL

OUR SCRIPT

Finish writing the script.

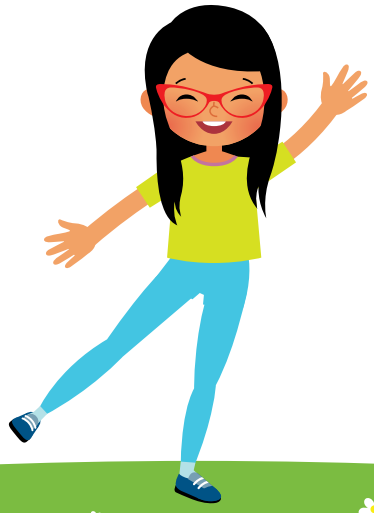

Four animals are playing _____ in the _____. They look around. They see trash on the ground.

Character 1: I am so _____. Look at all the trash here.

Character 2: What can we do? _____

Character 3: Maybe we can _____.

Character 4 finds a _____ ***to help.***

Character 1: Let's make a poster. It can say _____

" _____."

FINAL

Character 2: We will need _____ .

Character 3: We can also _____ .

Character 4: We will need _____ .

Character 1: Thank you for helping _____ .

FINAL

DAILY SCHEDULE

Identify five events you do each day. Put the events in order.
Fill in the correct hour hand for each analog clock.

1.

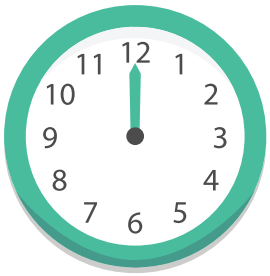

2.

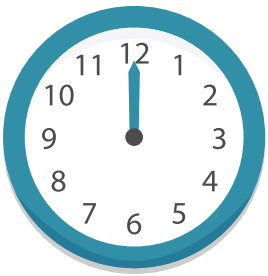

3.

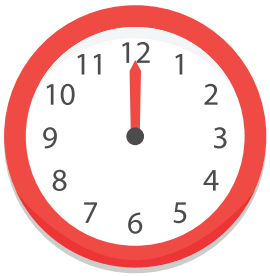

4.

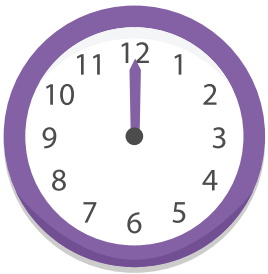

5.

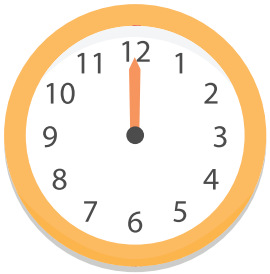

FINAL

LEARNING THROUGH MUSIC

On separate pieces of paper, copy one stanza from the "Seasons of the Year" song. Illustrate the stanza.

The leaves on the tree fall to the ground,
to the ground, to the ground.
The leaves on the tree fall to the ground.
All fall long.

The weather outside is cold and rainy,
cold and rainy, cold and rainy.
The weather outside is cold and rainy.
All winter long.

The flowers and leaves are starting to grow,
starting to grow, starting to grow.
The flowers and leaves are starting to grow.
All spring long.

The weather outside is hot and sunny,
hot and sunny, hot and sunny.
The weather outside is hot and sunny.
All summer long.

FINAL

LEARNING THROUGH ART

Draw your favorite art activity from the year. Discuss how to make your drawing even better. On another piece of paper, work with a partner to draw and color a final version.

FINAL

By _____

CARING FOR PLANTS

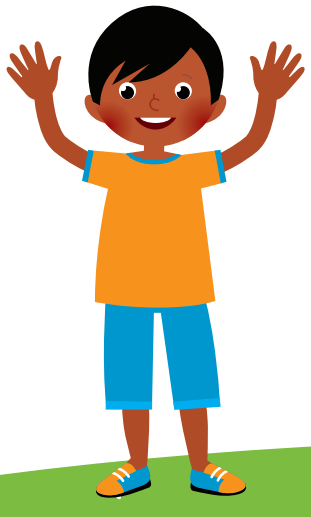

Fill in the correct words from the word bank. On another piece of paper, copy one step and illustrate it.

1. Make sure your plant has enough _____ in its pot.

2. Put your plant by window a so it gets enough _____ .

3. _____ your plant.

4. Give your plant _____ so it is not too close to another plant.

FINAL

WORD BANK

Space | Water | Soil | Sunlight

STORIES WE READ

Brainstorm a list of stories you read this year. Choose one story each. On a separate piece of paper, write the title of the story and illustrate a cover.

STORIES WE READ THIS YEAR:

Sara Bakes a Cake

Shopping for Nadia

FINAL

PRIMARY 1

Math Journal

FINAL

Term 2 / 2018-2019

FINAL

LESSON 62

Measure, then draw a picture of the object you measured. Write the length of the object next to your picture (3 popsicle sticks, for example).

FINAL

LESSON 63

Listen to the directions given by your teacher.

Draw what the teacher asks you to draw.

FINAL

LESSON 65

Measure, then draw a picture of the object you measured. Write the length of the object next to your picture (8 paper clips, for example).

FINAL

LESSON 66

If you are asked, write your Mystery Number. If you are guessing the Mystery Number, write your guess.

FINAL

LESSON 67

Draw 10 cars racing across your journal. Color them different colors. Write ordinal numbers 1st through 10th above your cars.

FINAL

FINAL

LESSON 68

Write the number your teacher says. Then, write the number that is one more than that number.

FINAL

LESSON 71

Write the total number of sticks that your group counted out today.

FINAL

LESSON 72

Draw three circles as shown on the board. Write the two-digit number in the first circle. Write the value of each digit in the other circles. Repeat as directed.

FINAL

LESSON 73

Write 36 and 63. Then, draw lines from the numbers in the two-digit numbers as the teacher did. Next, write down the value of each number in 36 and 63.

FINAL

LESSON 74

Spin the spinner. Write the numbers it lands on below.

Be sure to record each spin.

FINAL

LESSON 77 Part 1

Write the number called out by the teacher. Then, copy the teacher's example. Continue as you play the game.

FINAL

LESSON 77 Part 2

Write two different two-digit numbers. Compare the numbers and draw >, <, or = in between them.

FINAL

LESSON 79

Write the numbers drawn from the bag. Copy the teacher's four lines and symbols. Underline the digit in the Tens place in each number. Circle the digit in the Ones place in each number. Write the four numbers in order from greatest to least.

FINAL

LESSON 81

Write the math problems, as instructed by your teacher.

FINAL

LESSON 83

Write the math problems. Then solve the problems and write the answers.

FINAL

LESSON 84

Solve the math problems. Show your work here.

Be sure to write the problem and answer.

FINAL

LESSON 85

Solve the math problems. Show your work here.

Be sure to write the problem and answer.

FINAL

LESSON 86

Solve the math problems. Show your work here.

Be sure to write the problem and answer.

FINAL

LESSON 87

Write the value of each note as you pull them from the bag. Add them together to find the new total each time. Show your work here.

FINAL

LESSON 88

Write the value of each note as you pull them from the bag. Add them together to find the new total each time. Show your work here.

FINAL

LESSON 89

Write the value of each note as you pull them from the bag. Add them together to find the new total each time. Show your work here.

FINAL

LESSON 90

Write 100 in your journal. Write the value of each note as you pull them from the bag. Subtract to find the new total each time. Show your work here.

FINAL

LESSON 91

Draw the objects you find during the Shape Hunt.

FINAL

LESSON 92

Draw two-dimensional shapes: a triangle, a rectangle, a square, and a circle. Follow the directions your teacher gives you.

FINAL

LESSON 93

Daily Math Challenge:

FINAL

LESSON 94

Daily Math Challenge:

Write the name of the three-dimensional shape (or draw a picture).

Shape 1	Shape 2	Shape 3
Shape 4	Shape 5	Shape 6

FINAL

LESSON 95

Daily Math Challenge:

FINAL

LESSON 96

Daily Math Challenge:

Color the parts of the circle the teacher asks you to color.

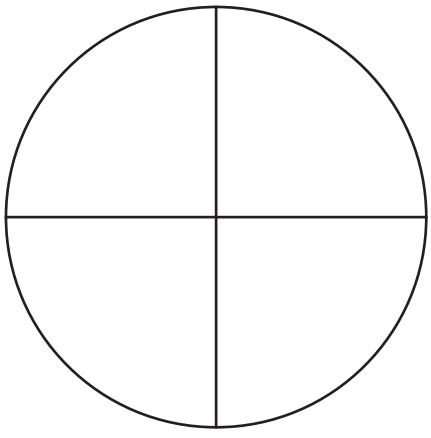

1. one-half

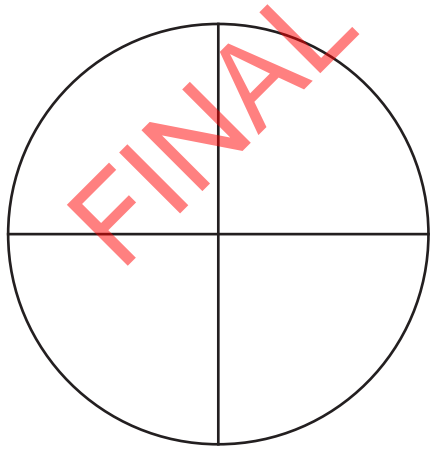

2. one-fourth

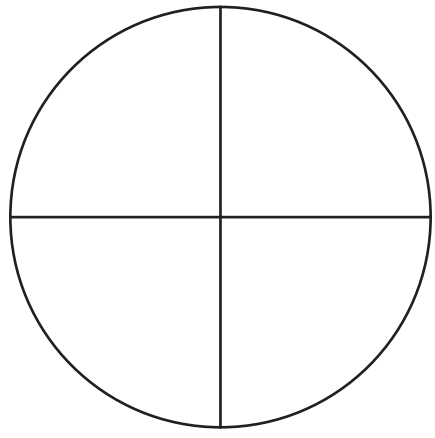

3. two-fourths

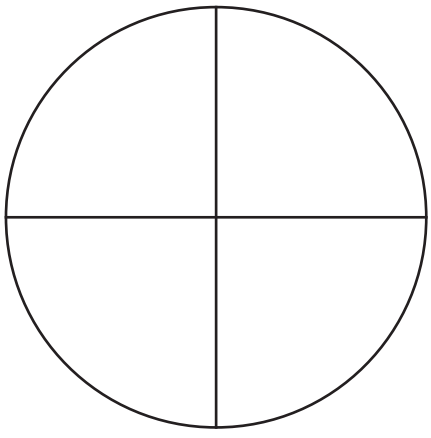

4. three-fourths

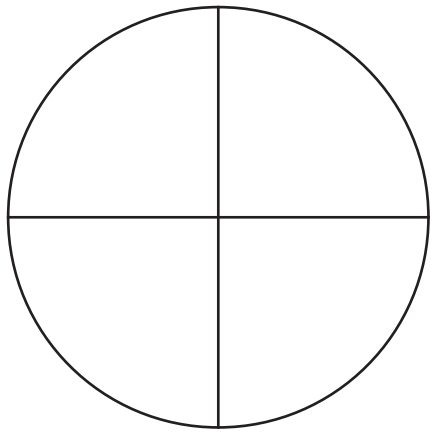

5. four-fourths

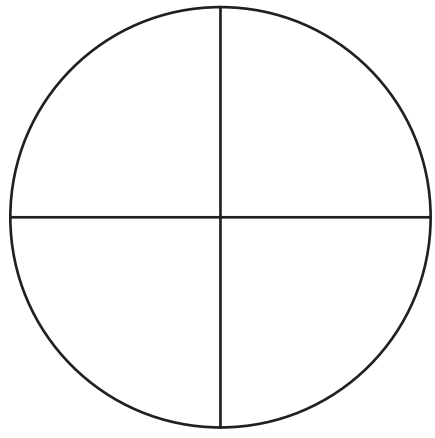

6. one whole

FINAL

LESSON 97

Daily Math Challenge:

Color the parts of the rectangle the teacher asks you to color.

FINAL

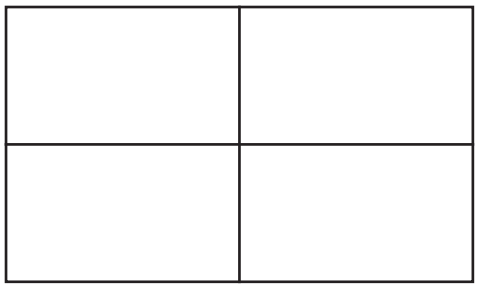

1.

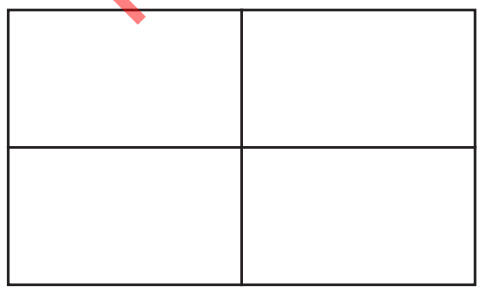

one-half

2.

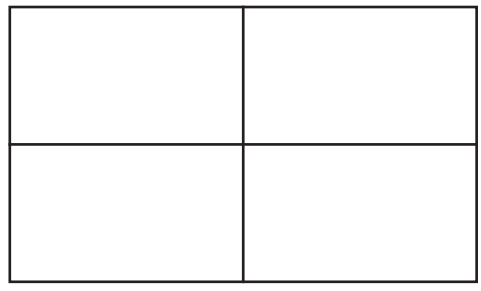

one-fourth

3.

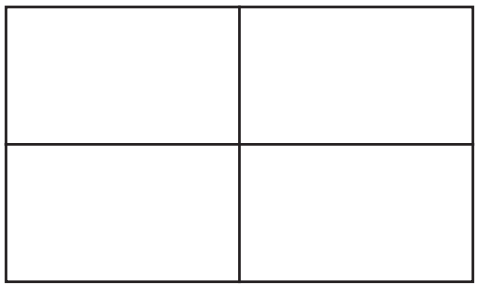

two-fourths

4.

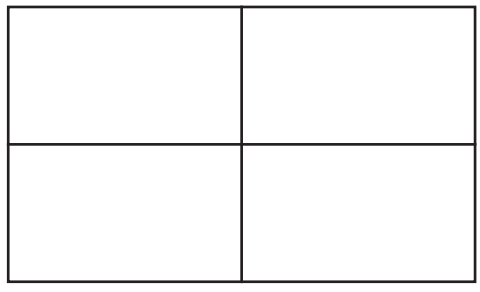

three-fourths

5.

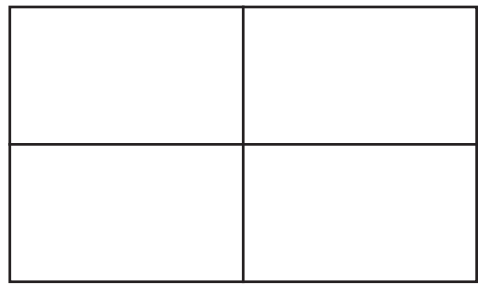

four-fourths

6. one whole

LESSON 98

Daily Math Challenge:

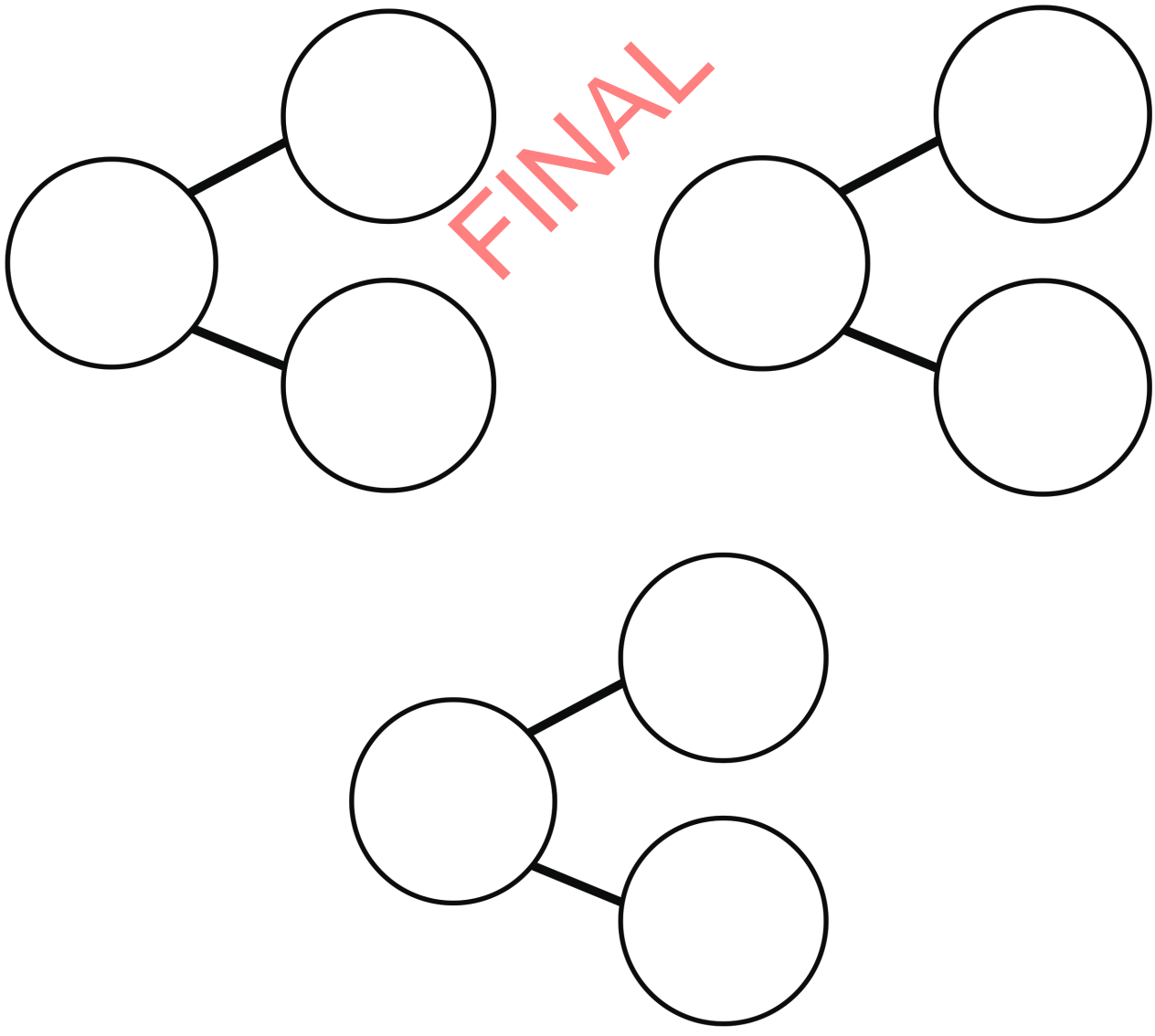

Draw counters to decompose 4. Complete the number bonds.
Then, write the addition sentences to match.

LESSON 99

Daily Math Challenge:

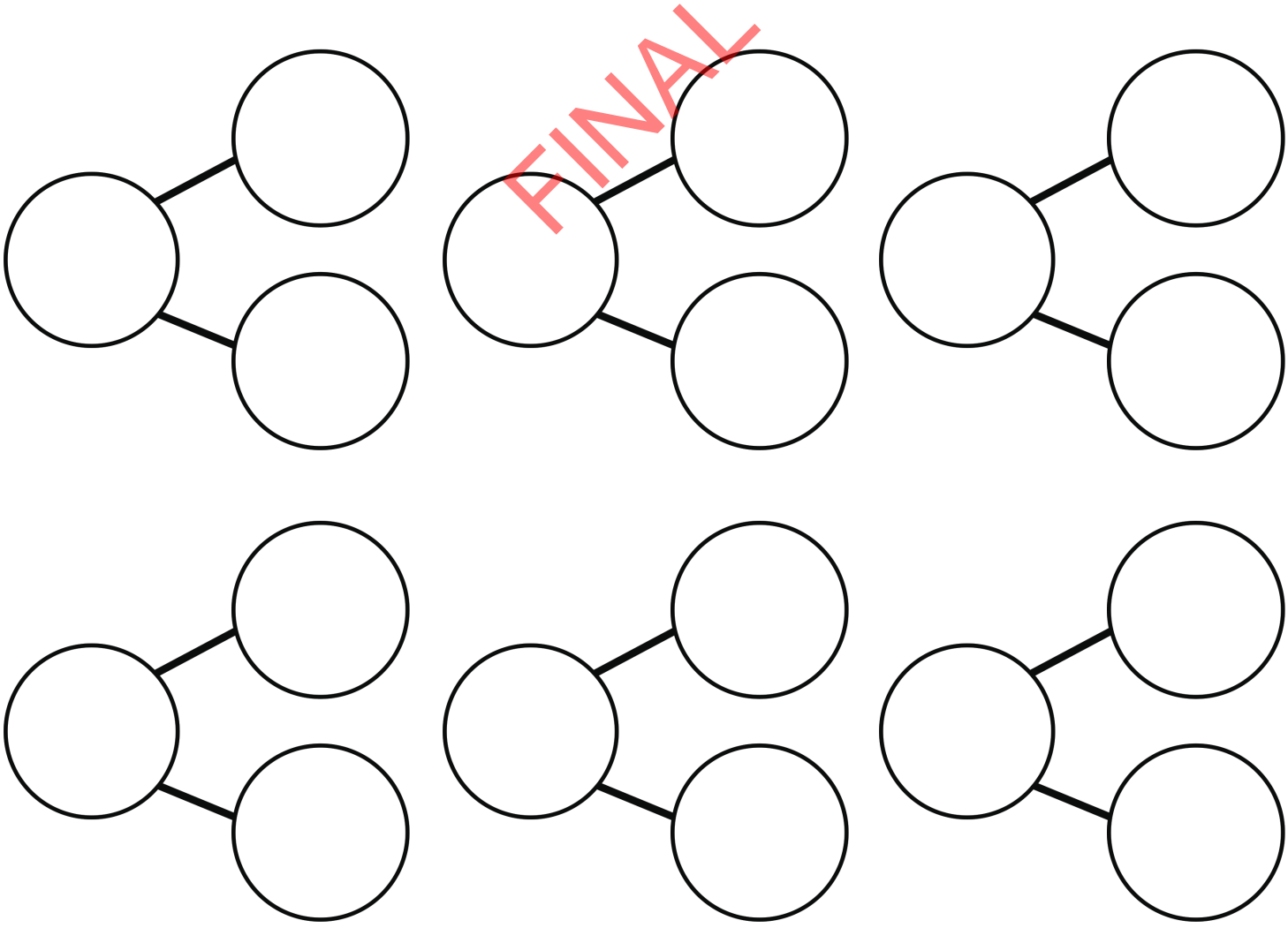

Decompose 10 into two parts. Try as many different ways as you can. Create a number bond and a number sentence for each.

LESSON 100

Daily Math Challenge:

Draw 100 objects. Use the next page if you need to.

FINAL

FINAL

LESSON 101 Part 1

Daily Math Challenge:

FINAL

LESSON 101 Part 2

Draw pictures to match each time of day. Write the time below the picture.

Starting School	Eating Lunch
_____	_____

FINAL

Finishing School	Going to Bed
_____	_____

LESSON 102

Daily Math Challenge:

Draw hands on the clocks to match the times on the board.
Then, write the time in the digital clocks.

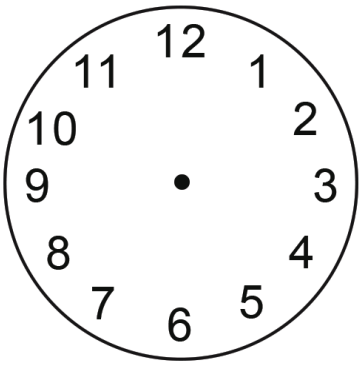

___ ___ : ___ ___

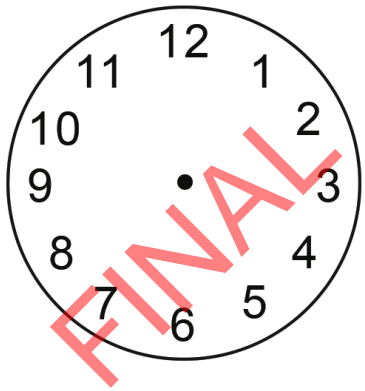

FINAL

___ ___ : ___ ___

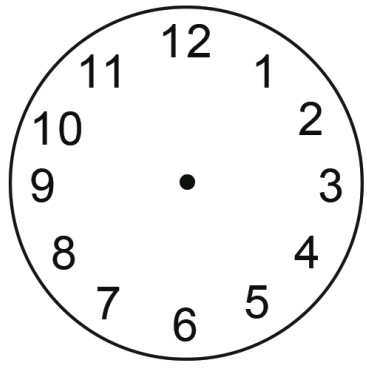

___ ___ : ___ ___

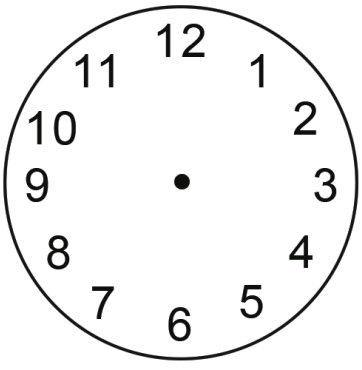

___ ___ : ___ ___

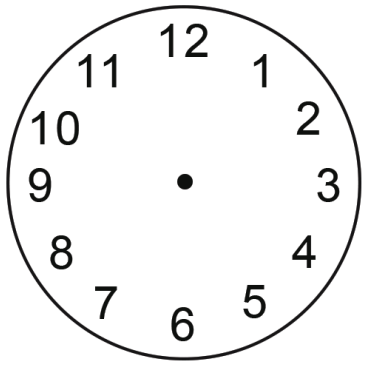

___ ___ : ___ ___

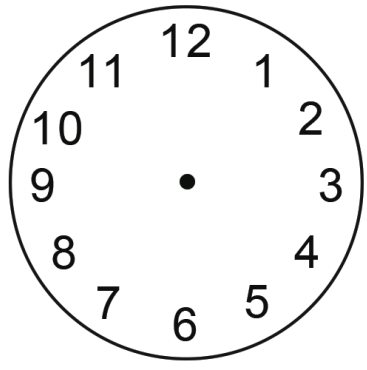

___ ___ : ___ ___

LESSON 103 Part 1

Daily Math Challenge:

FINAL

LESSON 103 Part 2

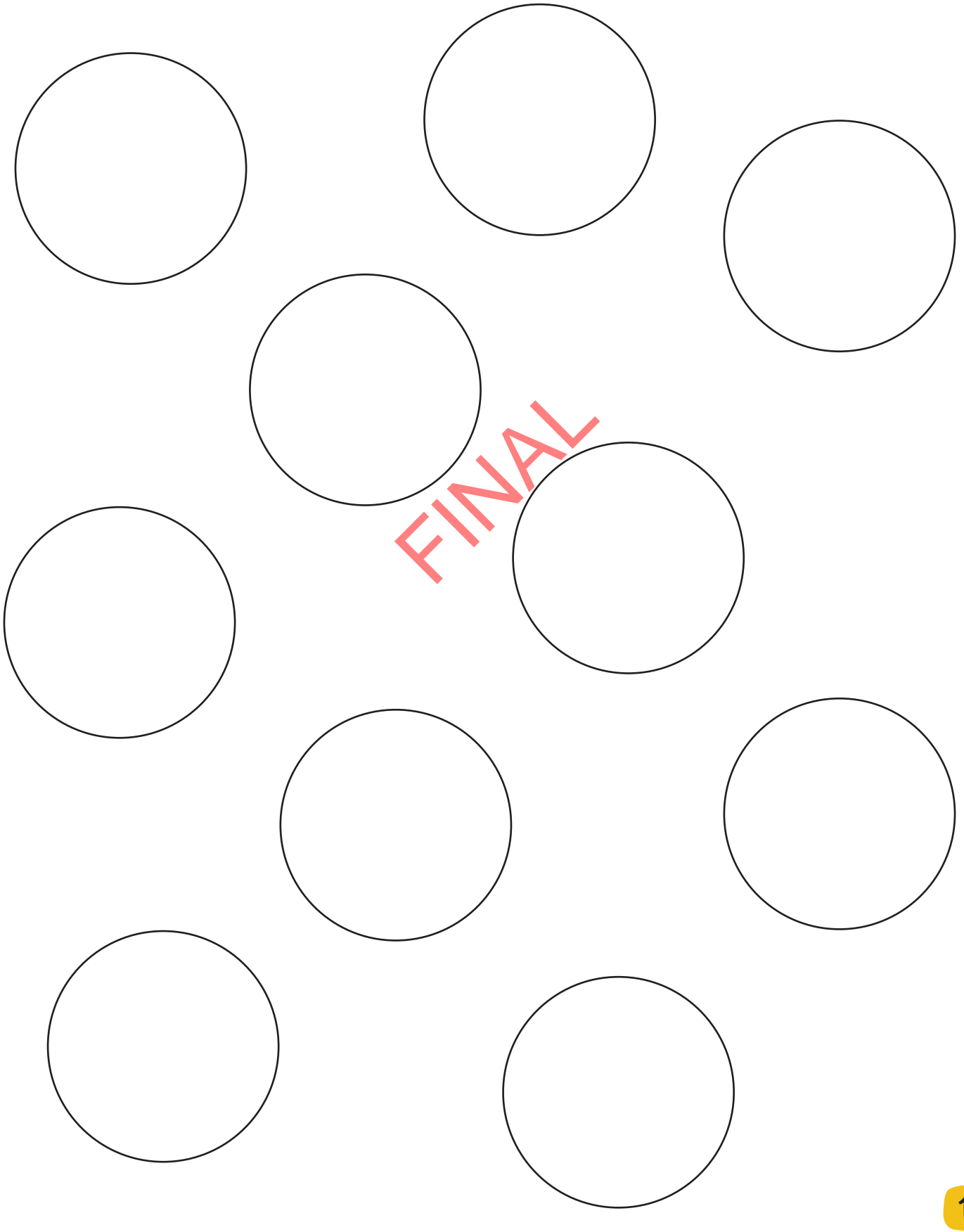

Write a number from 1 to 20 in each circle below. Decide how you will travel around the board. Draw arrows to each circle you visit and write the addition or subtraction problem next to each arrow.

FINAL

LESSON 104

Daily Math Challenge:

FINAL

LESSON 105

Daily Math Challenge:

Write down the LE notes your group used to make 67 pounds.

FINAL

Write down the LE notes other groups used to make 67 pounds.

LESSON 106

Daily Math Challenge:

I had 60 LE. I spent 50 LE. How much change should I get?
Show your work below.

FINAL

LESSON 107

Play Tip Out 10 and complete the chart.

Color 1	Color 2	Draw and color the counters	Addition sentence
			_____ + _____ = 10
			_____ + _____ = 10
			_____ + _____ = 10
			_____ + _____ = 10
			_____ + _____ = 10
			_____ + _____ = 10
			_____ + _____ = 10
			_____ + _____ = 10
			_____ + _____ = 10
			_____ + _____ = 10

FINAL

LESSON 109

Solve the problems below by making 10. Show your work and record your answers.

5 + 8 = _____

3 + 9 = _____

6 + 2 = _____

7 + 8 = _____

FINAL

LESSON 110

Solve the problem by making 10. Show your work and record your answer.

13 + 2 = _____

FINAL

LESSON 111

Fill in each box to show 10 more, 10 less, 1 more, and 1 less.

10 less

1 less | 55 | 1 more

10 more

23

71

89

62

FINAL

LESSON 112

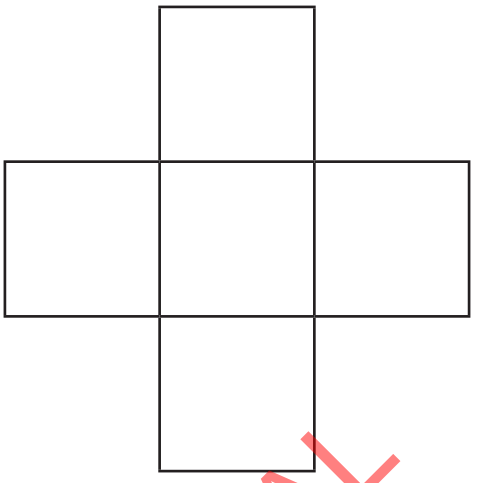

Daily Math Challenge:

FINAL

LESSON 113

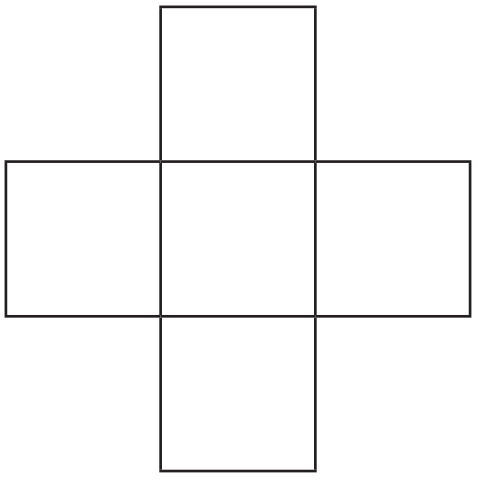

Daily Math Challenge:

Solve the addition problems.

FINAL

$$\begin{array}{r} 34 \\ +\ \ 5 \\ \hline \end{array} \qquad \begin{array}{r} 81 \\ +\ \ 7 \\ \hline \end{array}$$

$$\begin{array}{r} 13 \\ +\ \ 3 \\ \hline \end{array} \qquad \begin{array}{r} 90 \\ +\ \ 9 \\ \hline \end{array}$$

LESSON 114

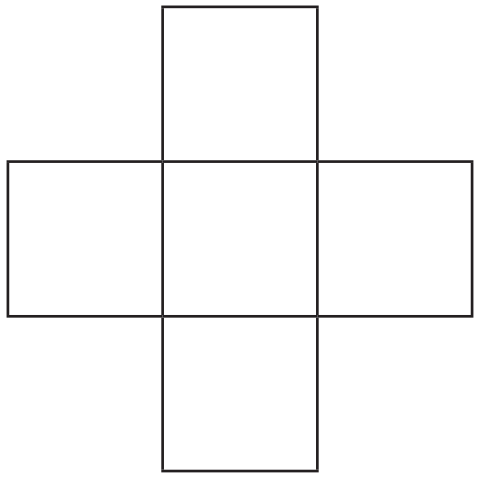

Daily Math Challenge:

Write the addition problems and solve.

FINAL

1.

2.

3.

4.

5.

6.

LESSON 115

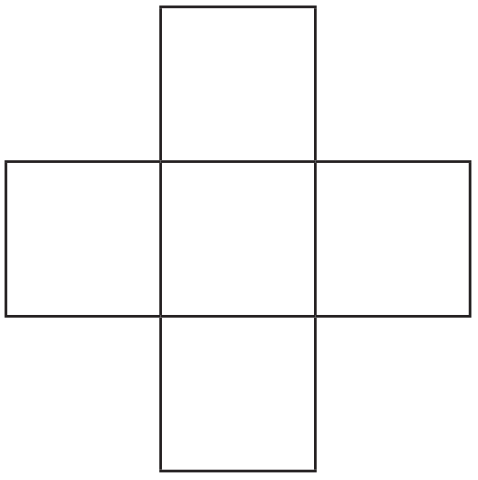

Daily Math Challenge:

Solve the addition problems.

FINAL

$$\begin{array}{r} 91 \\ +\ \ 8 \\ \hline \end{array} \qquad \begin{array}{r} 65 \\ +\ 34 \\ \hline \end{array}$$

$$\begin{array}{r} 23 \\ +\ 76 \\ \hline \end{array} \qquad \begin{array}{r} 42 \\ +\ 57 \\ \hline \end{array}$$

LESSON 116

Daily Math Challenge:

1		3	4			7	8		10

	9	8		6		4	3		1

Make as many two-digit numbers as you can from: 6 8 1

FINAL

Decompose the two-digit numbers into Tens and Ones.

LESSON 117

Daily Math Challenge:

10		30	40			70	80		100

	90	80		60		40	30		10

Write the subtraction problems and solve.

FINAL

1.

2.

3.

4.

5.

6.

LESSON 118

Daily Math Challenge:

5		25	35		55	65			95

95		75		55			25		5

Solve the subtraction problems.

FINAL

$$\begin{array}{r} 95 \\ -\ 32 \\ \hline \end{array} \qquad \begin{array}{r} 72 \\ -\ 41 \\ \hline \end{array}$$

$$\begin{array}{r} 37 \\ -\ 16 \\ \hline \end{array} \qquad \begin{array}{r} 56 \\ -\ 52 \\ \hline \end{array}$$

LESSON 119

Daily Math Challenge:

8	18	28			58	68			

98		78		58			28		

Work with your partner to solve these missing number problems.

15 - 4 = _____

15 - _____ = 4

4 + _____ = 15

_____ + 4 = 15

3 + _____ = 9

_____ + 3 = 9

9 - 3 = _____

9 - _____ = 3

FINAL

LESSON 120

Daily Math Challenge:

5	10	15			30	35		45	

50	45		35	30			15	10	

FINAL

FINAL

FINAL

FINAL

FINAL

FINAL

FINAL

FINAL

FINAL

FINAL

FINAL

FINAL

FINAL

FINAL

FINAL

FINAL

FINAL

FINAL

FINAL

FINAL

FINAL

FINAL

FINAL

FINAL

FINAL

FINAL

FINAL

FINAL

FINAL

FINAL

FINAL

FINAL

FINAL

Copyright © 2018/2019

All Copyright is reserved to the Ministry of Education and Technical Education in the Arab Republic of Egypt.

Distribution of this book is not allowed outside the Ministry of Education and Technical Education.

FINAL

Egyptian Knowledge Bank
بنك المعرفة المصري

مركز تطوير المناهج والمواد التعليمية
CCIMD
Center For Curriculum & Instructional Materials Development

2030
EGYPT VISION